© opgaveskyen.dk

Mål

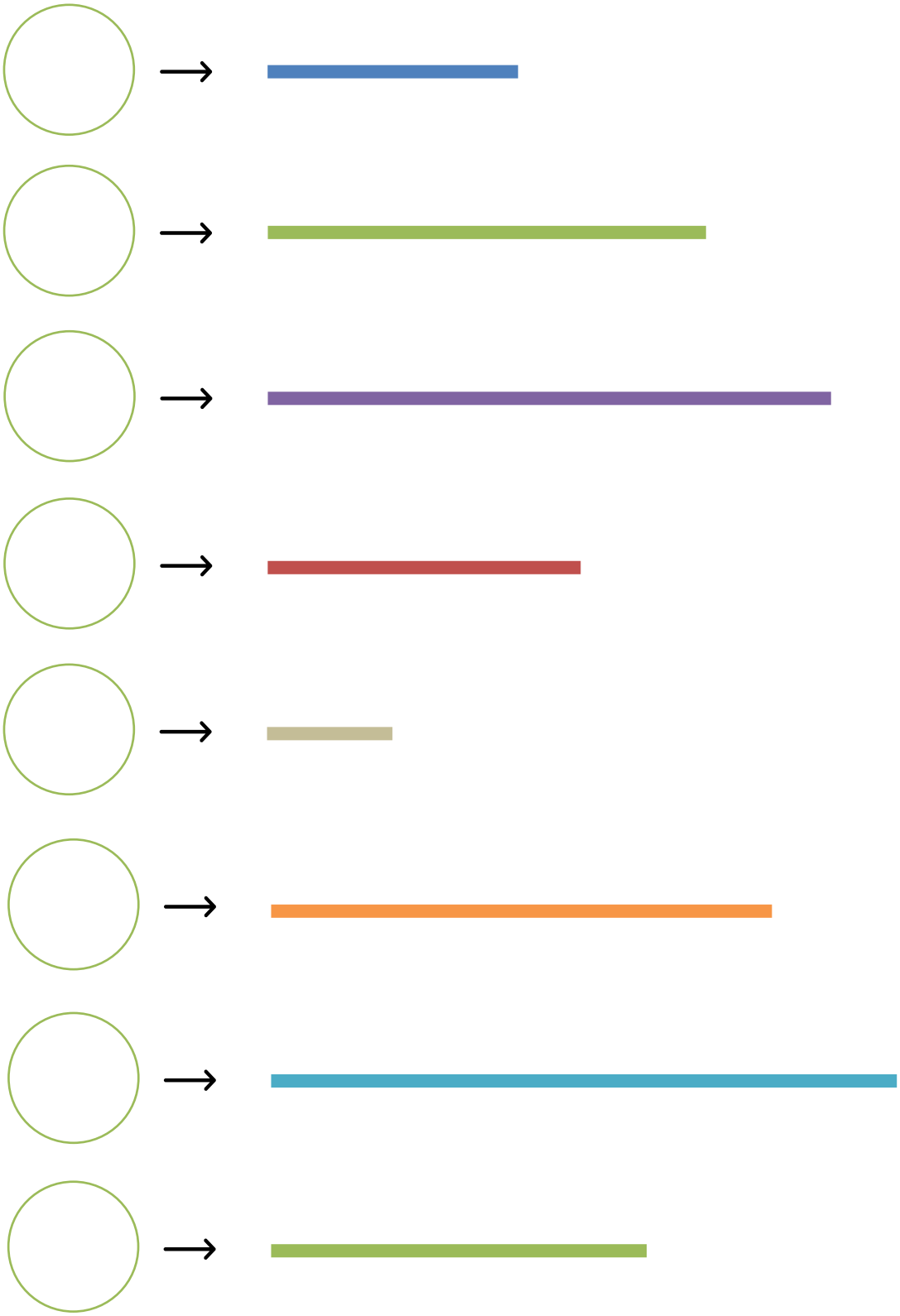

Mål stregerne med din lineal.

© opgaveskyen.dk

Vægt

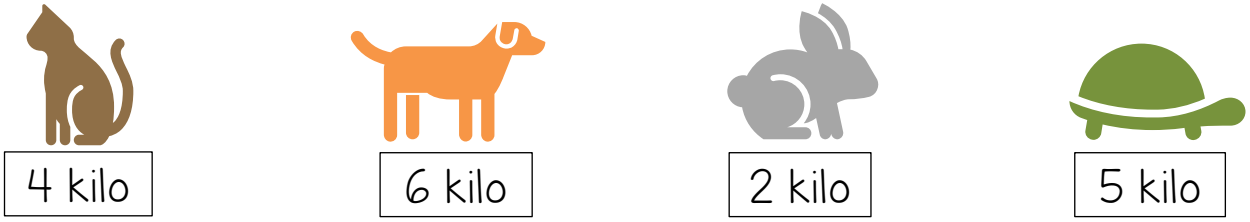

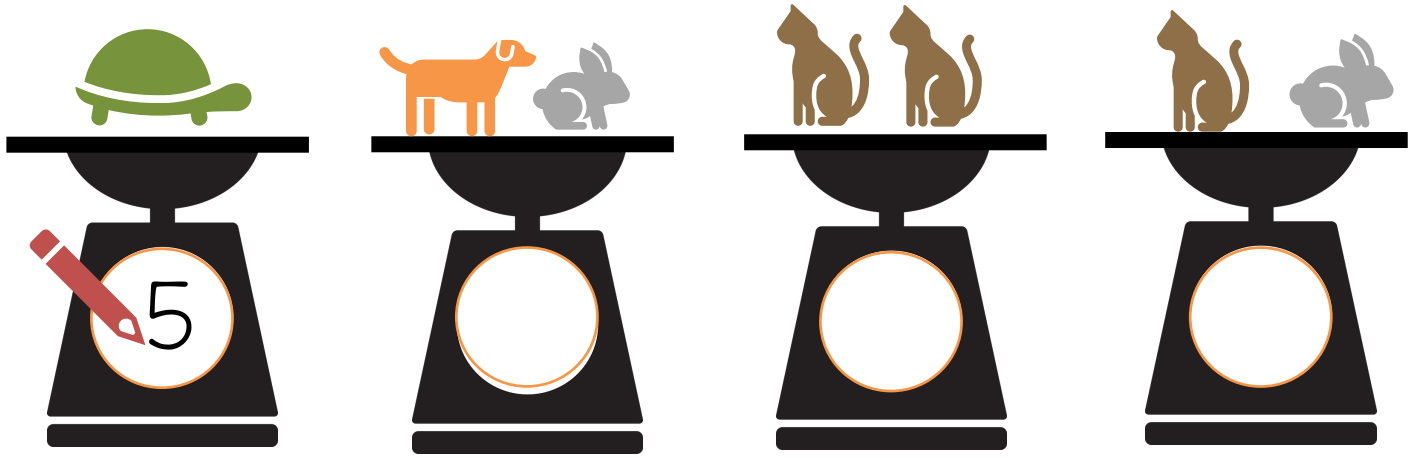

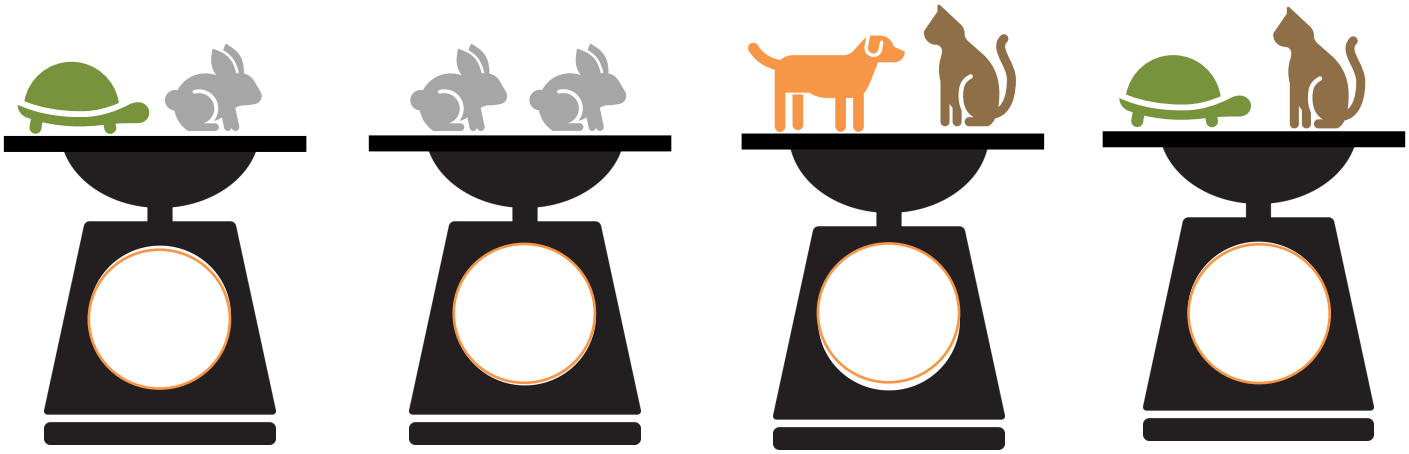

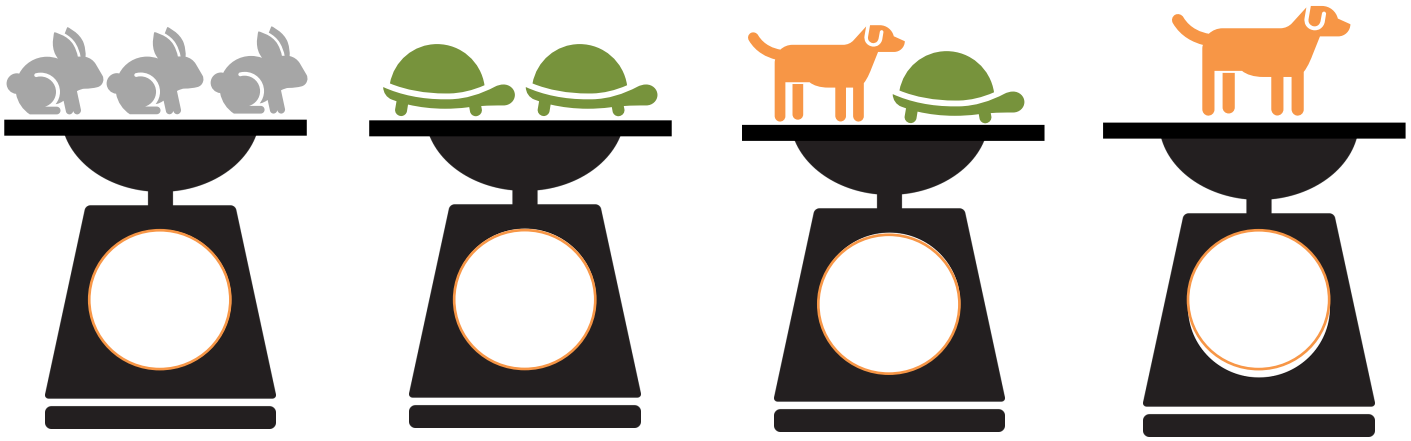

Hvad vejer tingene?

© opgaveskyen.dk

Mål

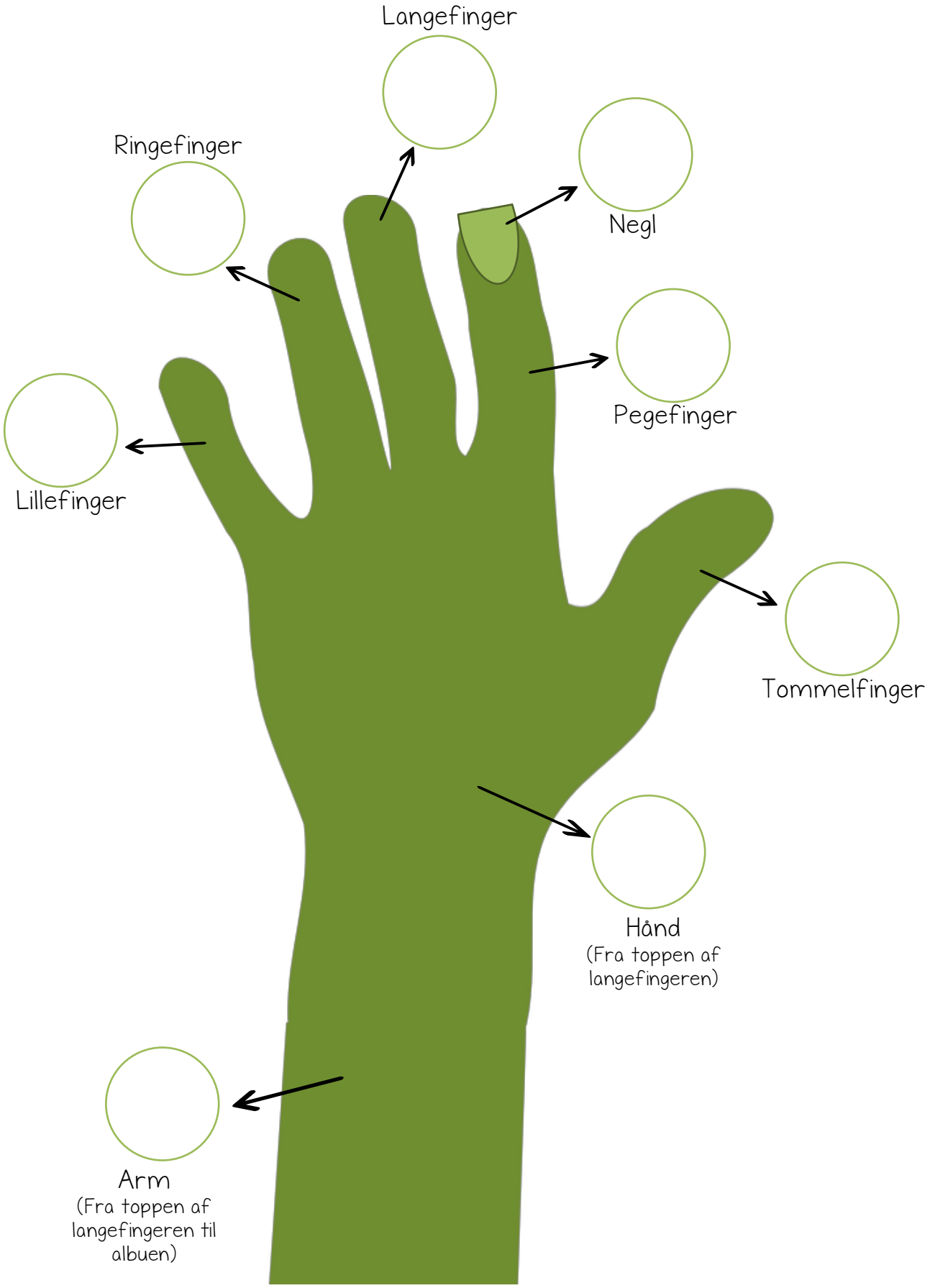

Mål din egen hånd og fingre

© opgaveskyen.dk

Mål

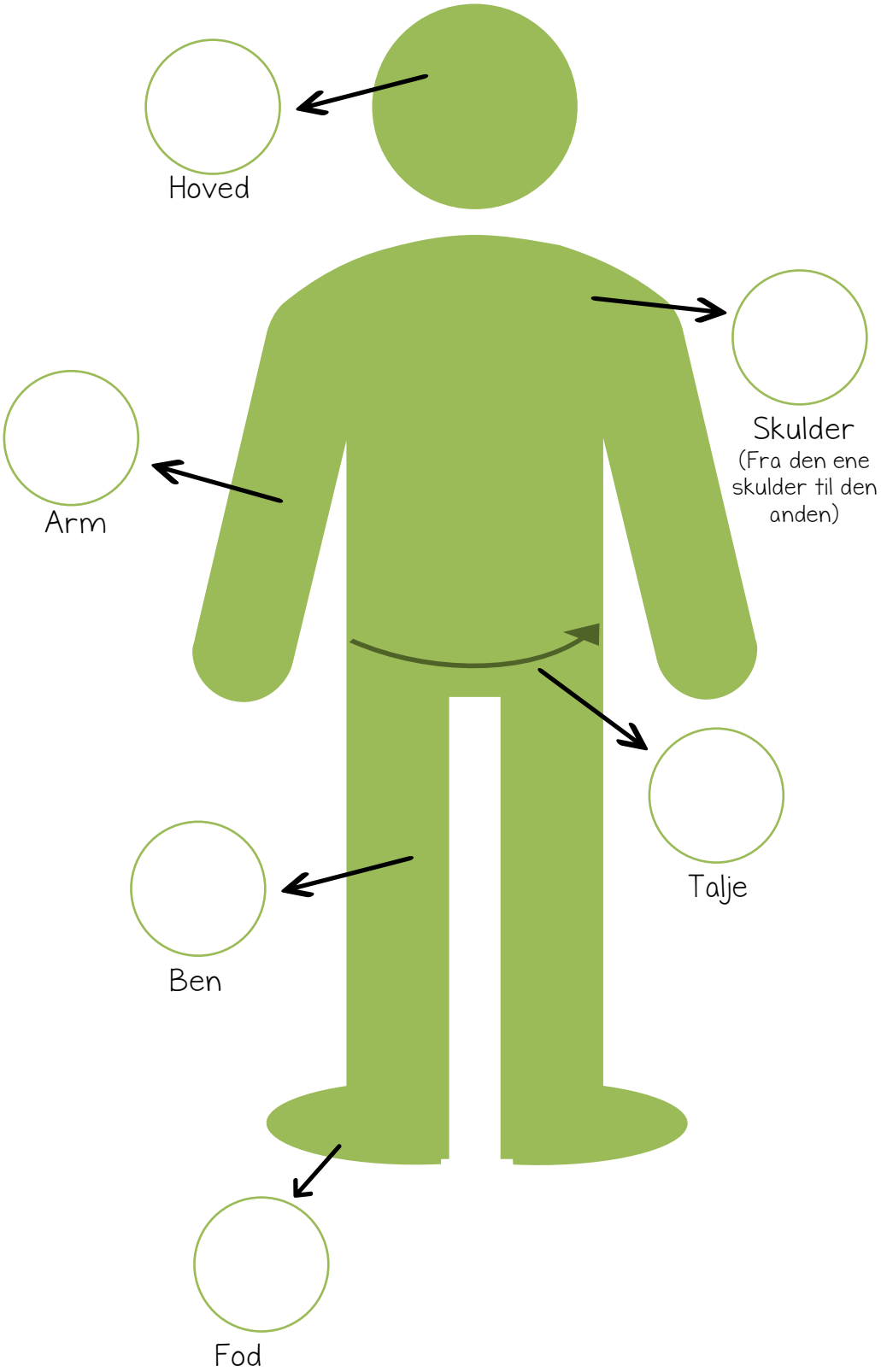

Mål din egen krop

Højde

Favn
(Fra fingerspids til fingerspids)

© opgaveskyen.dk

Vægt

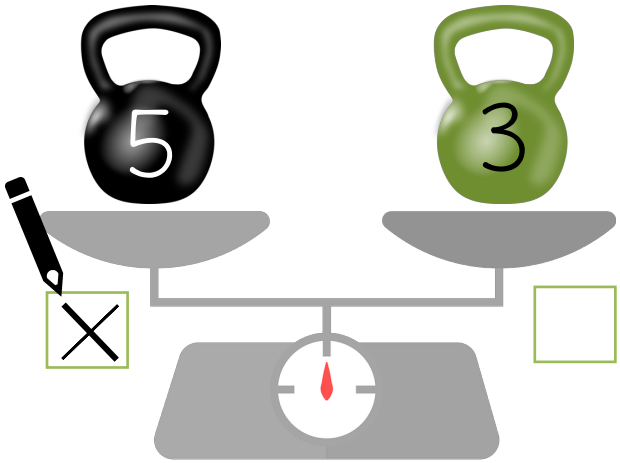

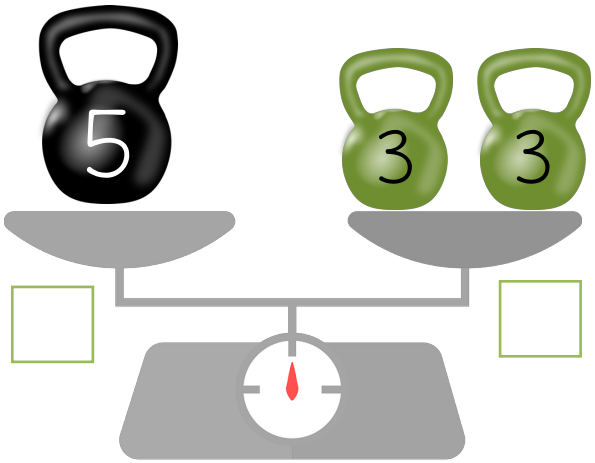

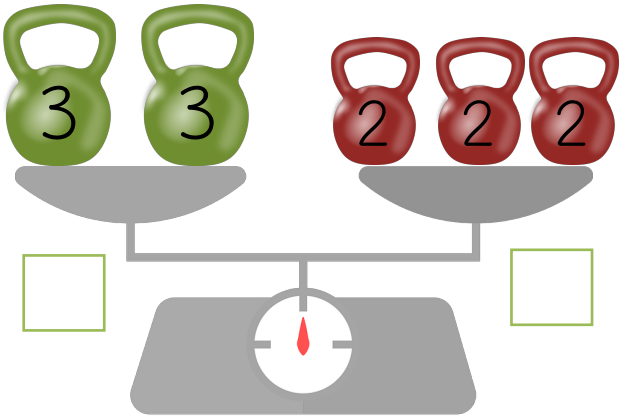

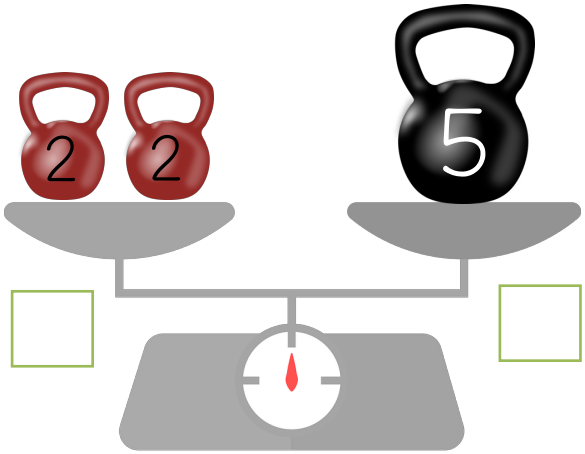

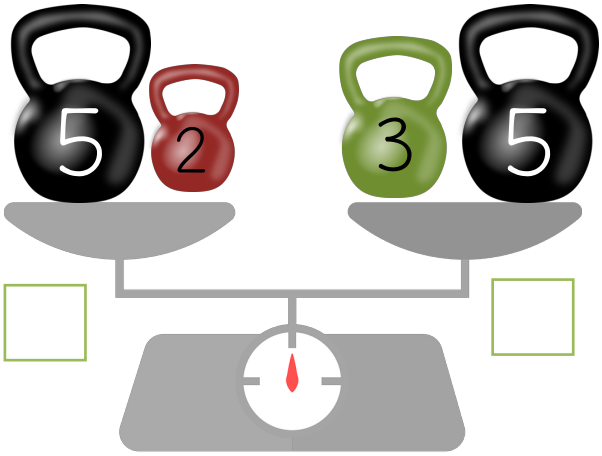

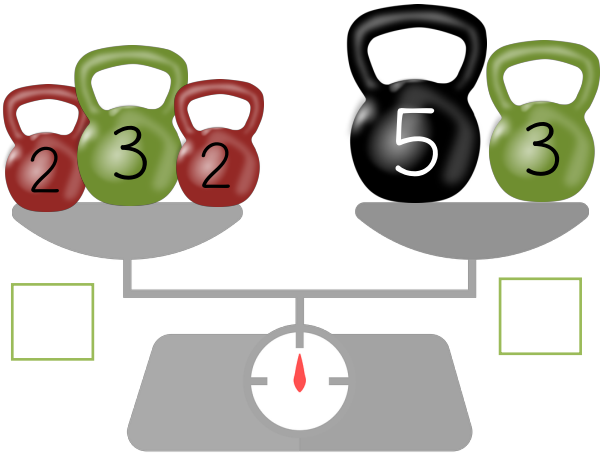

Hvilken er tungest? Sæt kryds i firkanten, hvor der er mest vægt.

© opgaveskyen.dk

Mål

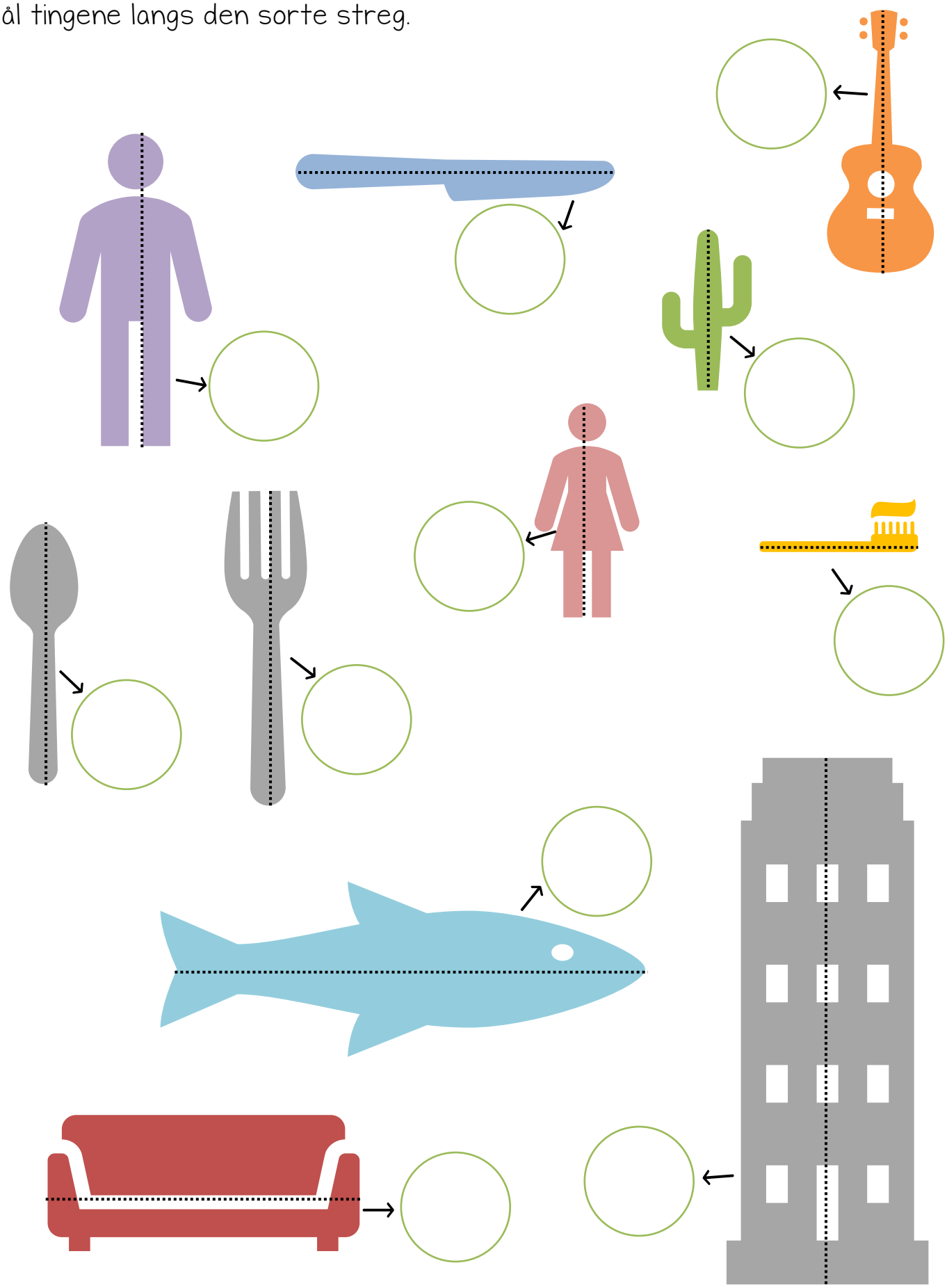

Mål tingene langs den sorte streg.

Filnavn:	mål og vægt.docx
Bibliotek:	/Users/mette/Library/Containers/com.microsoft.Word/Data/Documents
Skabelon:	/Users/mette/Desktop/Matematik 1. klasse/måling 1klasse.dotx
Titel:	
Emne:	
Forfatter:	METTE SANDLYKKE
Nøgleord:	
Kommentarer:	
Oprettelsesdato:	24/04/2019 19.10.00
Versionsnummer:	2
Senest gemt:	24/04/2019 19.10.00
Senest gemt af:	METTE SANDLYKKE
Redigeringstid:	0 minutter
Senest udskrevet:	24/04/2019 19.10.00
Ved seneste fulde udskrift	
Sider:	6
Ord:	110
Tegn:	1.948 (ca.)