MATEMATIK

med tallene fra 1–20

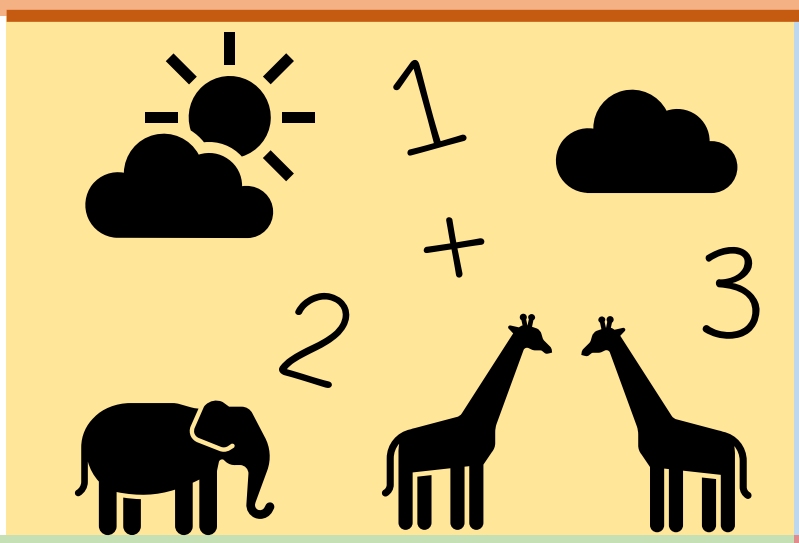

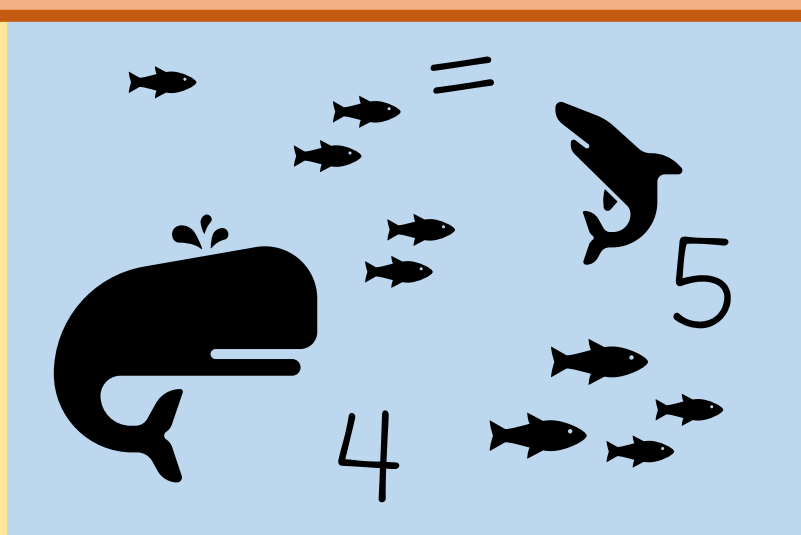

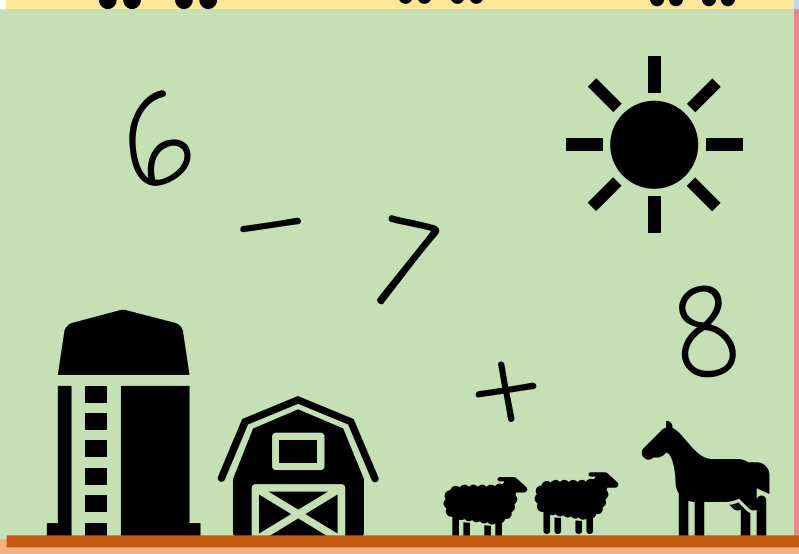

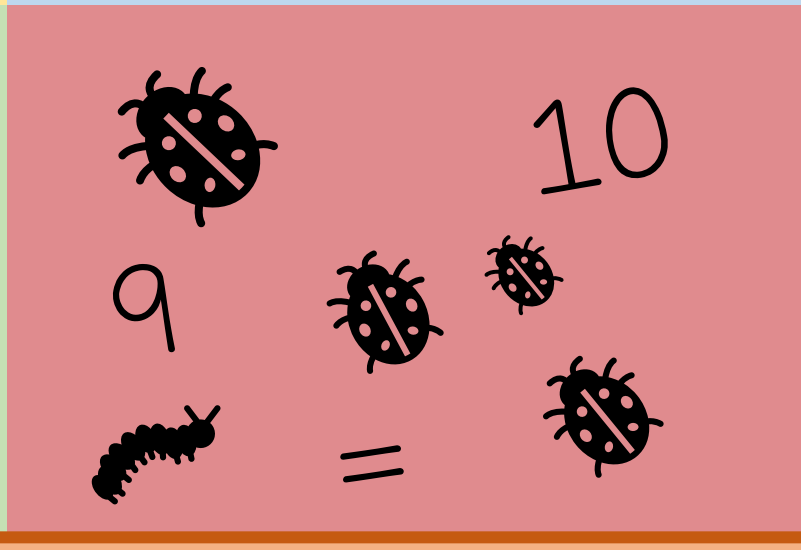

NAVN:

KLASSE:

Talrækkefølge ★ Plus ★ Minus ★ Geometri ★ Mål og vægt ★ Mønter

© opgaveskyen.dk

Tælle

Skriv tallene fra 1 – 10

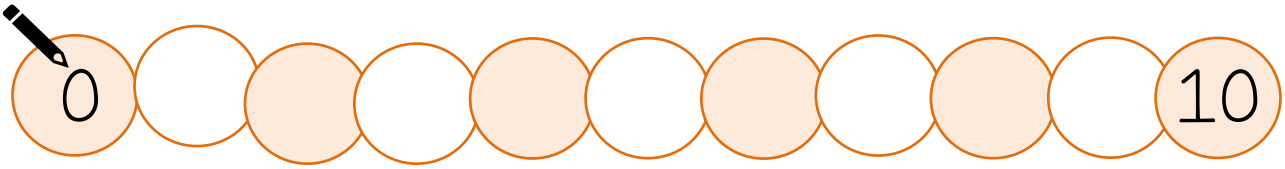

Skriv det tal, som terningen viser

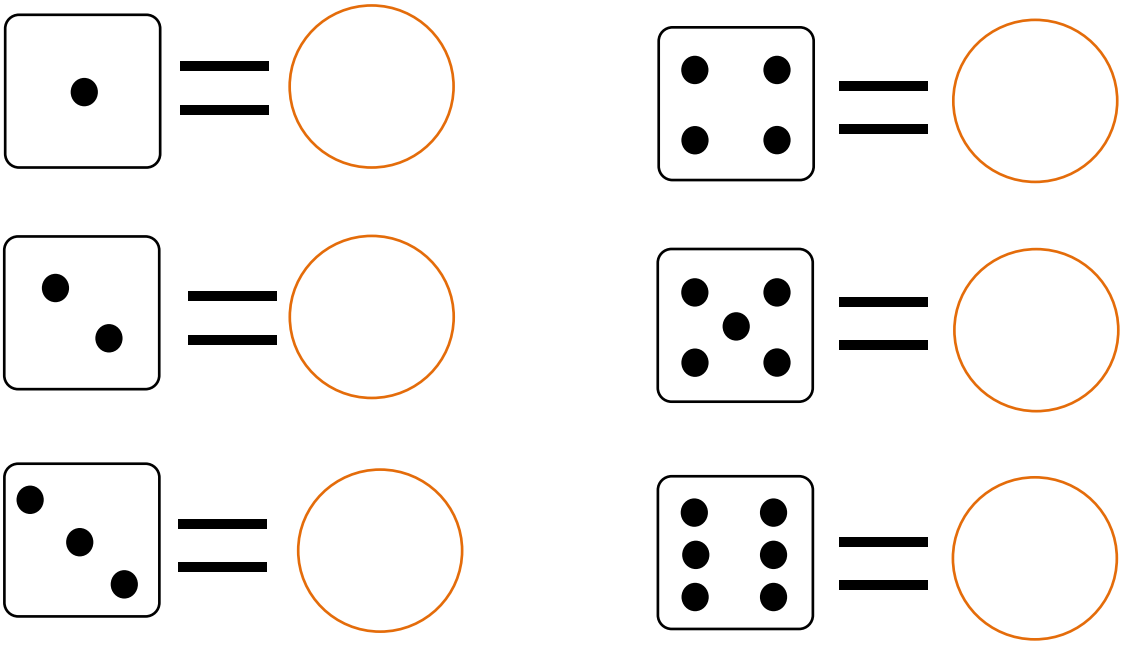

Tegn øjnene på terningen

3 = ☐

1 = ☐

5 = ☐

4 = ☐

© opgaveskyen.dk

Tælle

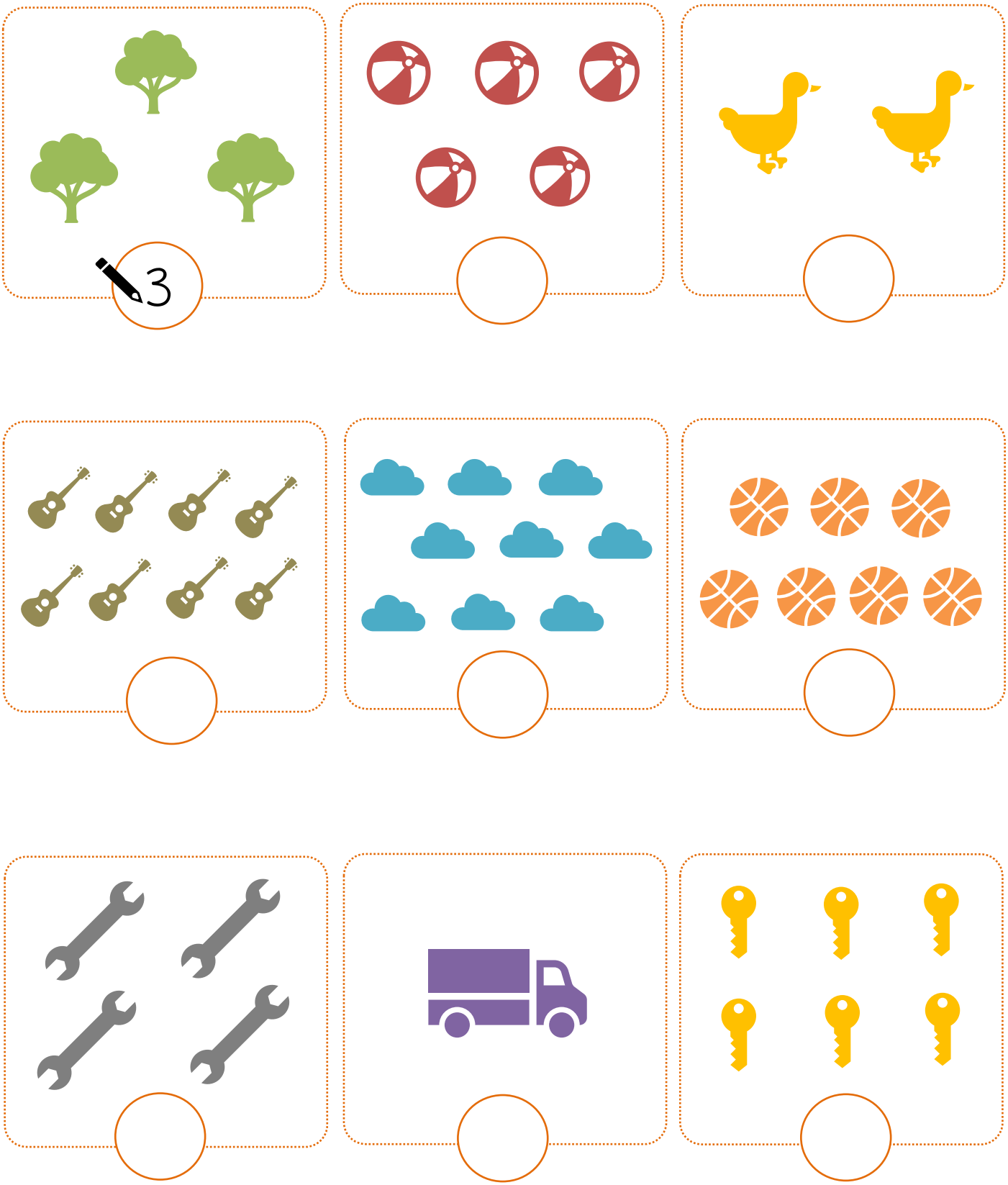

Tæl og skriv tallet i cirklen.

© opgaveskyen.dk

Tælle

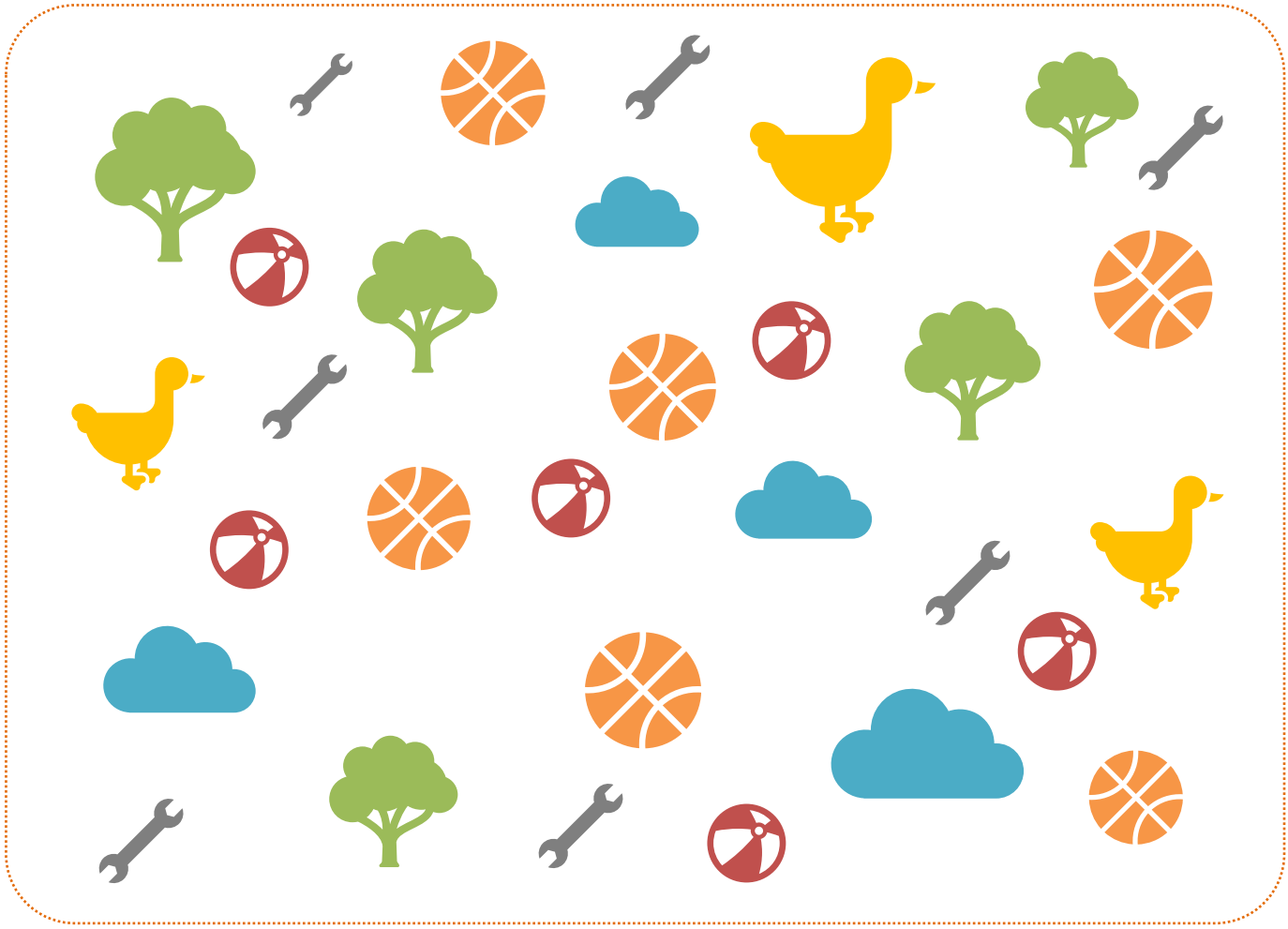

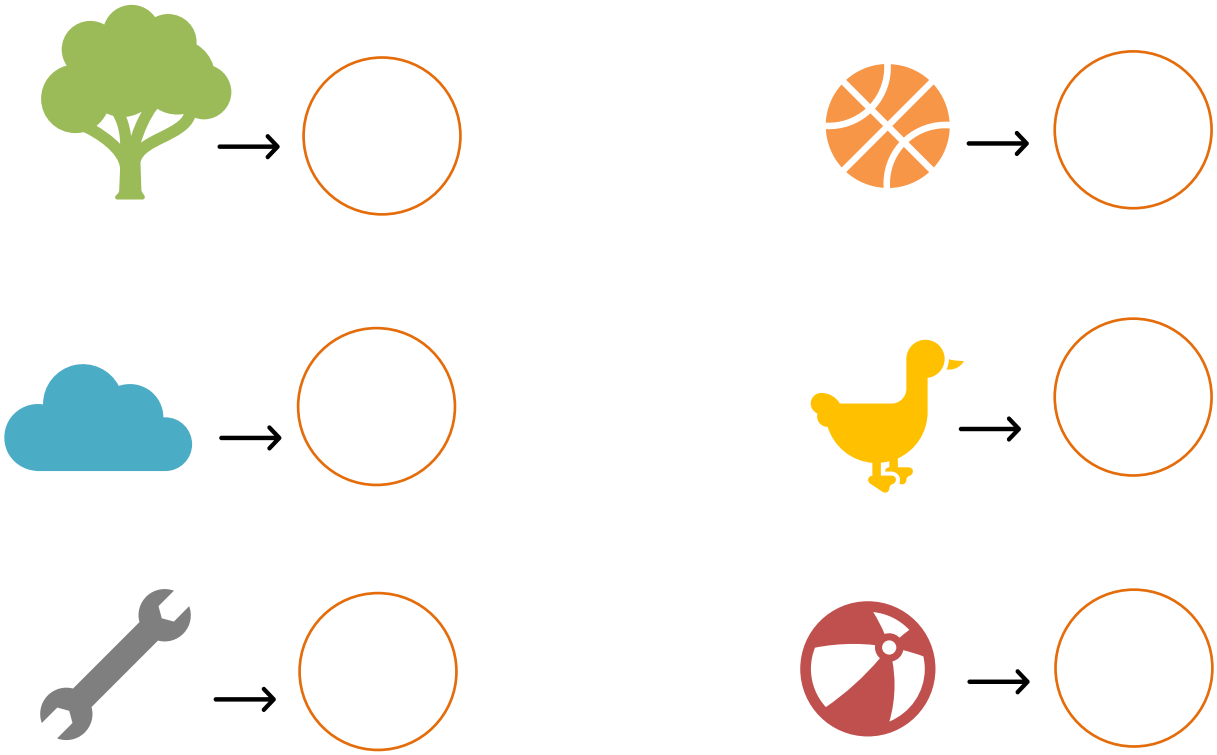

Hvor mange er der af hver?

© opgaveskyen.dk

Tælle

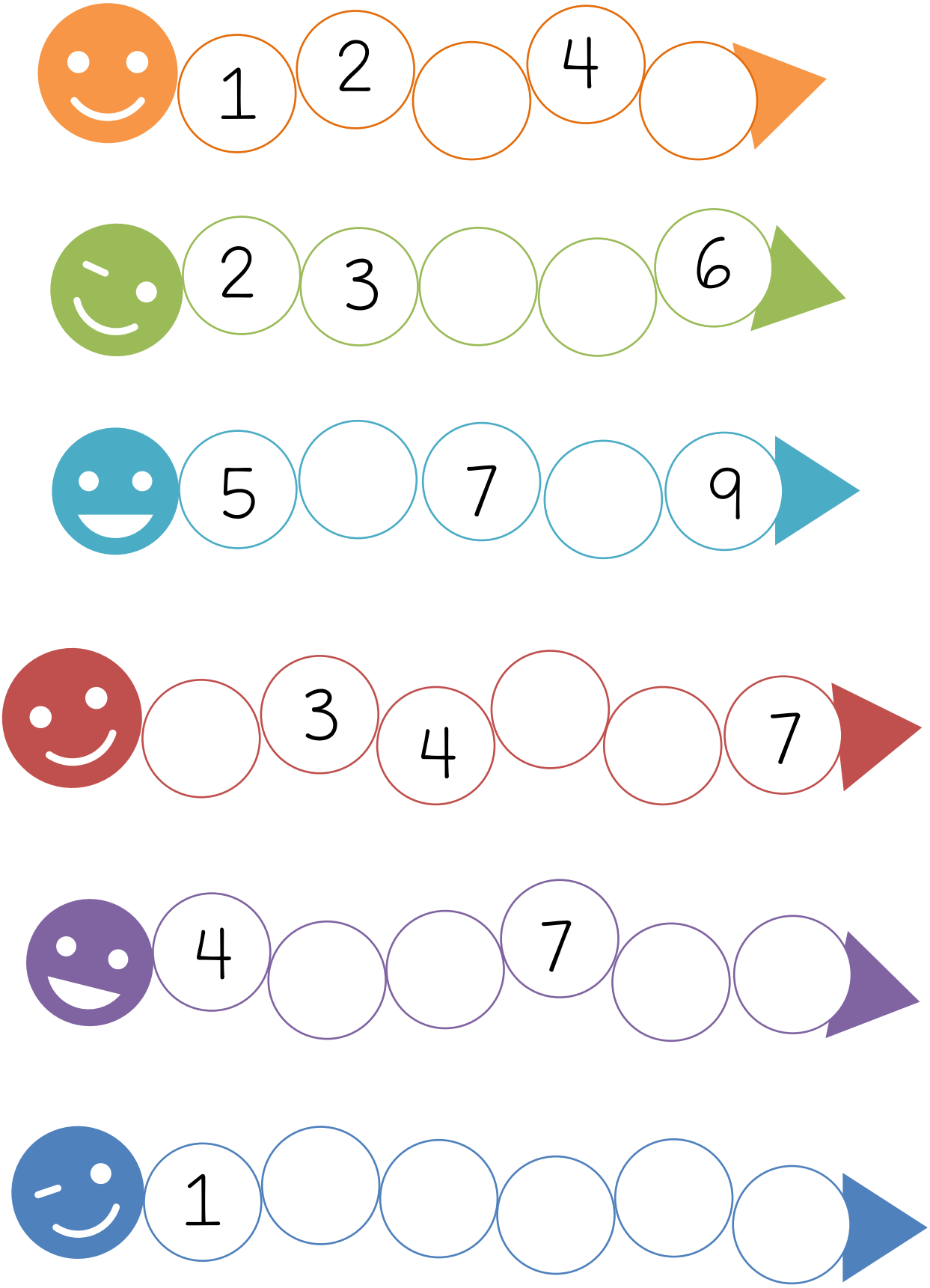

Skriv de tal, der mangler.

© opgaveskyen.dk

Tælle

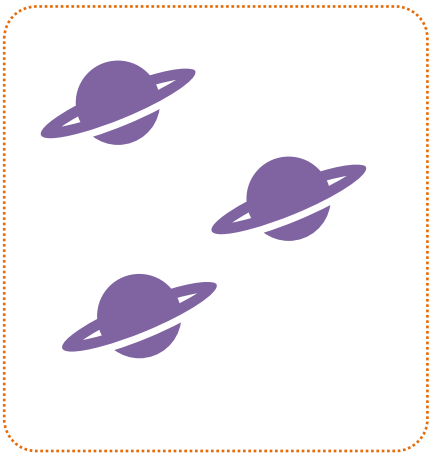

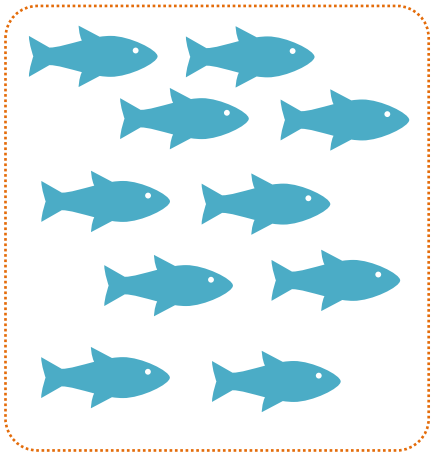

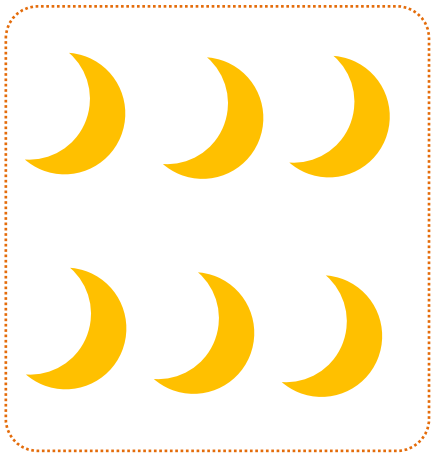

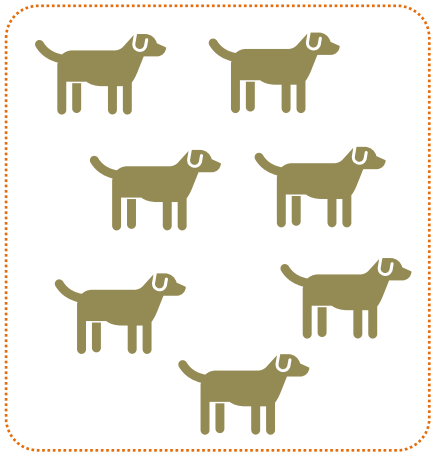

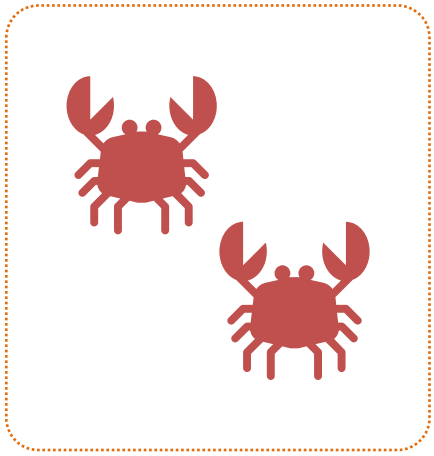

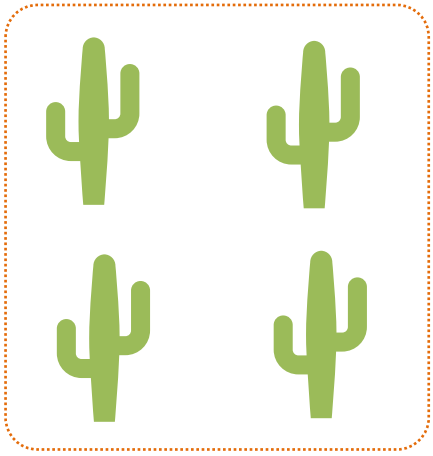

Tæl og sæt streg til det rigtige tal.

7

4

2

3

6

10

© opgaveskyen.dk

Tælle

Farv så mange, som tallet viser

6 →

2 →

9 →

1 →

5 →

7 →

10 →

3 →

© opgaveskyen.dk

Lige eller ulige?

Skriv tallene i de kasser, de hører til.

2 7 4 5 1 10 8 3 6 9

Lige tal	Ulige tal

Farv ænderne med LIGE tal i.

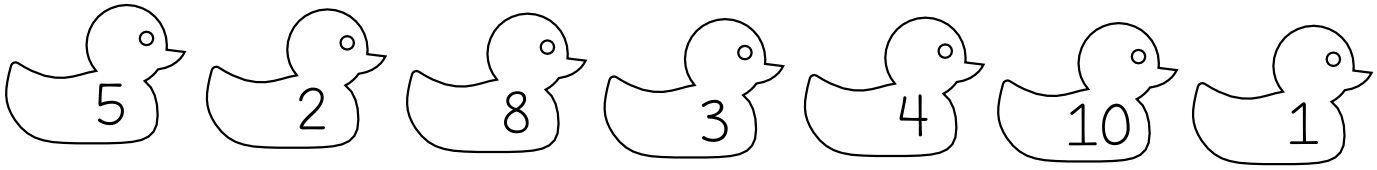

Farv kjolerne med ULIGE tal i.

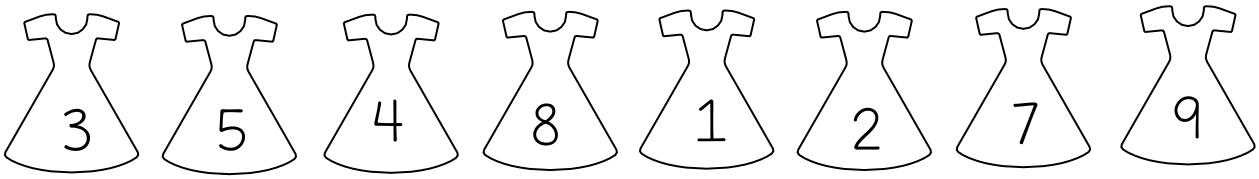

© opgaveskyen.dk

Tælle

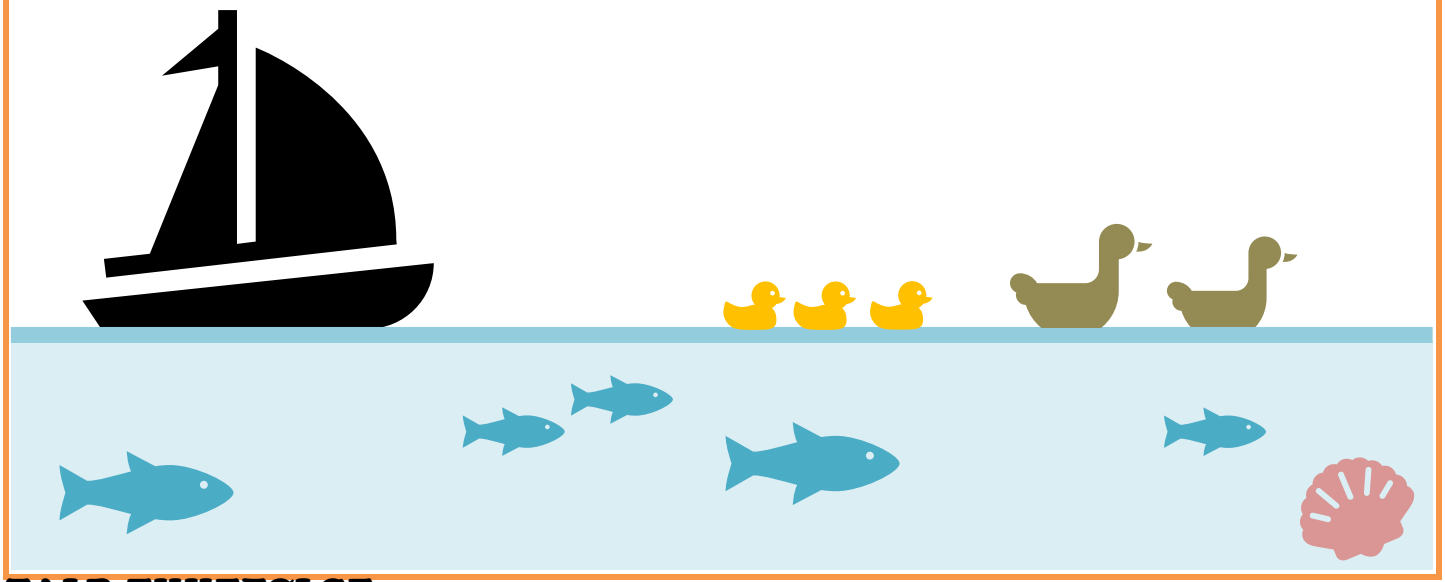

Farv så mange kasser, som tallet viser

1 →

4 →

6 →

5 →

3 →

10 →

7 →

2 →

8 →

9 →

© opgaveskyen.dk

Tælle

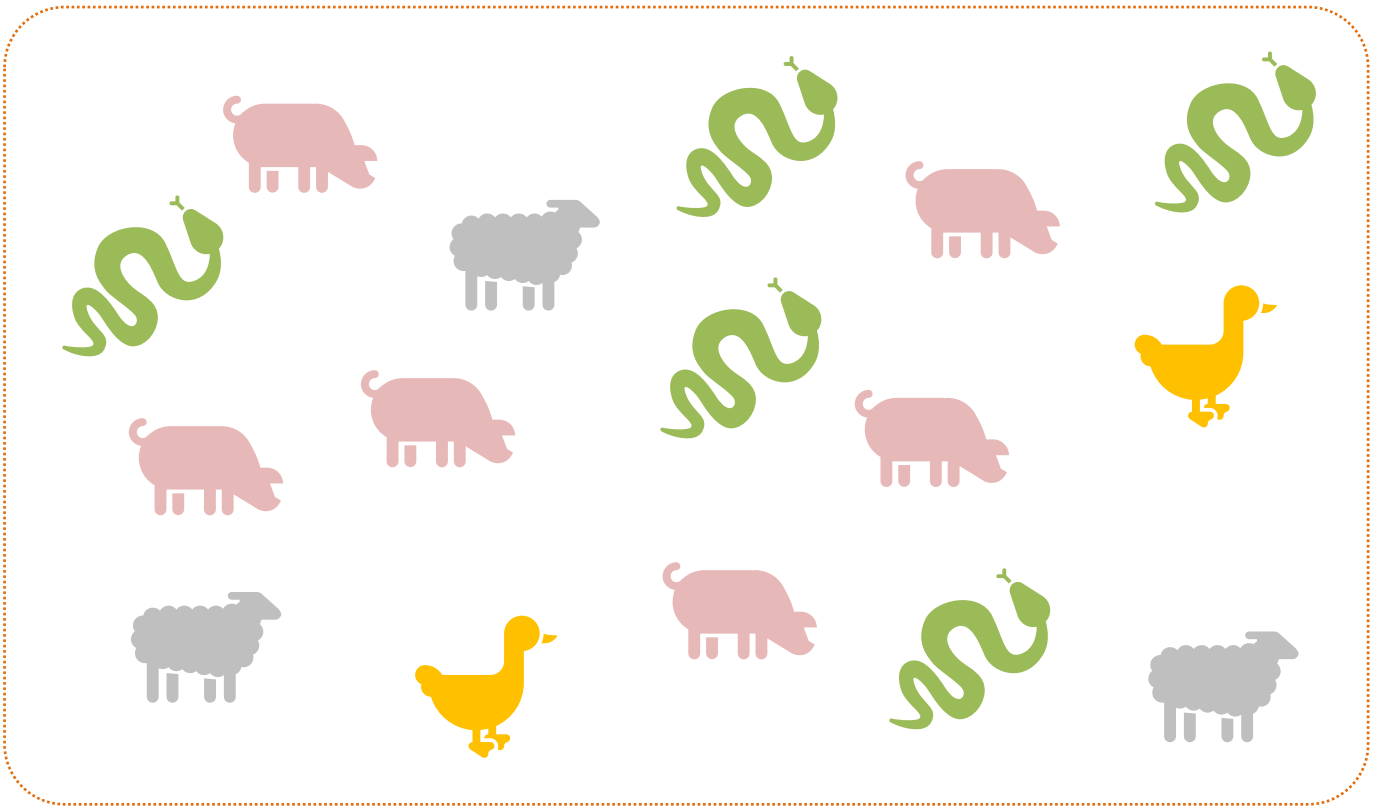

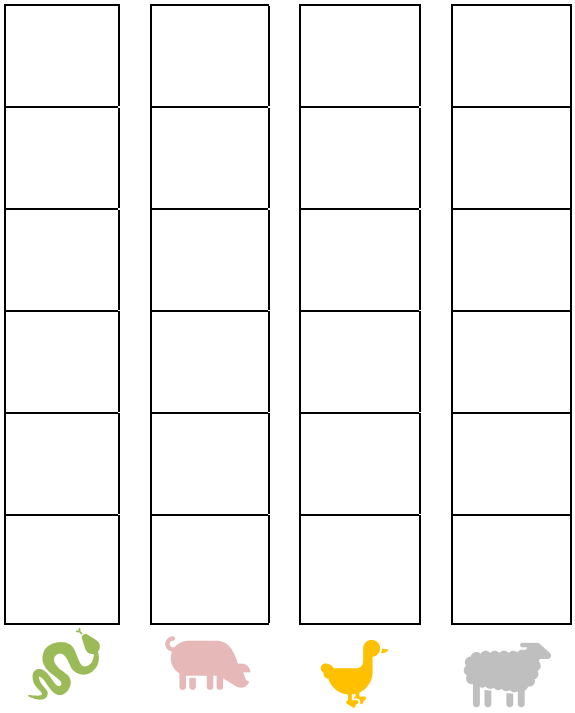

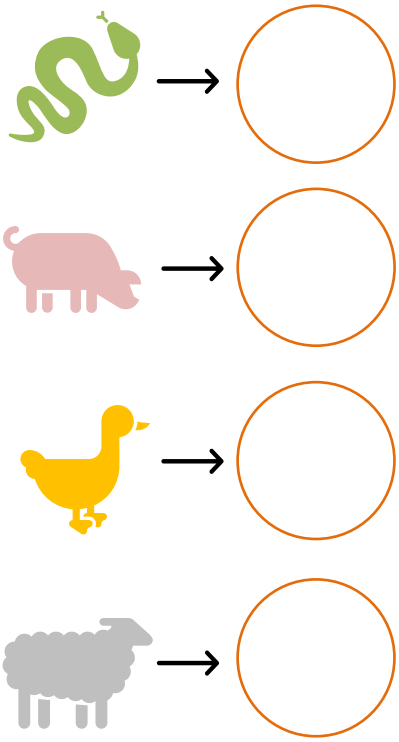

Tæl dyrene og skriv, hvor mange der er i cirklerne. Farv felterne, så det passer med antal.

Sæt ring:

FLEST: 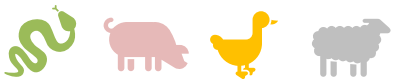

FÆRREST: 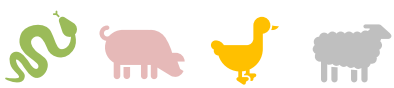

© opgaveskyen.dk

Tælle

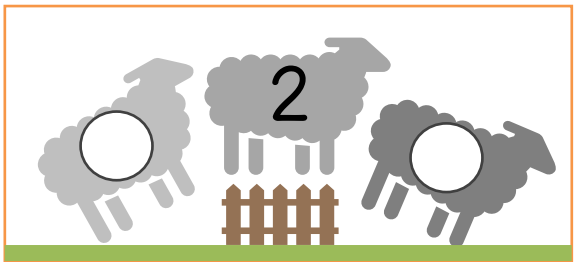

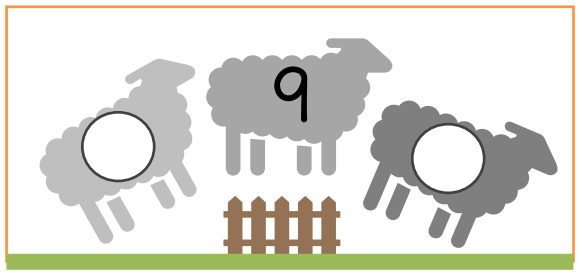

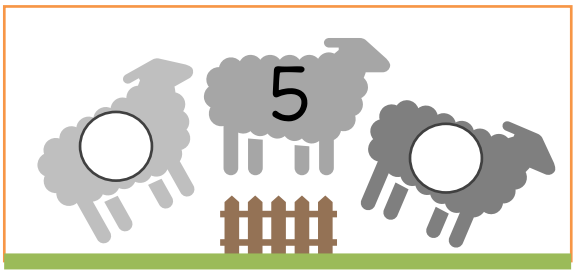

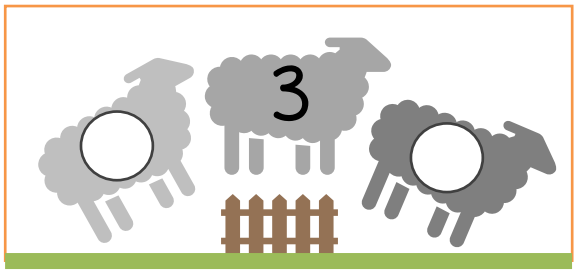

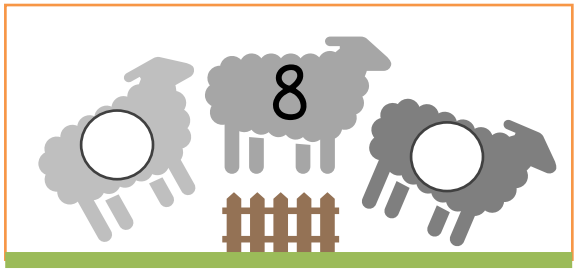

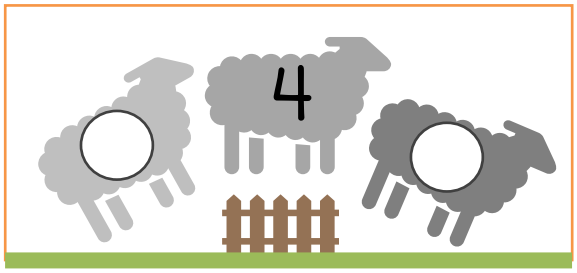

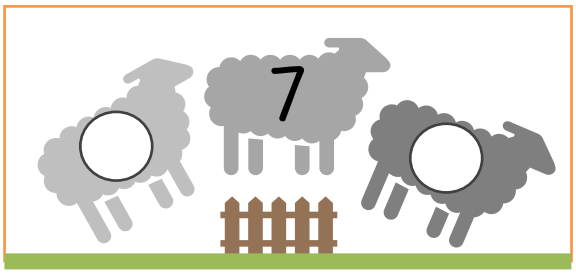

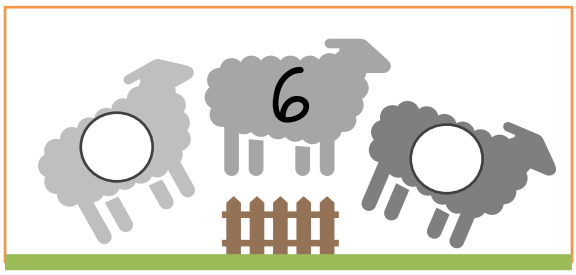

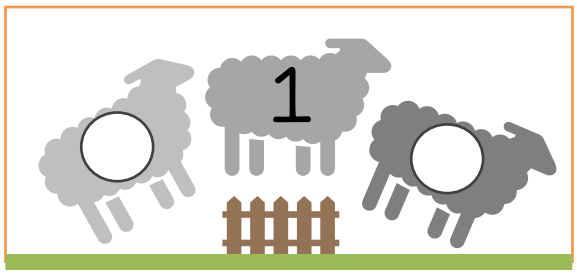

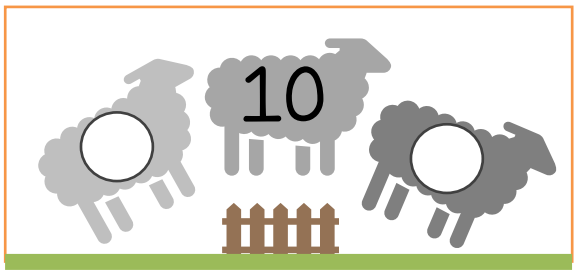

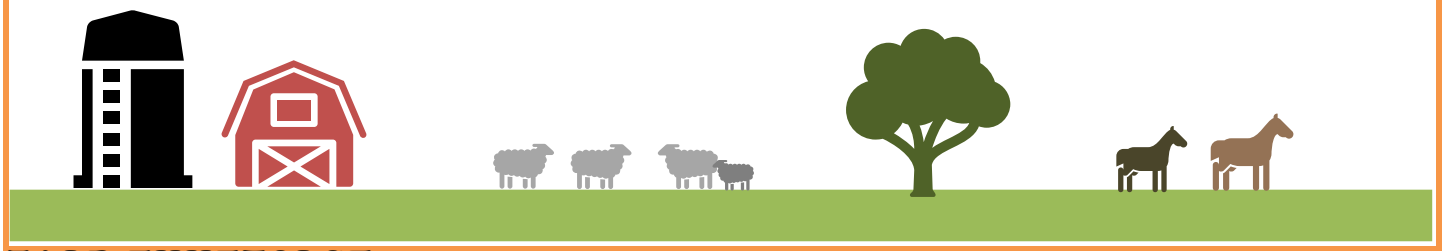

Skriv tallet FØR og EFTER

© opgaveskyen.dk

Tal i ord

Sæt et kryds over de forkerte tal

EN	7 8 1
FIRE	4 6 5
TI	8 10 2
OTTE	8 2 4
SEKS	6 5 7
NI	4 6 9
SYV	2 7 3
TO	6 2 3
TRE	3 8 7
FEM	5 9 1

© opgaveskyen.dk

Tal i ord

Skriv tallene som ord

1

2

3

4

5

6

7

8

9

10

en to tre fire
fem seks syv
otte ni ti

© opgaveskyen.dk

Tælle

Forbind tallene i den rigtige rækkefølge fra 1 til 10.

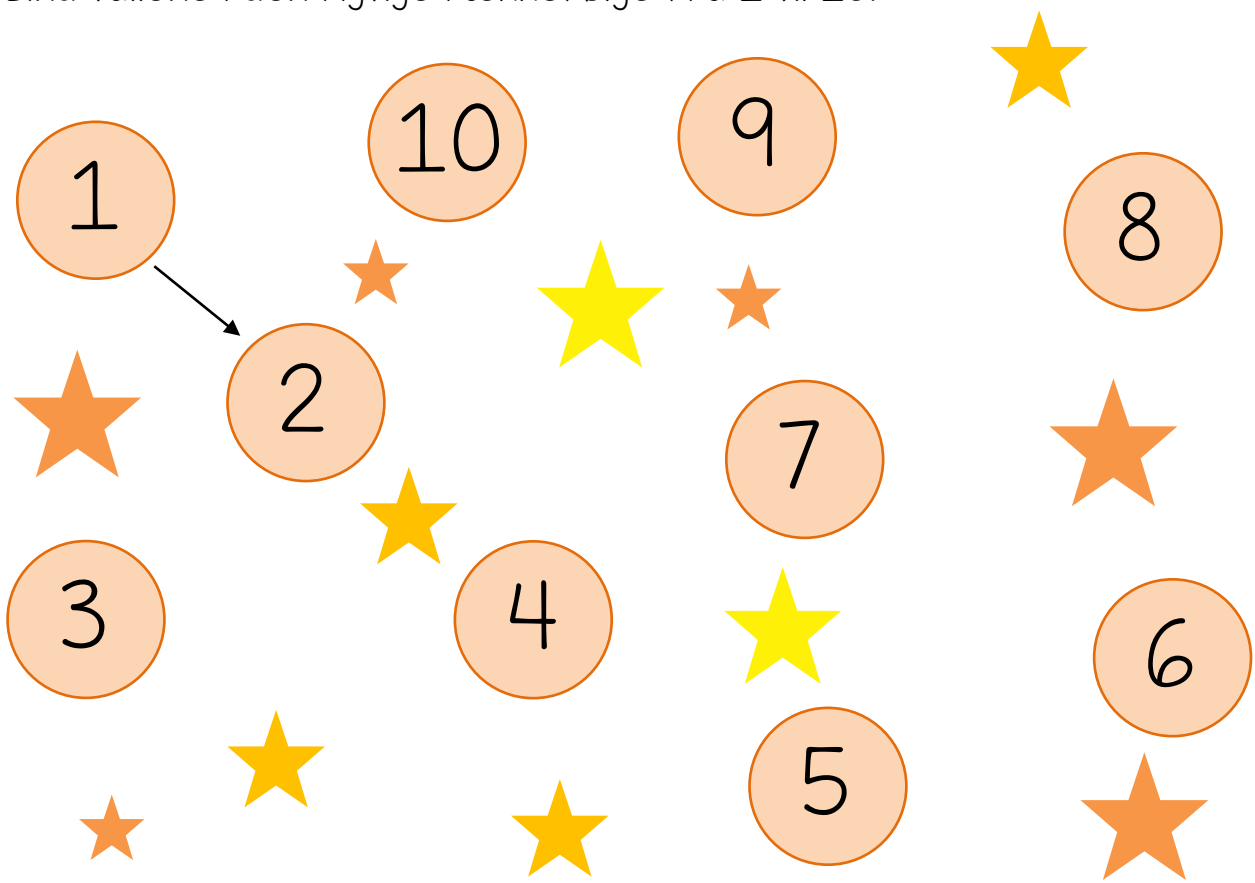

Farv dyret med det STØRSTE tal i hver række.

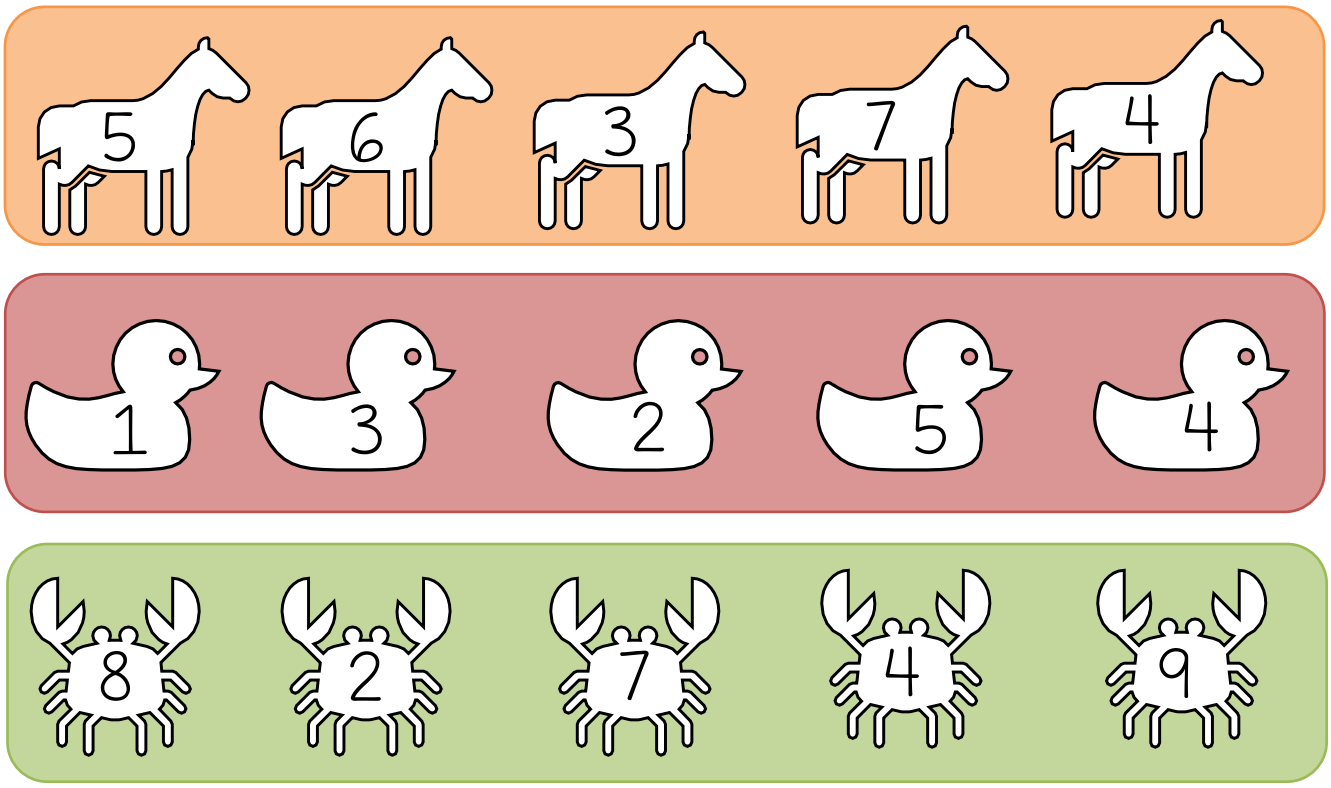

© opgaveskyen.dk

Tal-linje

Tæl og sæt en streg til tal-linjen

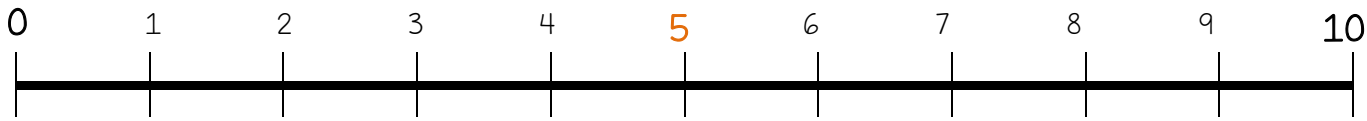

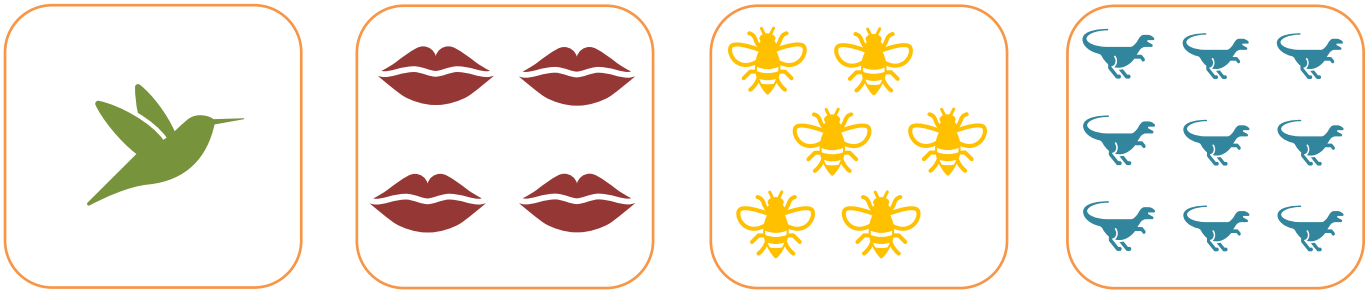

Sæt en streg fra tal til tal-linjen.

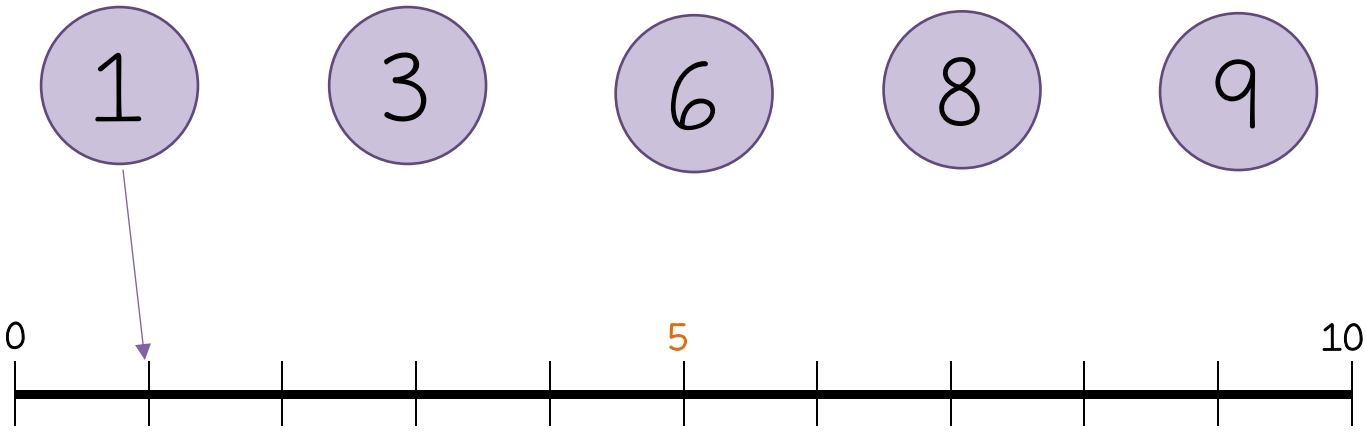

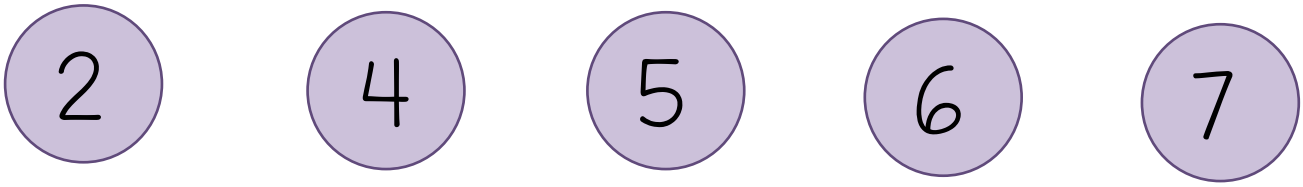

© opgaveskyen.dk

Plus +

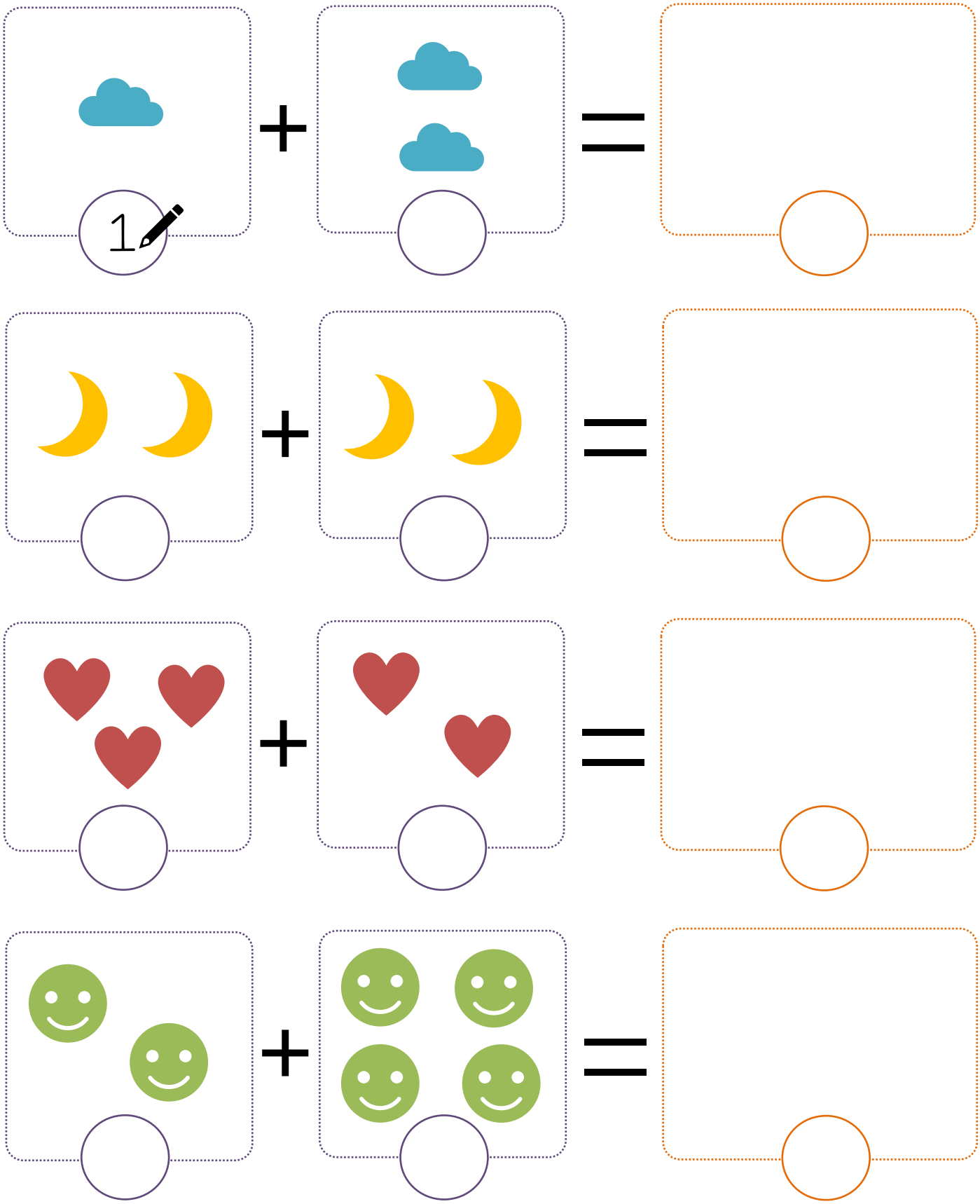

Tæl og skriv tallet i cirklen. Plus tallene og tegn det rigtige antal.

© opgaveskyen.dk

Plus +

Løs regnestykkerne.

1 + 1 = ◯

1 + 2 = ◯

2 + 2 = ◯

2 + 3 = ◯

3 + 4 = ◯

4 + 2 = ◯

1 + 4 = ◯

1 + 5 = ◯

3 + 5 = ◯

5 + 2 = ◯

4 + 5 = ◯

5 + 5 = ◯

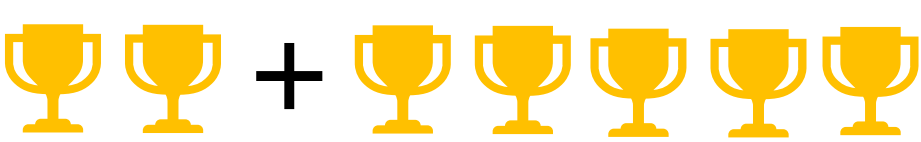 + = ◯

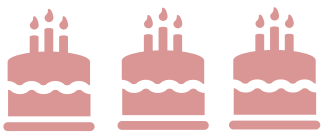 + 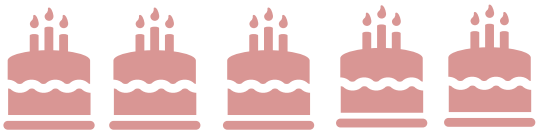 = ◯

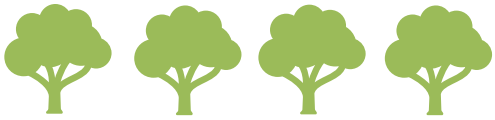 + 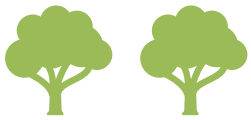 = ◯

© opgaveskyen.dk

Plus +

Farv så mange, som regnestykket giver.

5 + 2 =

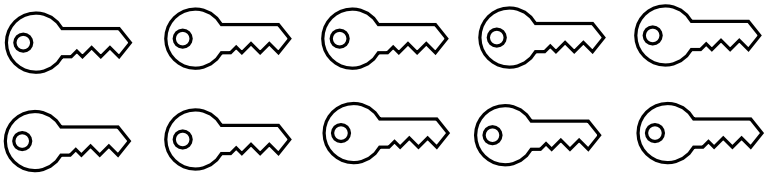

4 + 1 =

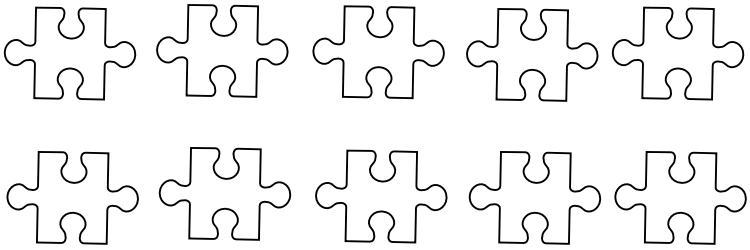

8 + 1 =

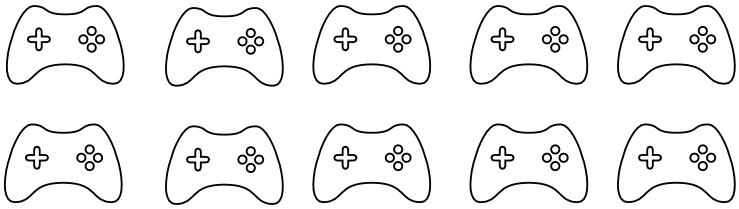

6 + 3 =

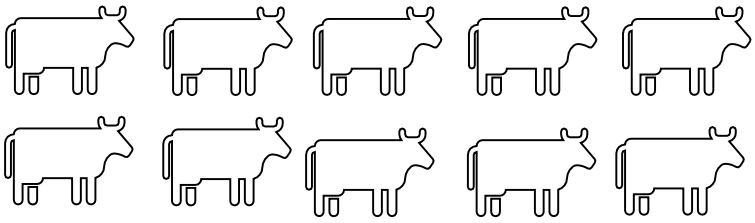

8 + 1 =

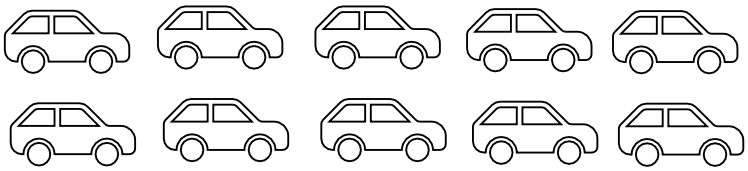

8 + 1 =

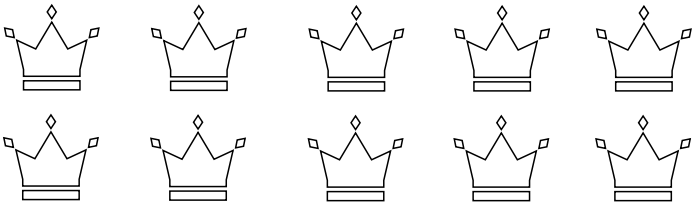

© opgaveskyen.dk

Tier-venner

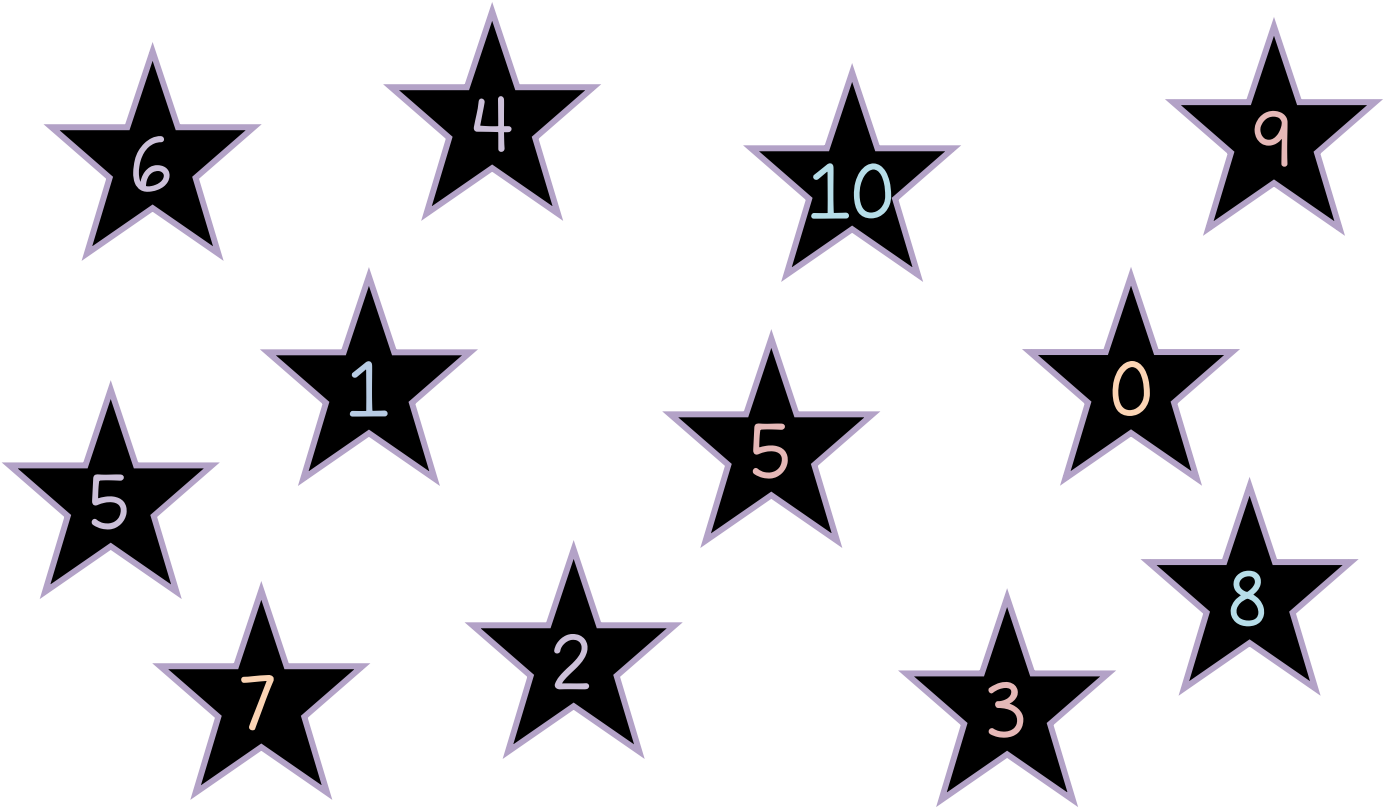

Sæt en streg mellem to tal, der tilsammen giver 10.

Skriv det tal, der mangler, så regnestykket giver 10.

1 + ◯ = 10

◯ + 8 = 10

3 + ◯ = 10

◯ + 6 = 10

5 + ◯ = 10

◯ + 10 = 10

© opgaveskyen.dk

Tier-venner

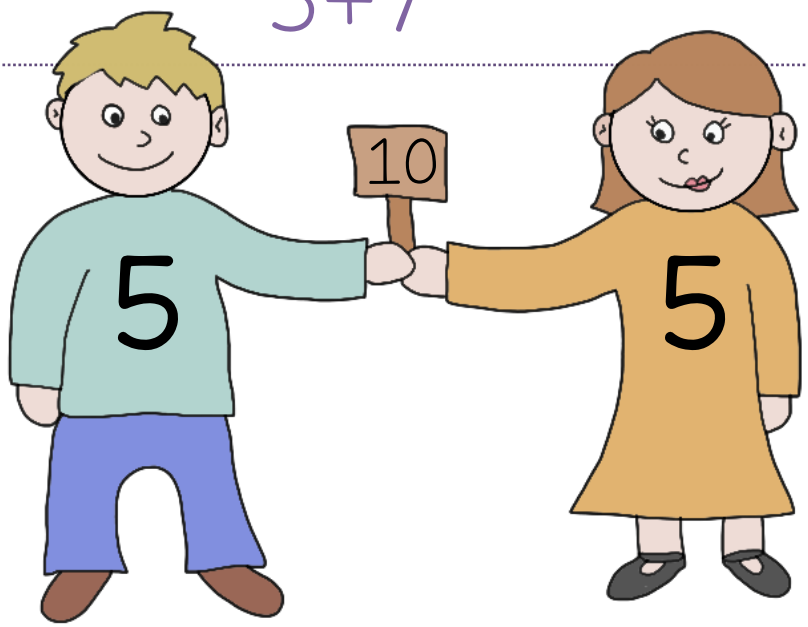

Find de regnestykker, der giver 10. Sæt en ring om dem.

5+5 7+1 3+1 4+6

3+5 6+3

8+2 1+6

7+3

7+2

1+9 3+2

5+2 3+5

6+4

2+1 9+1

10+0 3+7

© opgaveskyen.dk

Plus +

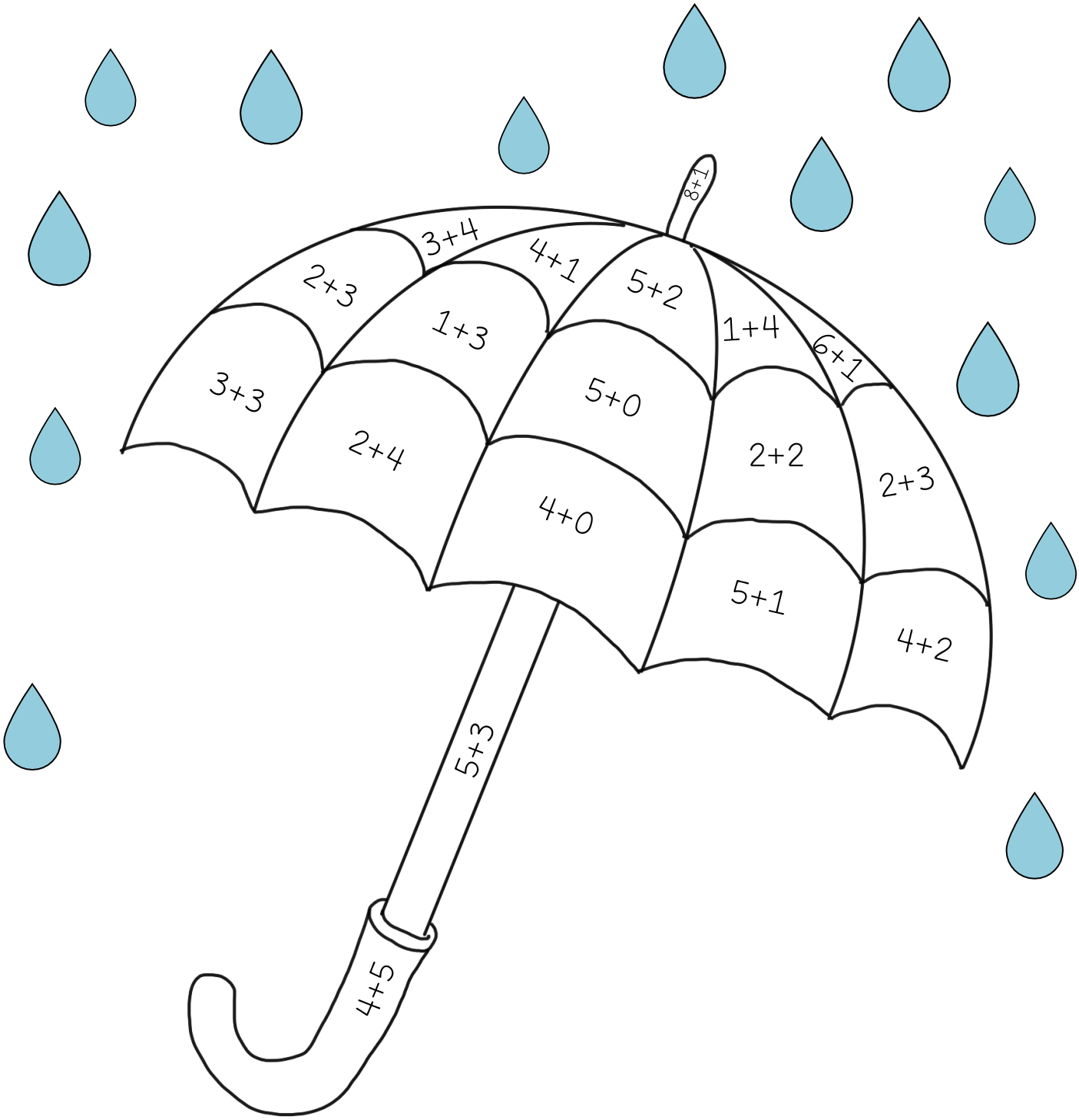

Farv den farve, der passer til resultatet

5 = ● 6 = ● 8 = ●

4 = ● 7 = ● 9 = ●

© opgaveskyen.dk

Plus +

Hvad giver regnestykket?

2+

3 = ☐
5 = ☐
2 = ☐
8 = ☐

3+

2 = ☐
6 = ☐
1 = ☐
7 = ☐

4+

1 = ☐
3 = ☐
2 = ☐
6 = ☐

5+

3 = ☐
5 = ☐
2 = ☐
8 = ☐

6+

1 = ☐
2 = ☐
3 = ☐
4 = ☐

0+

3 = ☐
9 = ☐
7 = ☐
10 = ☐

© opgaveskyen.dk

Plus +

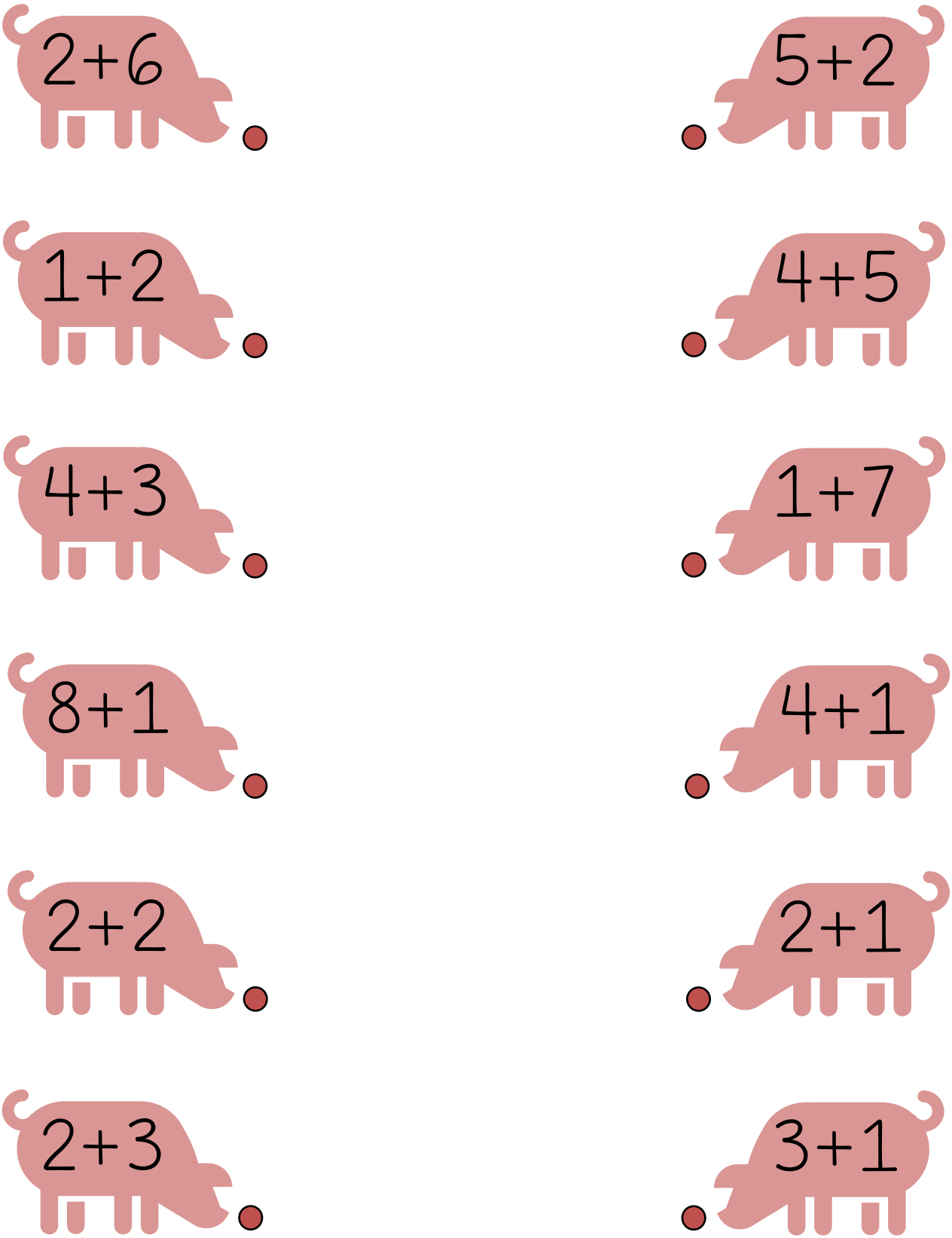

Sæt en streg mellem de grise, som giver samme resultat

© opgaveskyen.dk

Plus +

Løs regnestykkerne - udfyld de tomme vogne

2 + 1 = ☐ + 3 = ☐

1 + 4 = ☐ + 2 = ☐

3 + 4 = ☐ + 1 = ☐

6 + 1 = ☐ + 2 = ☐

5 + 2 = ☐ + 3 = ☐

1 + 1 = ☐ + 8 = ☐

© opgaveskyen.dk

Plus +

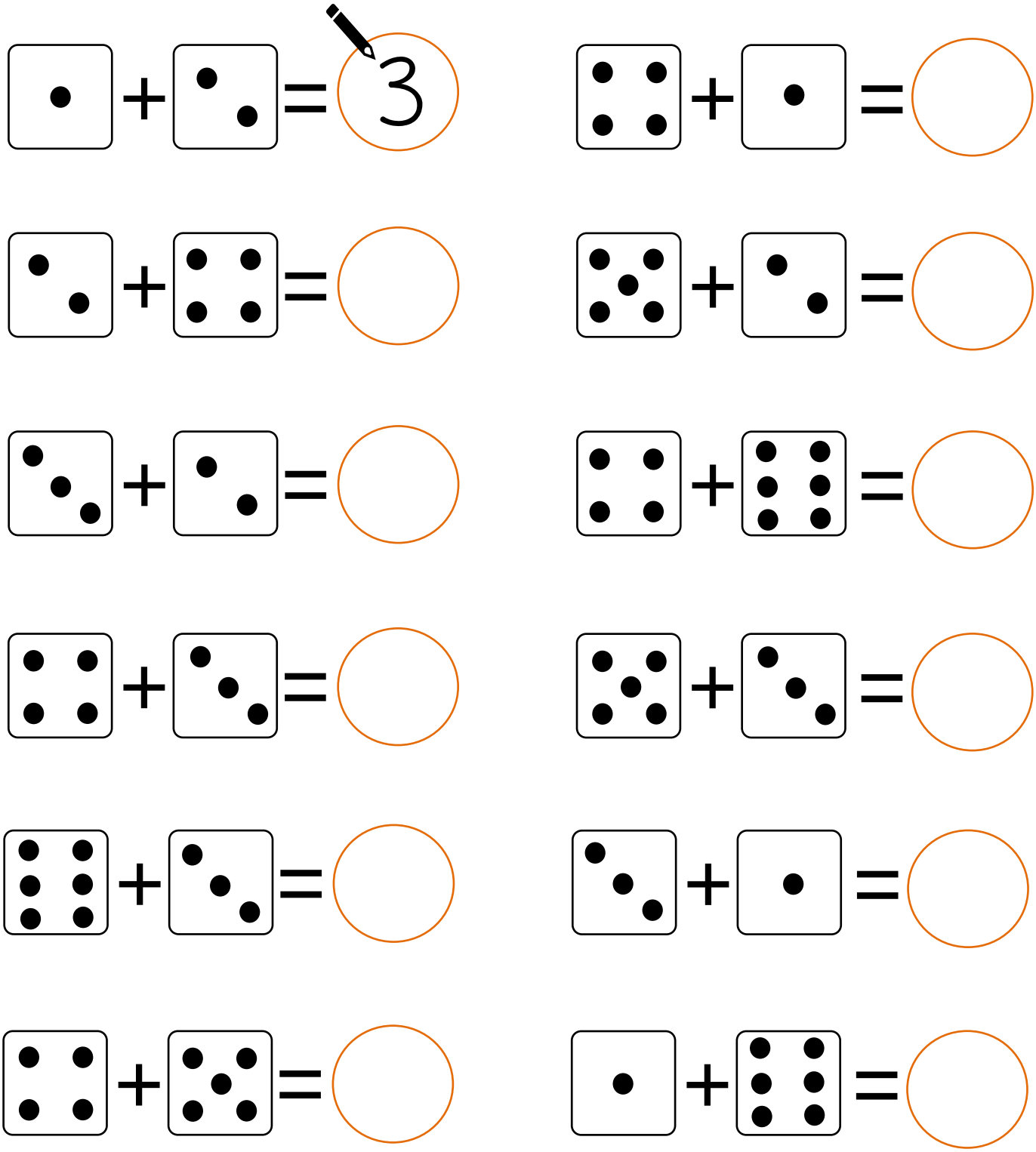

Hvor mange øjne giver terningerne tilsammen?

© opgaveskyen.dk

Plus +

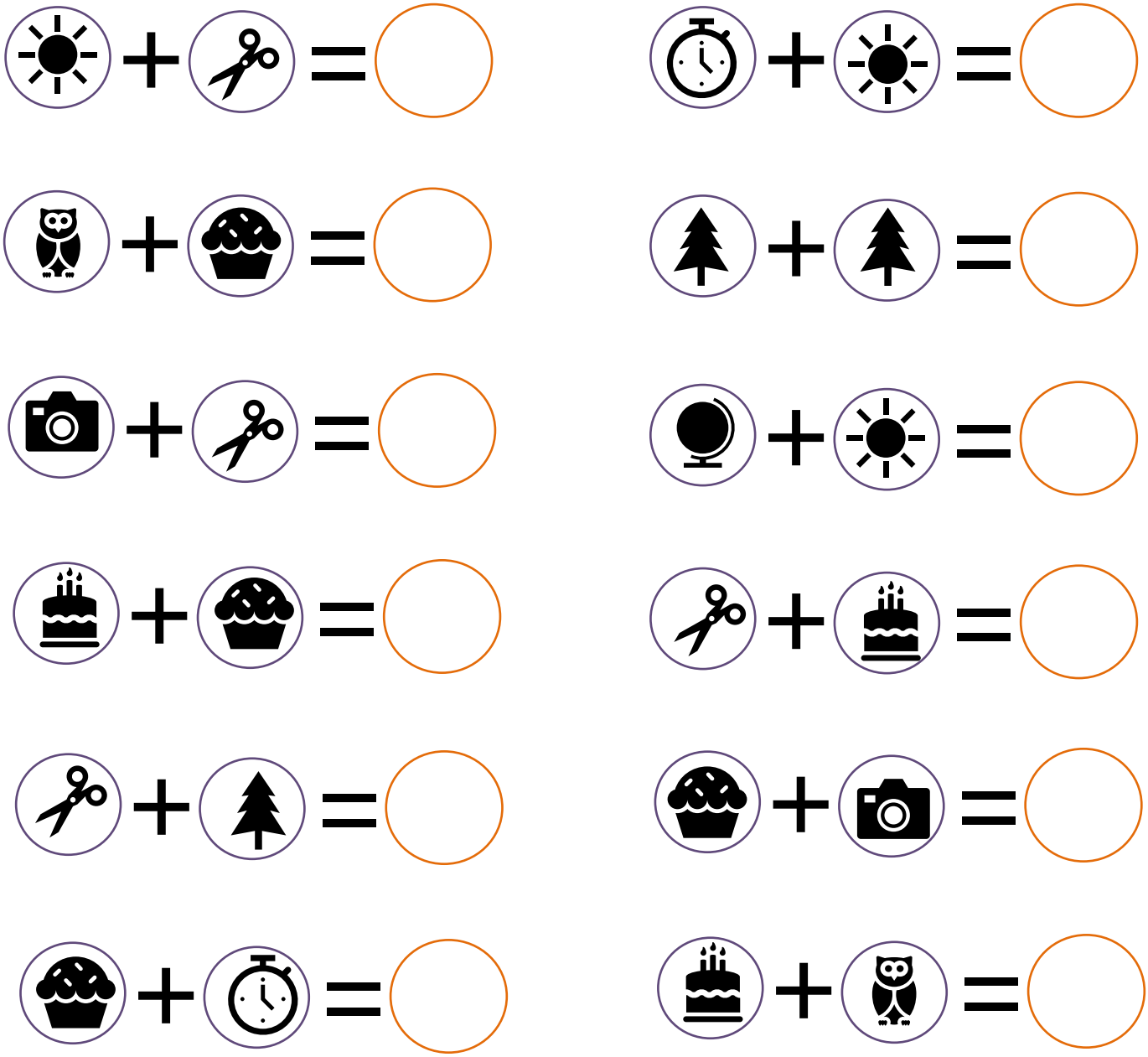

Løs regnestykkerne

1	2	3	4	5	6	7	8	9

© opgaveskyen.dk

Tælle baglæns

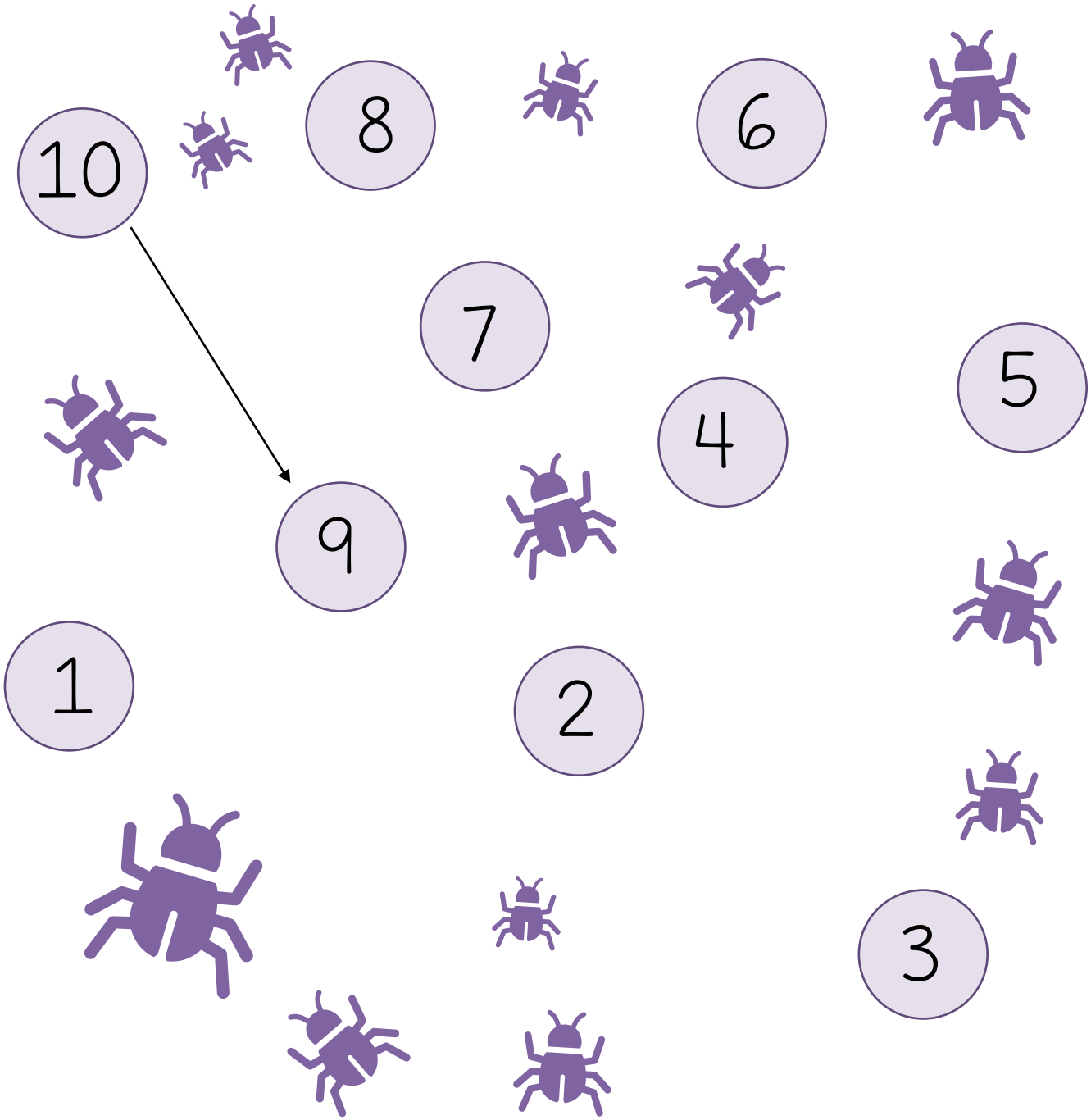

Skriv tallene fra 1–10 baglæns

10 0

Forbind tallene fra 10 til 1 i rigtig rækkefølge (tæl baglæns).

© opgaveskyen.dk

Minus

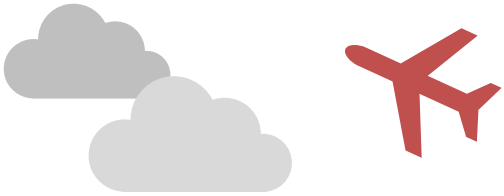

Løs regnestykkerne

4 – 2 =

5 – 3 =

9 – 3 =

7 – 5 =

8 – 4 =

6 – 1 =

4 – 3 =

7 – 2 =

10 – 7 =

10 – 2 =

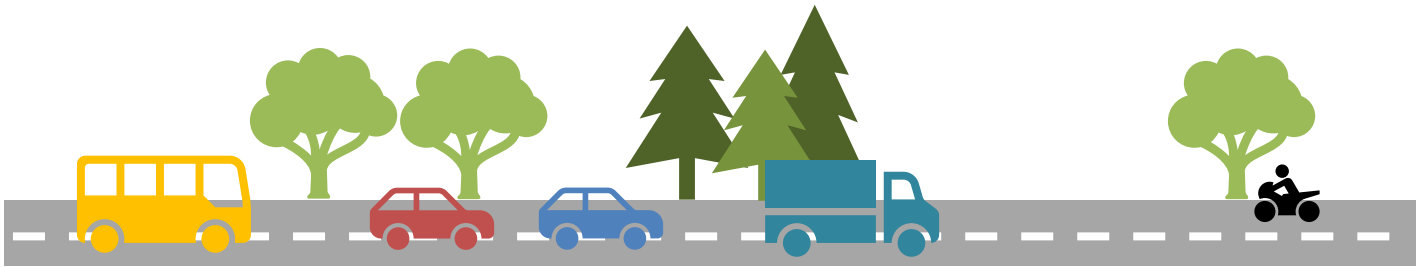

© opgaveskyen.dk

Minus

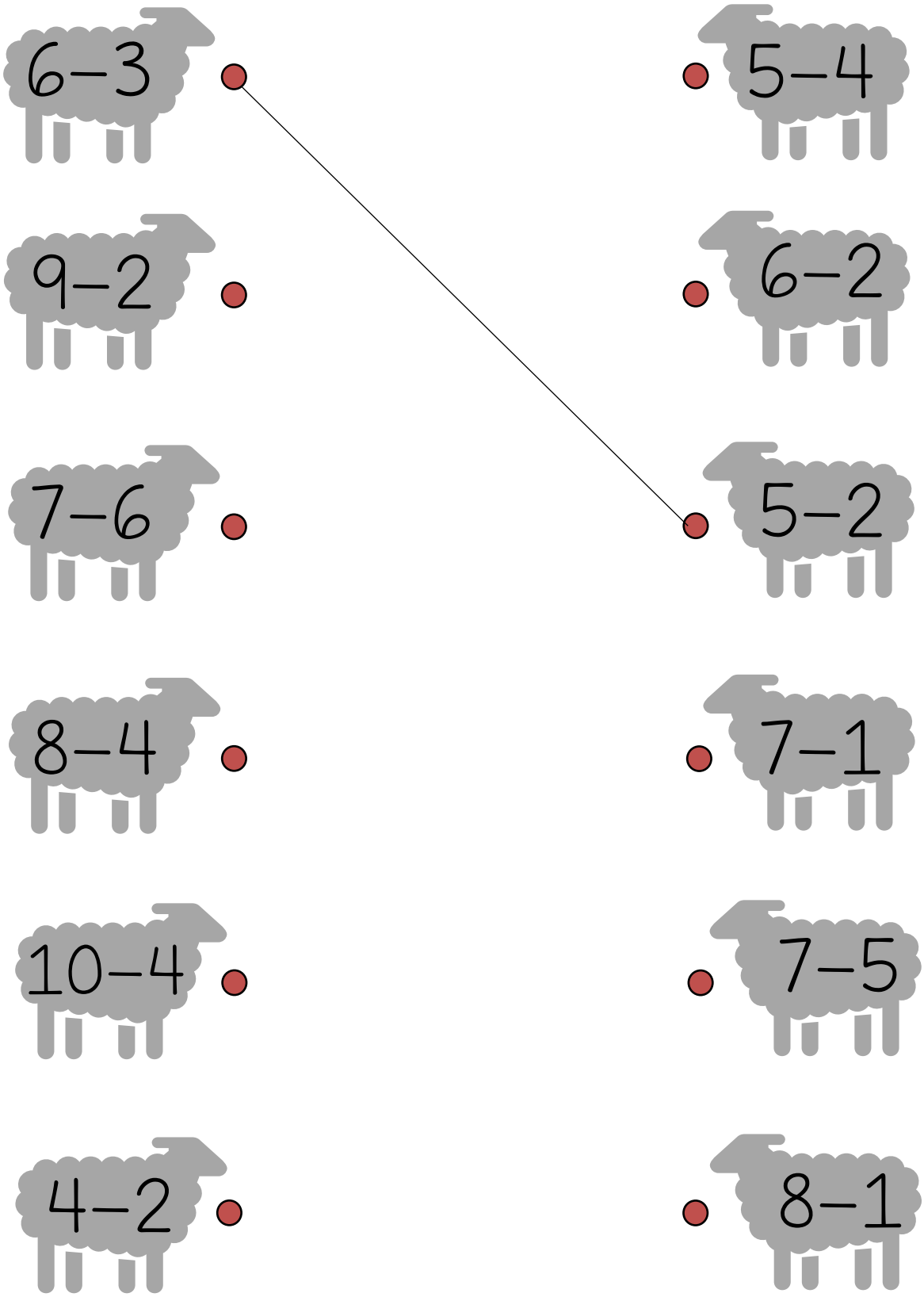

Sæt en streg mellem de får, som giver det samme resultat.

© opgaveskyen.dk

Minus

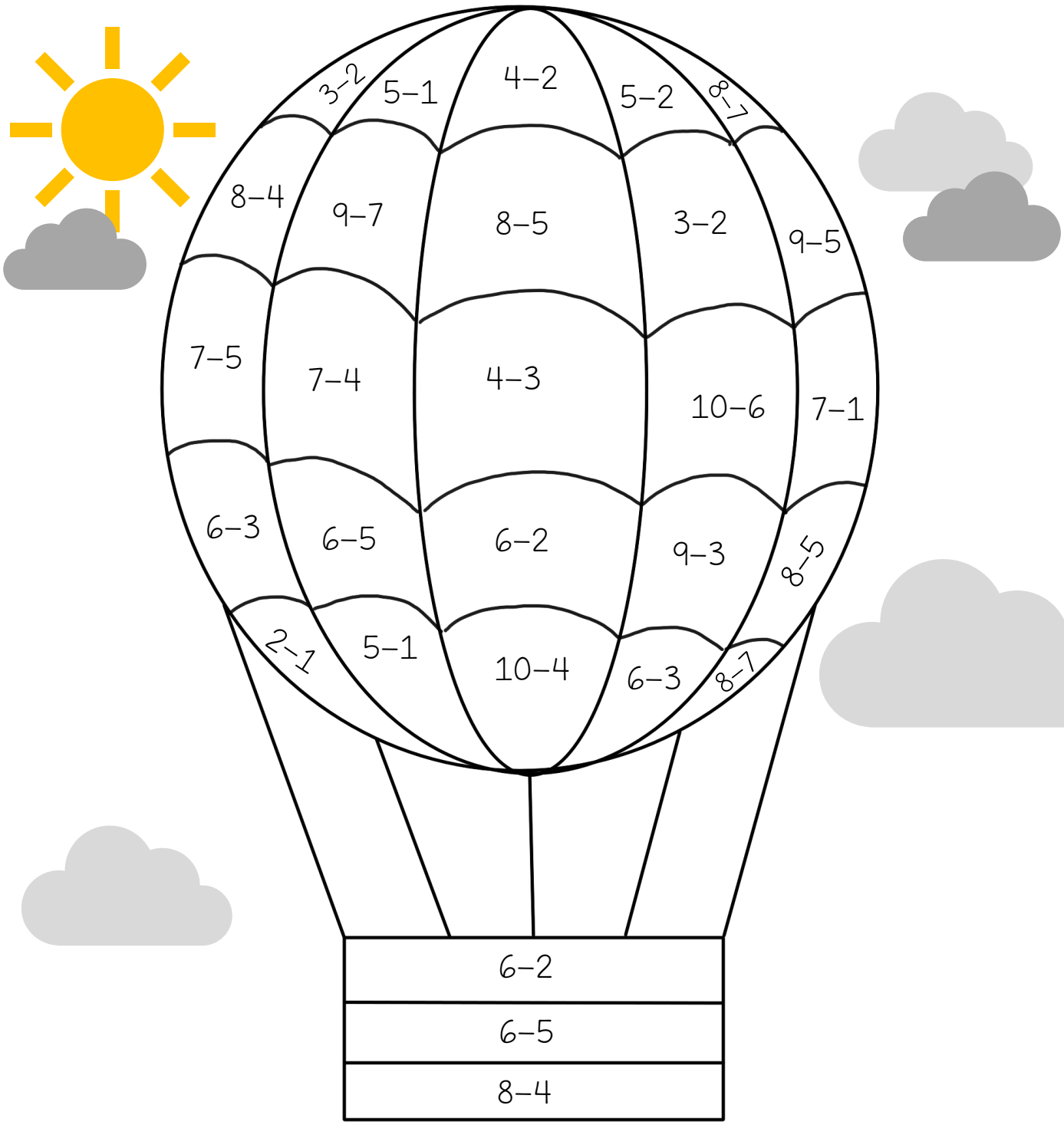

Farv den farve, der passer til resultatet.

1 = 🔴 3 = 🟢 5 = ⚫

2 = 🔵 4 = 🟠 6 = 🟣

© opgaveskyen.dk

Minus

Skriv det tal, der passer ind, så det passer med resultatet i hjertet.

4

10 – ◯ =

6 – ◯ =

8 – ◯ =

5 – ◯ =

2

5 – ◯ =

3 – ◯ =

7 – ◯ =

8 – ◯ =

6

10 – ◯ =

8 – ◯ =

9 – ◯ =

7 – ◯ =

© opgaveskyen.dk

Minus

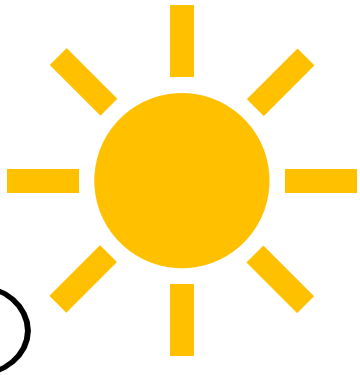

Farv skyerne, hvor resultatet er rigtigt.

5−1 = 3

8−5 = 3

7−4 = 4

6−2 = 4

9−4 = 6

10−3 = 7

5−3 = 2

4−3 = 3

8−7 = 2

6−3 = 3

6−3 = 3

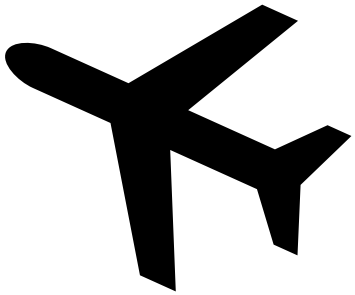

2−1 = 2

9−3 = 2

5−3 = 2

© opgaveskyen.dk

Minus

Find vej gennem labyrinten. Du må kun gå på felter, hvor regnestykket giver 1..

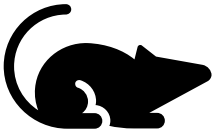

START HER

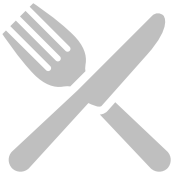

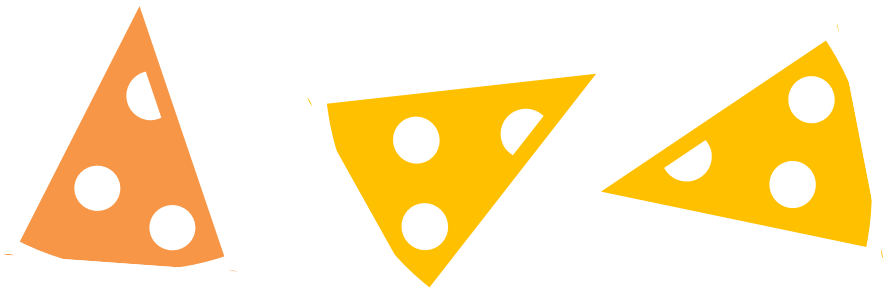

6–5	4–3	6–4	4–2	9–7	7–4
9–5	7–6	6–3	5–3	7–5	5–2
3–1	8–7	9–8	8–2	6–2	2–2
7–1	5–2	2–1	9–5	6–4	8–4
8–4	5–2	3–2	4–3	5–4	7–2
1–1	6–3	3–1	8–6	7–6	6–1
7–4	4–2	4–1	9–4	4–3	2–1
3–3	8–2	6–3	5–1	7–1	6–5

© opgaveskyen.dk

Minus

Løs regnestykkerne

4 − 1 = ◯

6 − 2 = ◯

5 − 2 = ◯

8 − 3 = ◯

5 − 4 = ◯

9 − 2 = ◯

7 − 4 = ◯

9 − 5 = ◯

8 − 5 = ◯

5 − 2 = ◯

10 − 5 = ◯

10 − 1 = ◯

Farv så mange, som regnestykket giver.

10 − 6 =

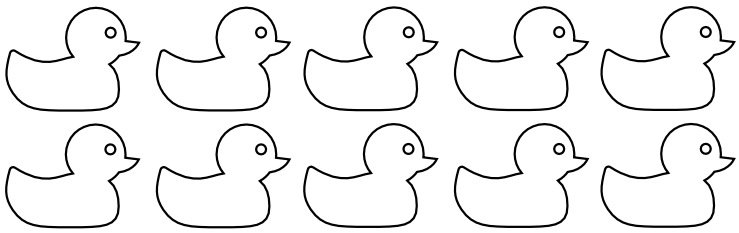

10 − 3 =

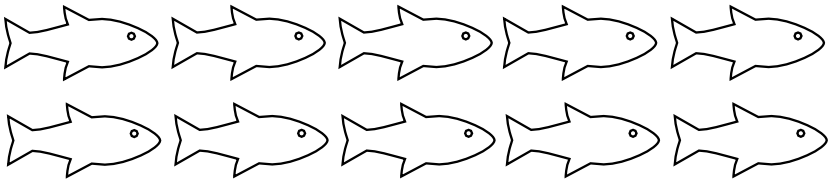

© opgaveskyen.dk

Figurer

Skriv figurens navn i kassen under den

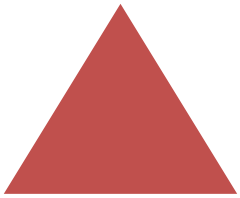

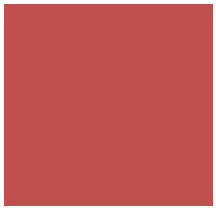

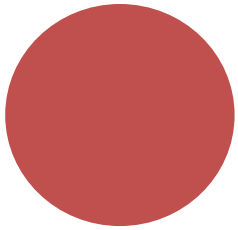

Find figuren i rækken. Sæt ring om dem

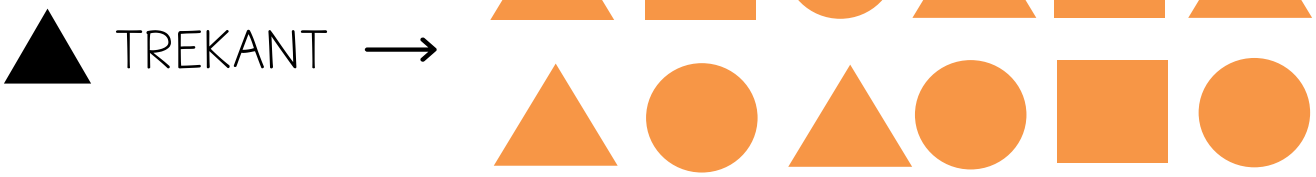

TREKANT →

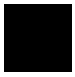

FIRKANT →

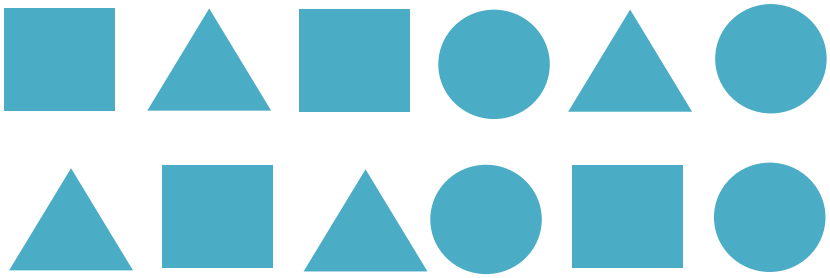

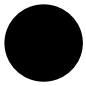

CIRKEL →

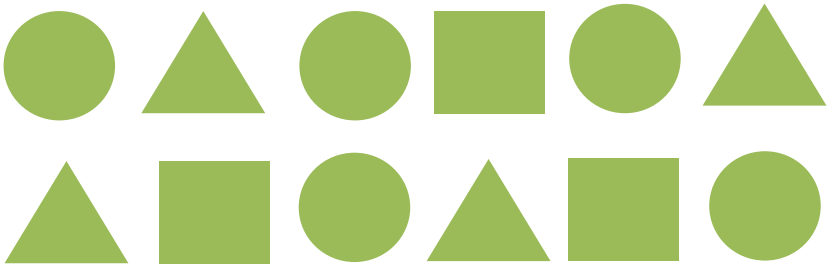

© opgaveskyen.dk

Figurer

Find og tæl figurerne

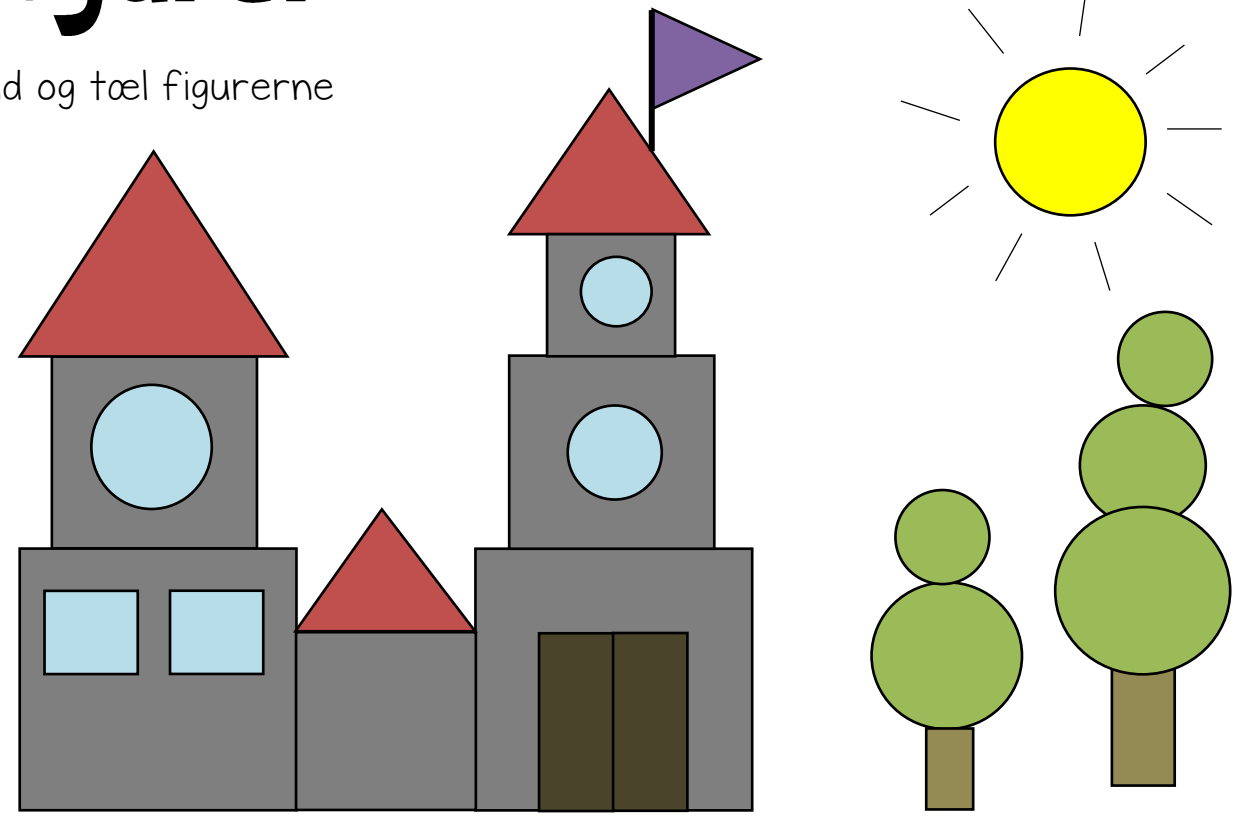

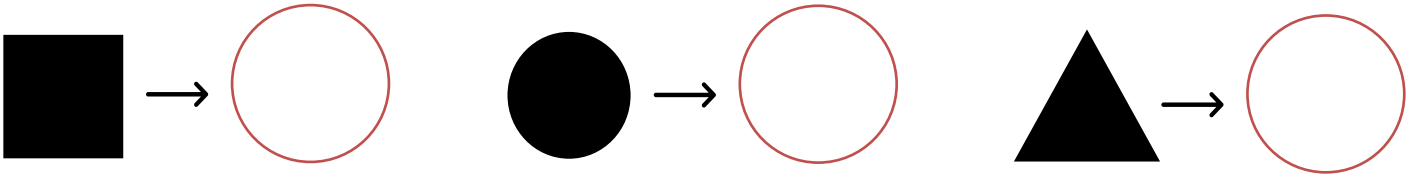

Tegn selv noget, hvor du kun bruger trekanter, firkanter og cirkler

© opgaveskyen.dk

Figurer

Hvor mange kanter har figuren? Sæt en streg til det rigtige tal

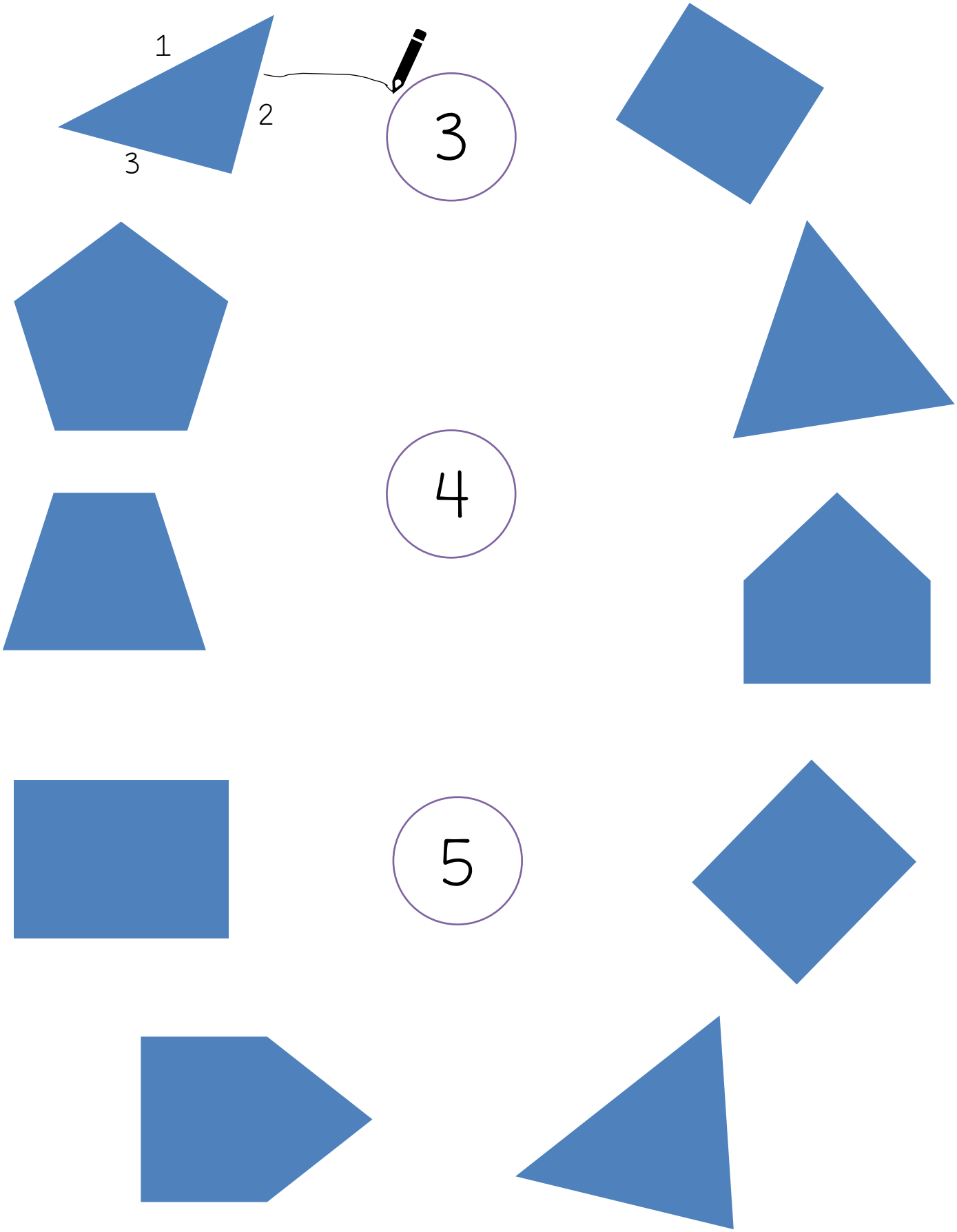

© opgaveskyen.dk

Figurer

Hvilken figur ligner tingene? Sæt en streg.

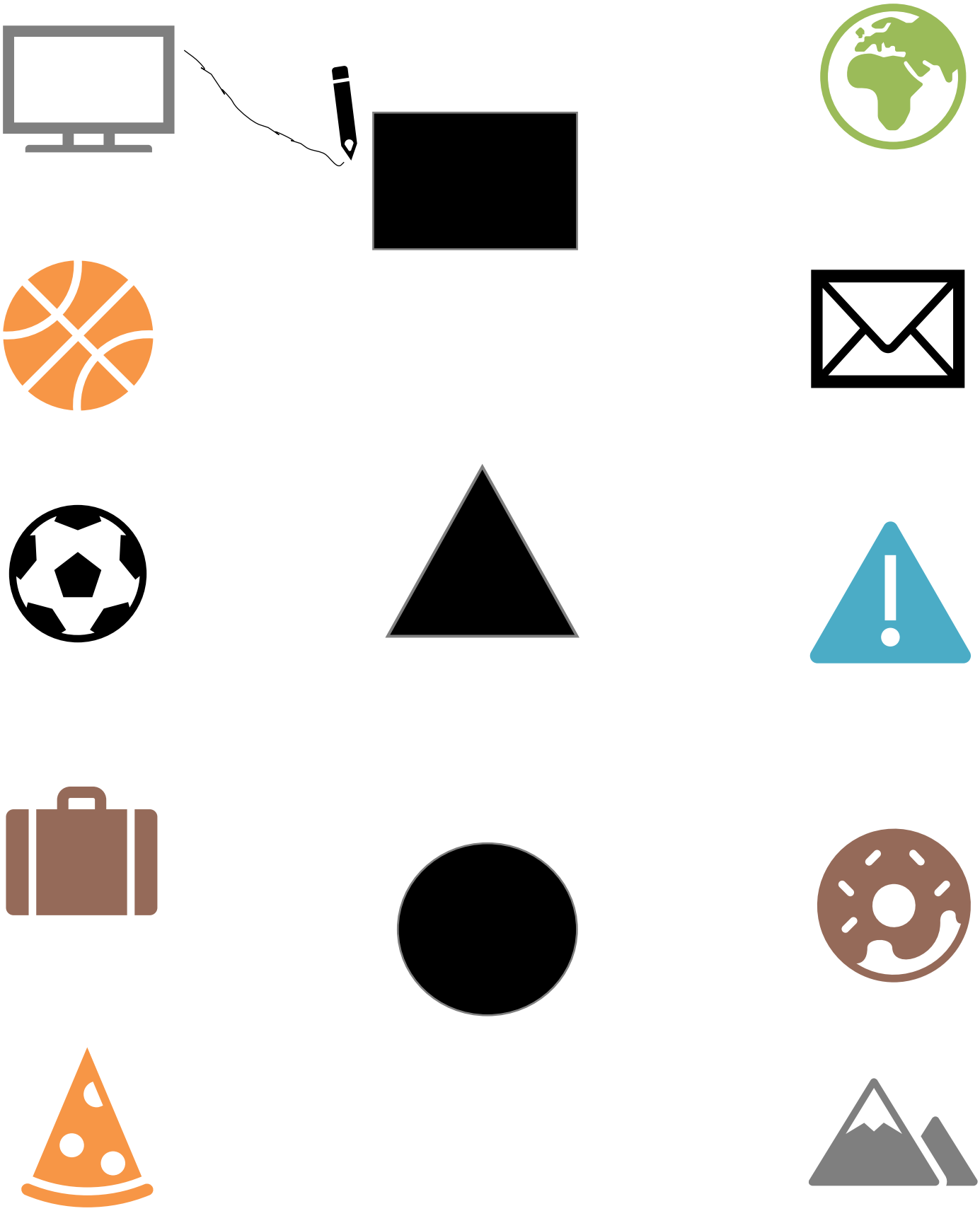

© opgaveskyen.dk

Figurer

Tæl figurerne

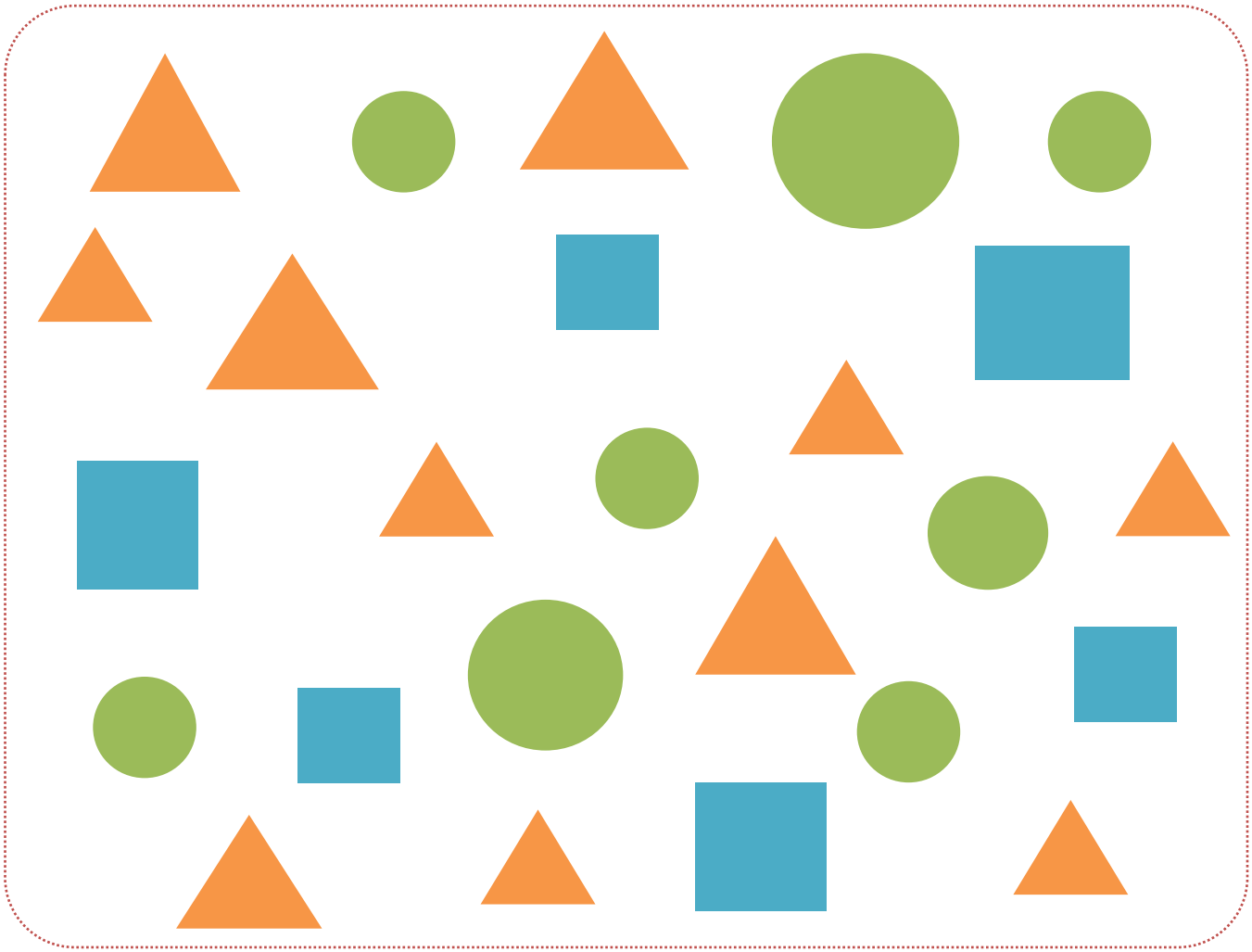

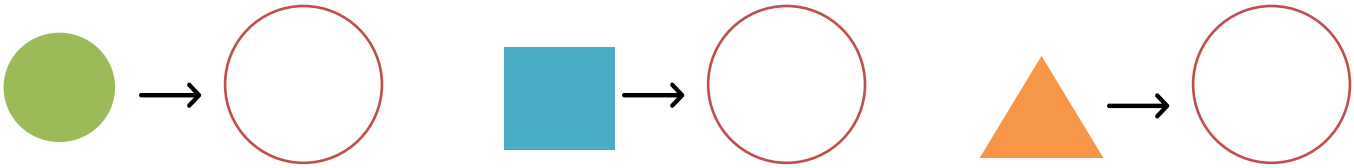

Sæt ring om den figur, der passer til sætningen

Der var FLEST: 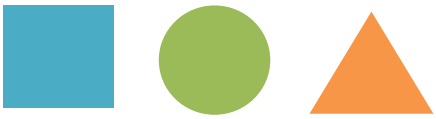

Der var FÆRREST: 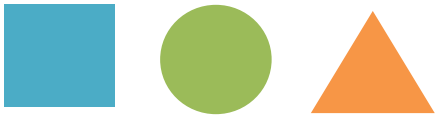

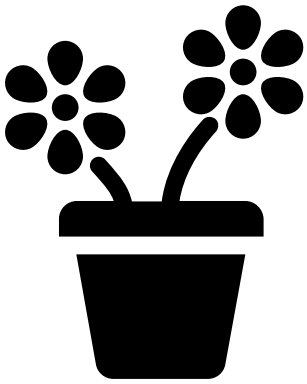

© opgaveskyen.dk

Mønster

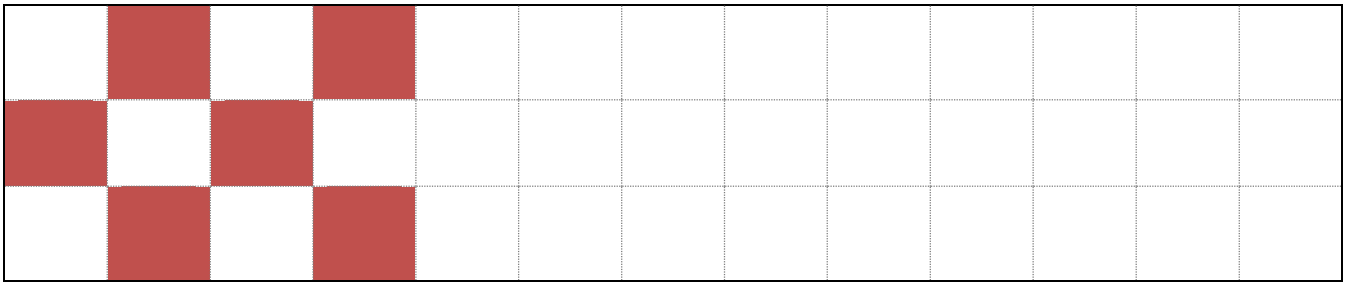

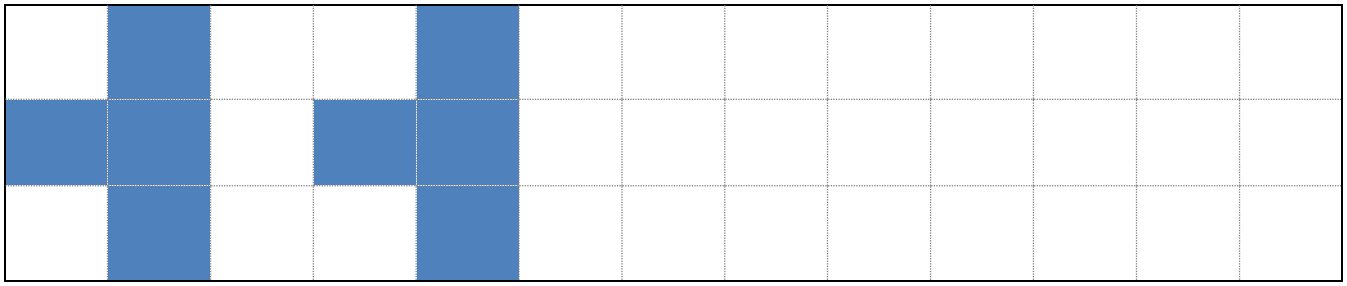

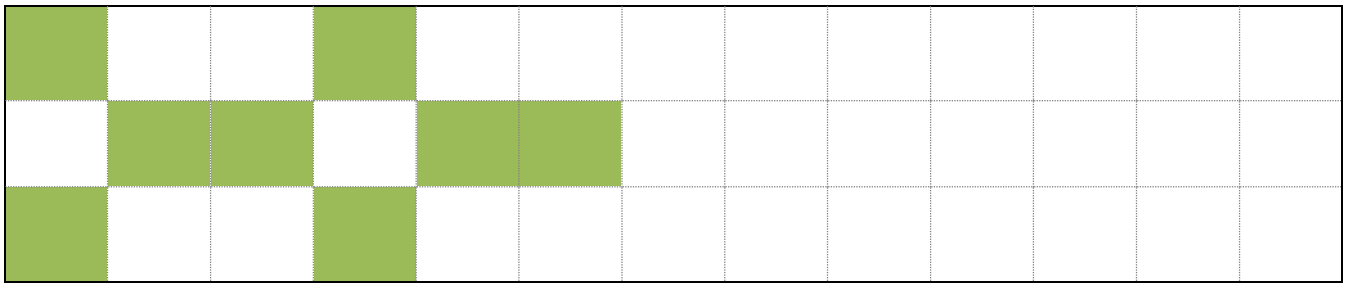

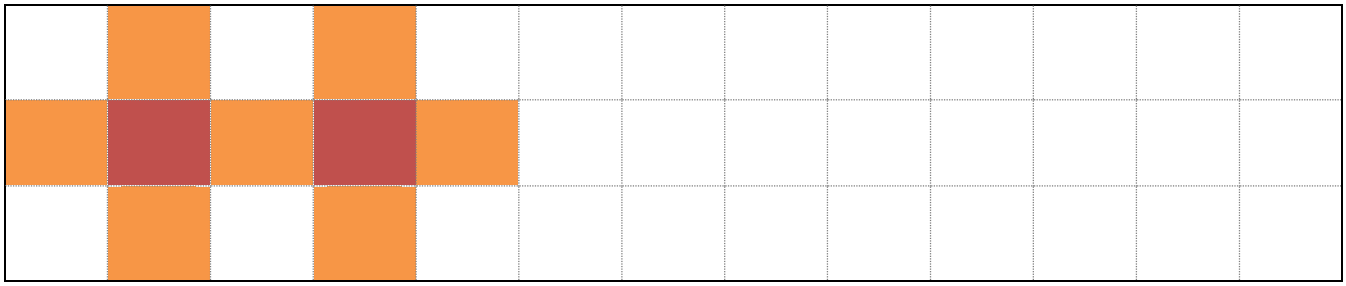

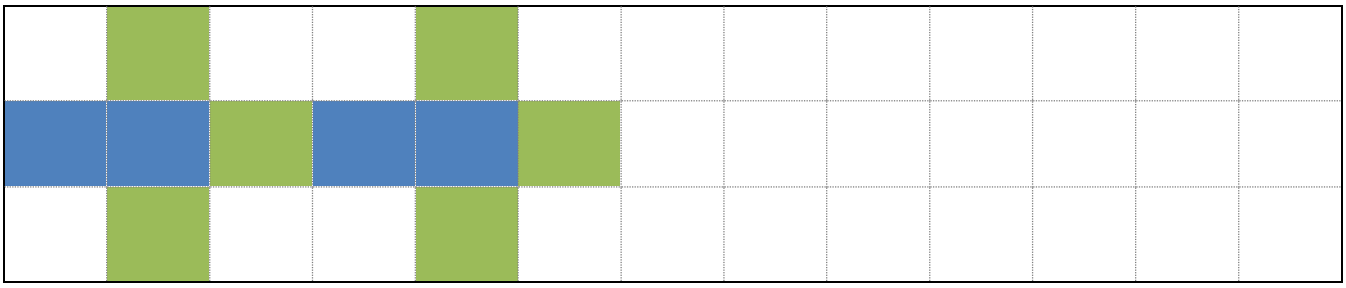

Fortsæt mønsteret

© opgaveskyen.dk

Mønster

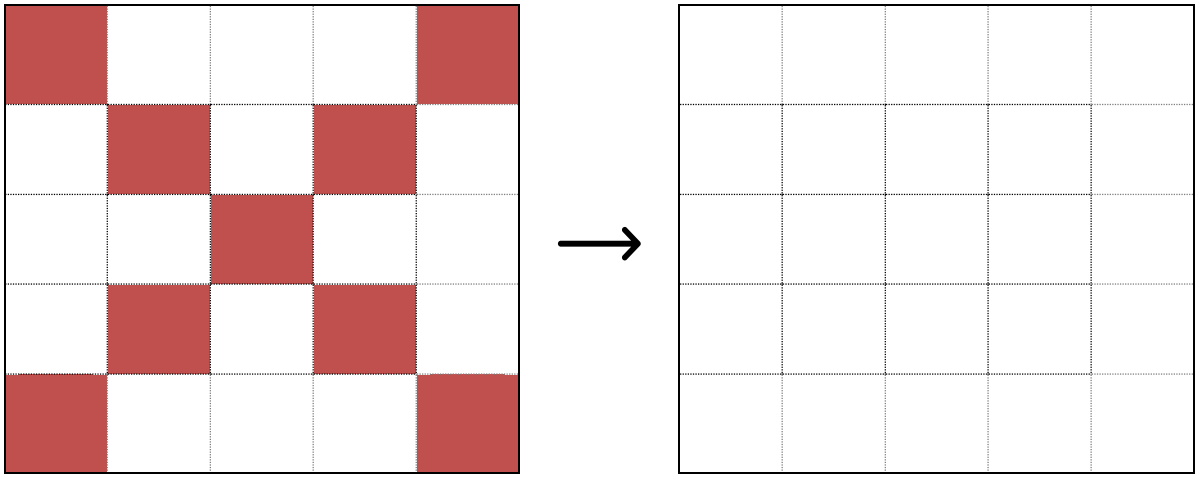

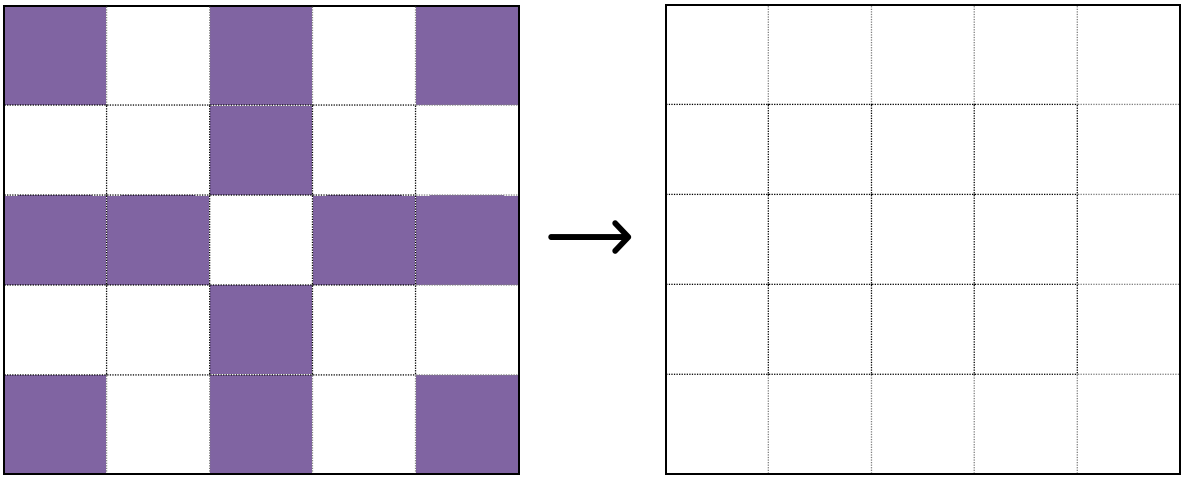

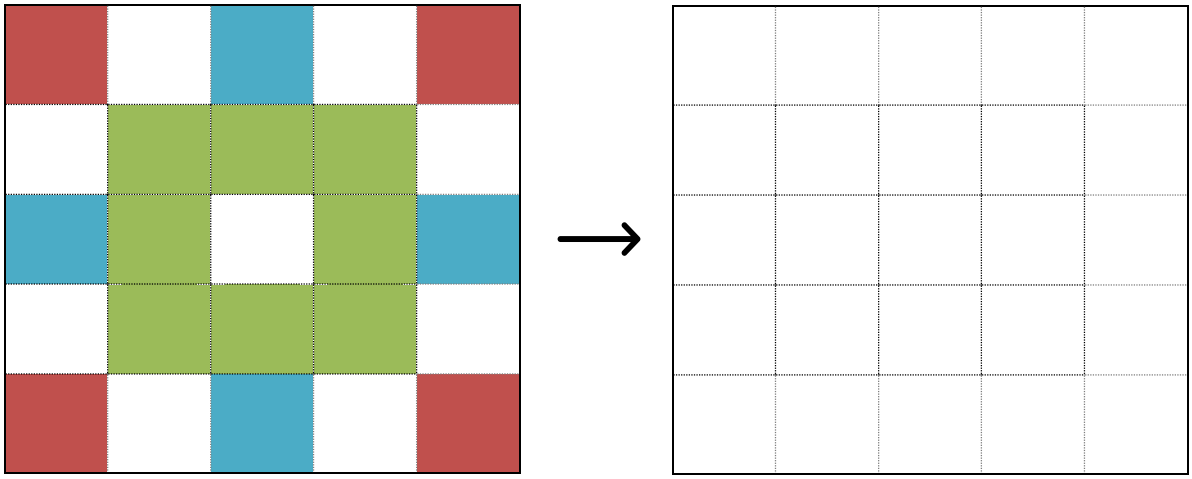

Kopier mønsteret

© opgaveskyen.dk

Spejling

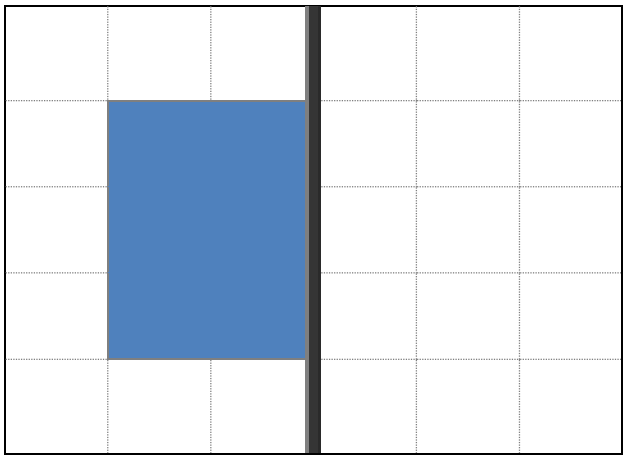

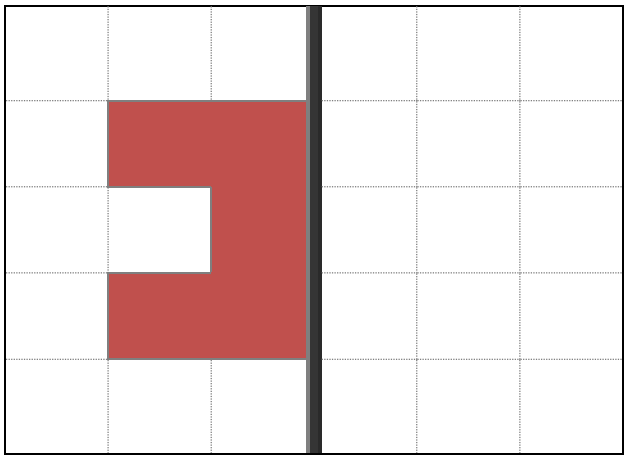

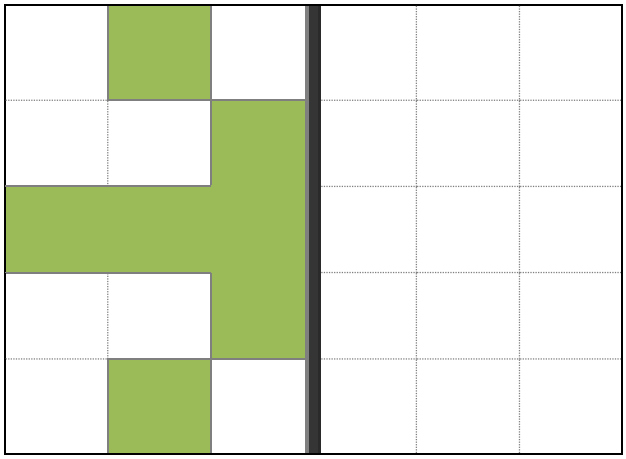

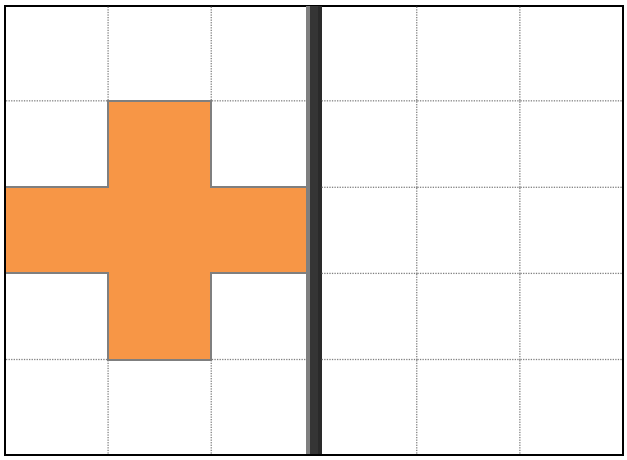

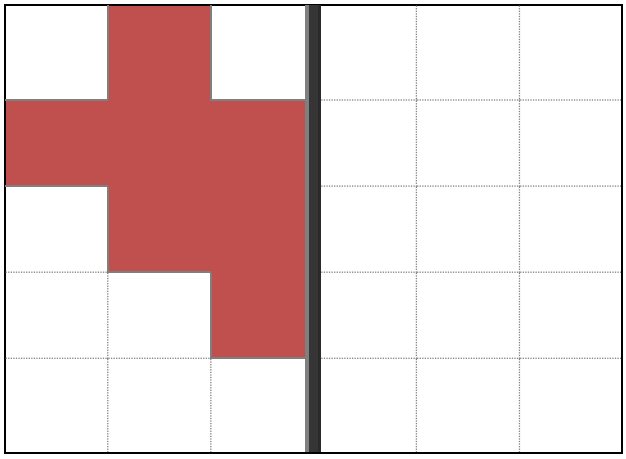

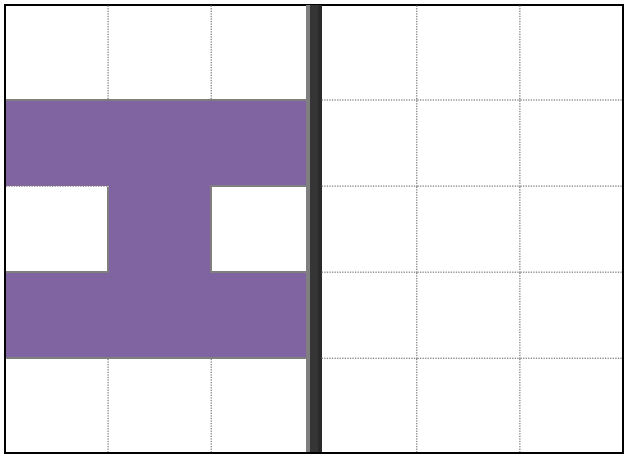

Spejl figuren

© opgaveskyen.dk

Spejling

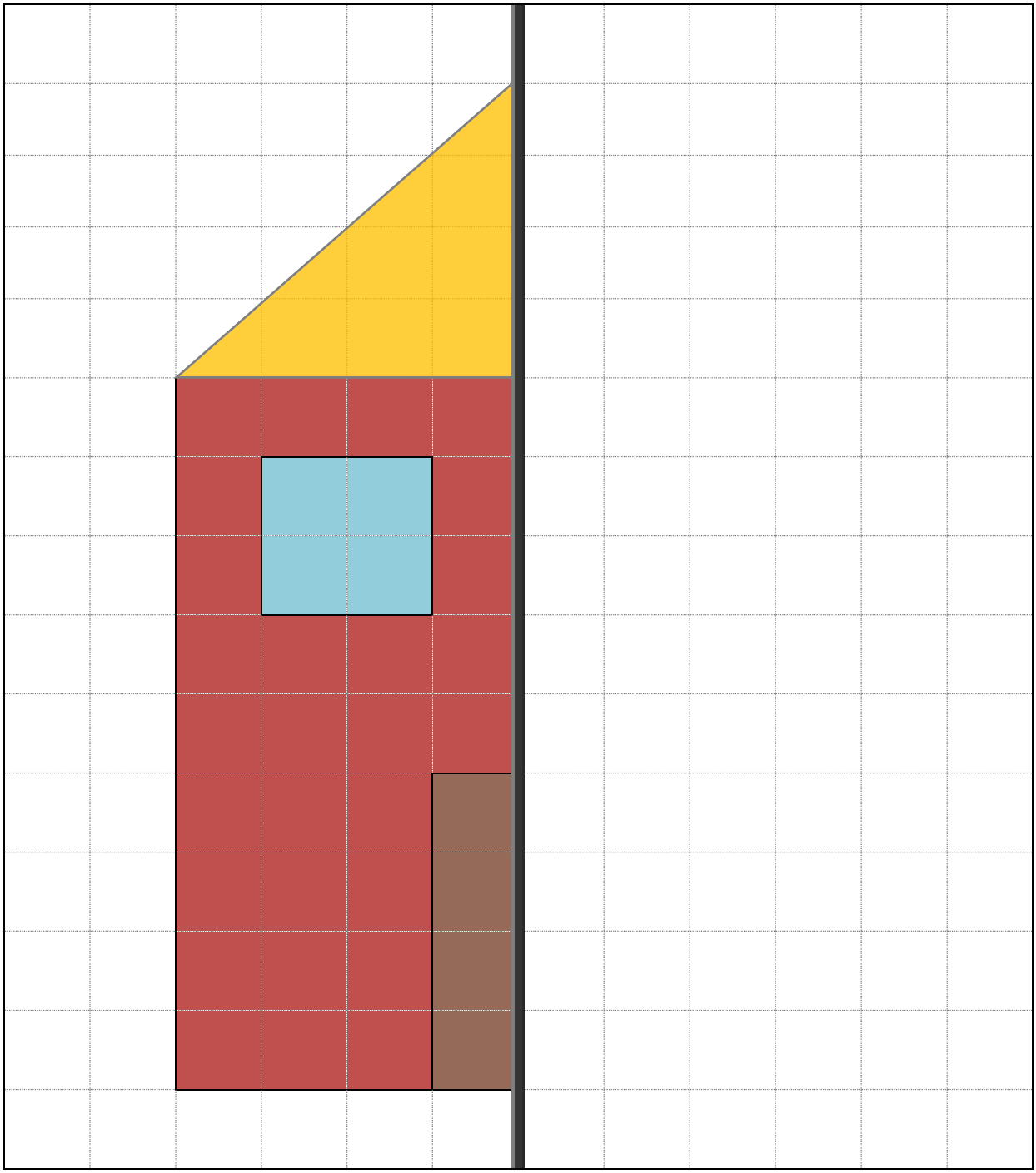

Spejl figuren

© opgaveskyen.dk

Mønster

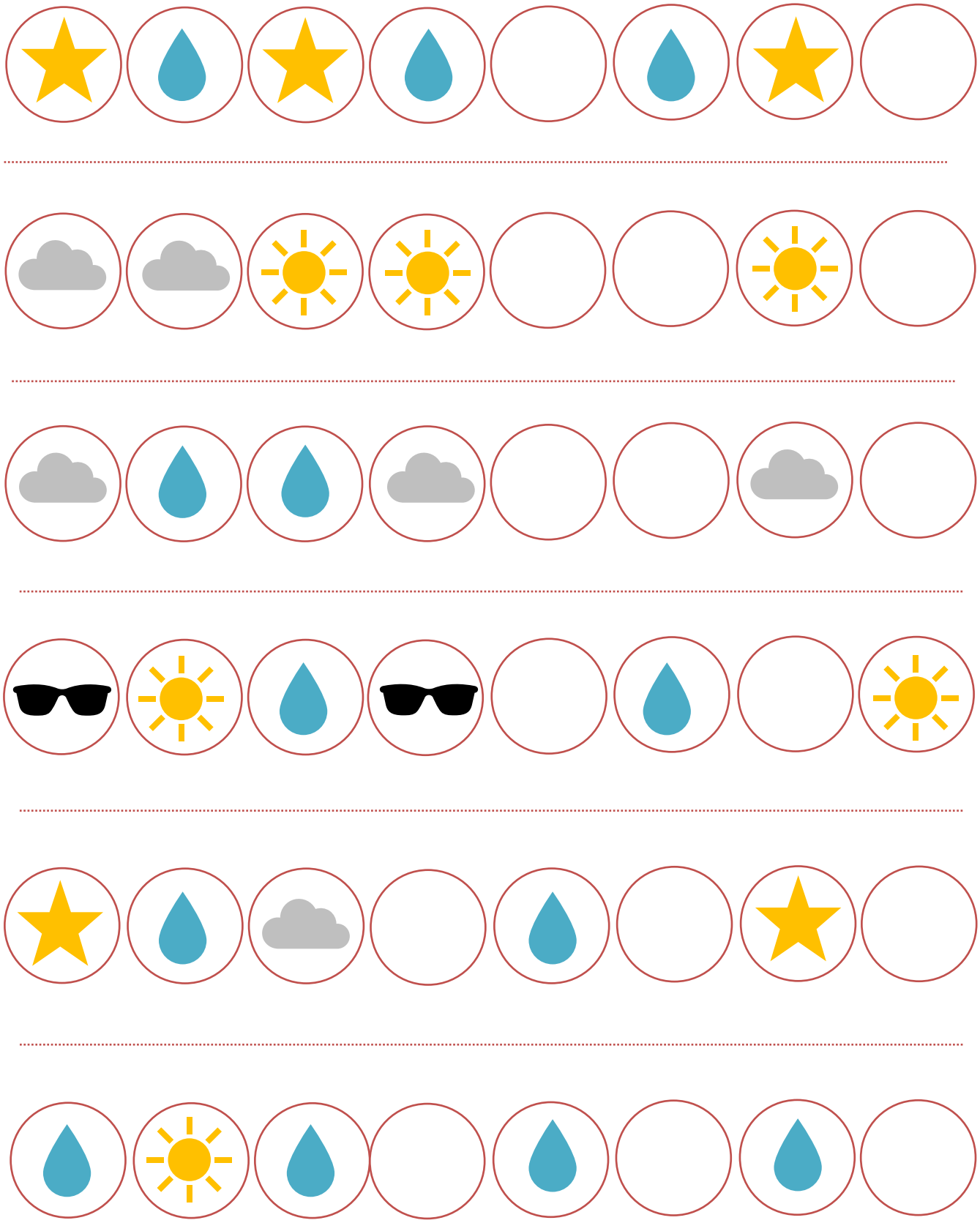

Tegn de figurer, der mangler, så det passer med mønsteret.

© opgaveskyen.dk

Spejling

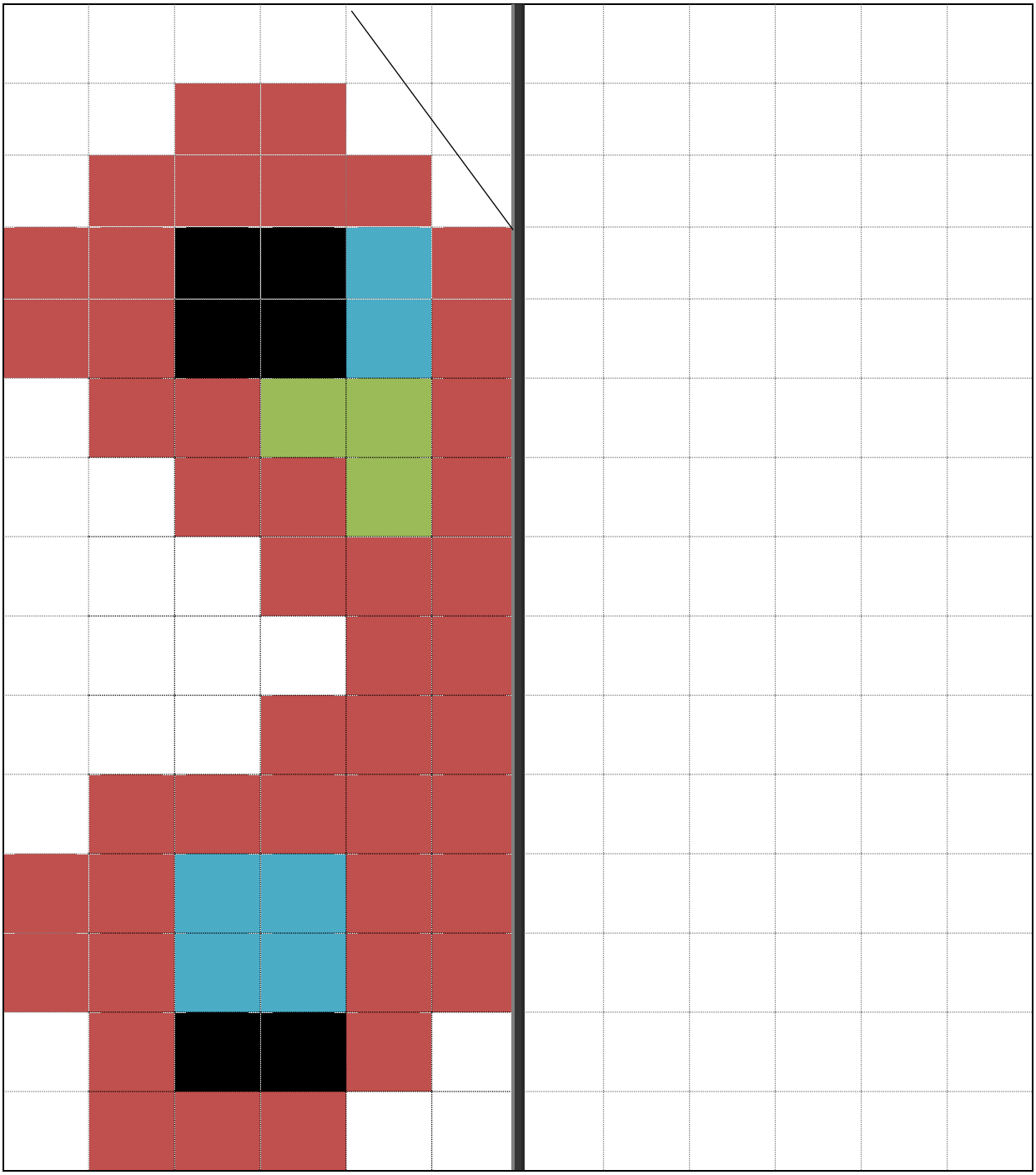

Spejl figuren

© opgaveskyen.dk

Tælle

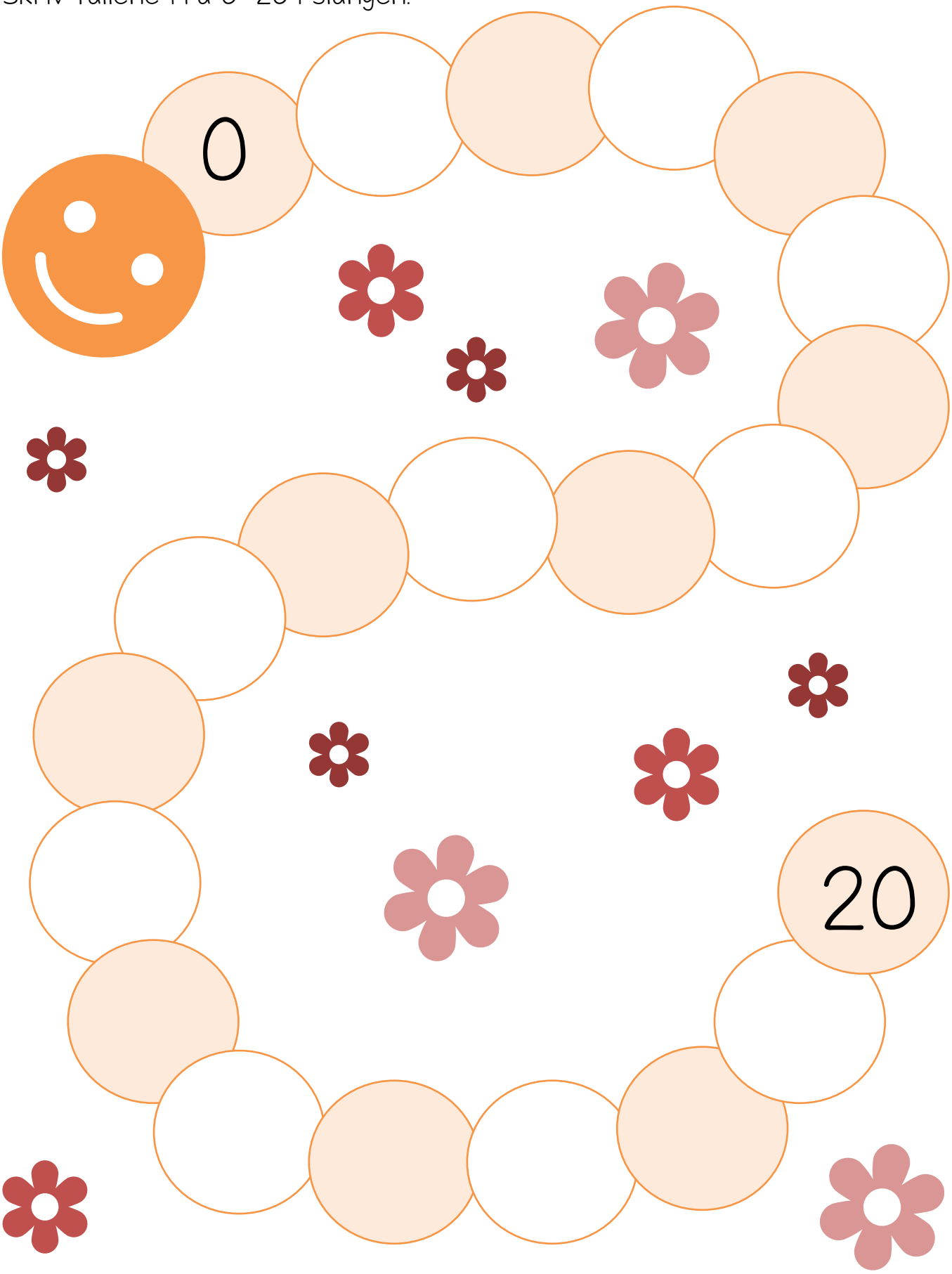

Skriv tallene fra 0–20 i slangen.

© opgaveskyen.dk

Tælle

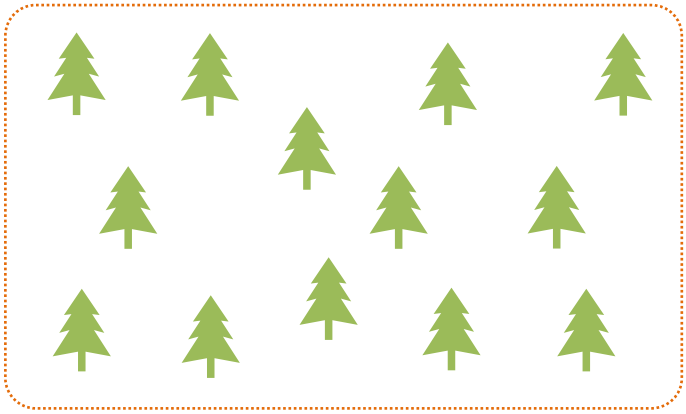

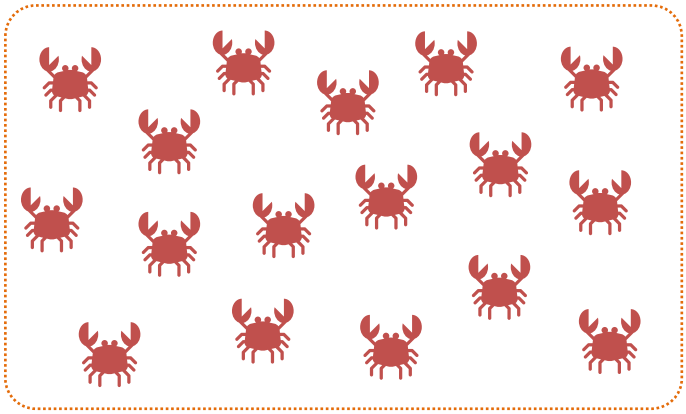

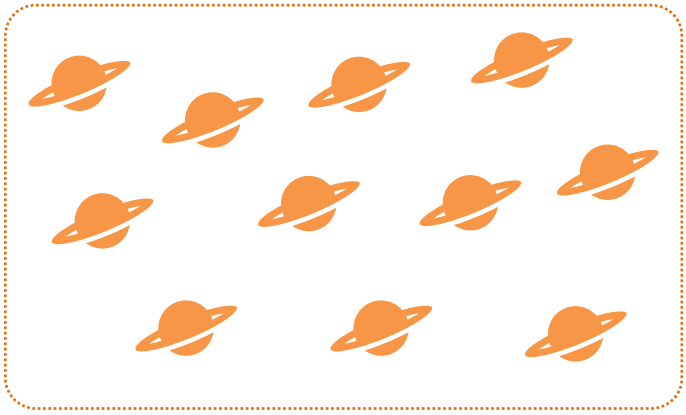

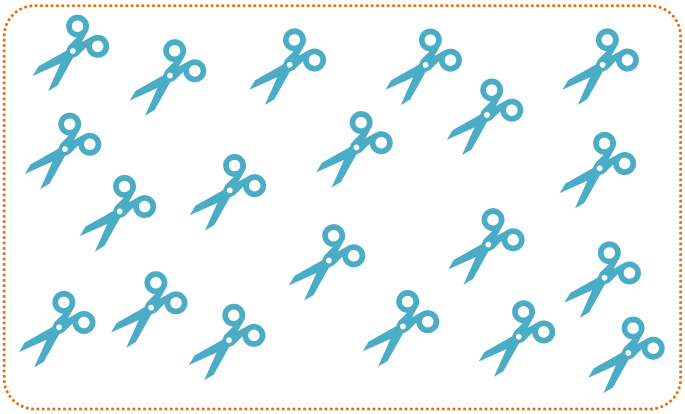

Tæl og sæt en streg til det rigtige tal

20

13

17

11

© opgaveskyen.dk

Tælle

Skriv de tal, der mangler i talrækken.

7 11 13

11 14 17

9 10 13

14 16 18 20

8 11 14

© opgaveskyen.dk

Tælle

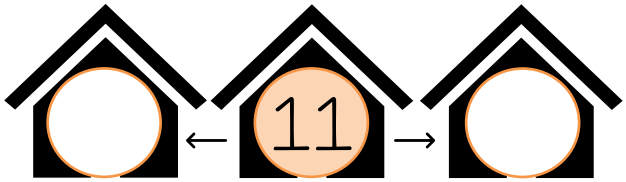

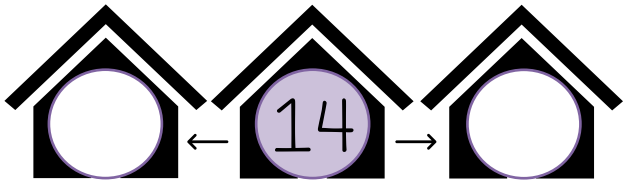

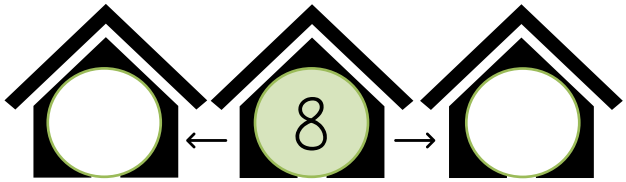

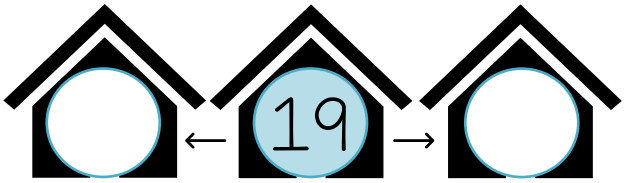

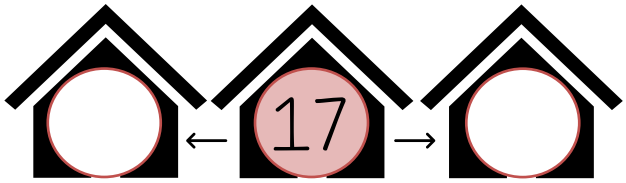

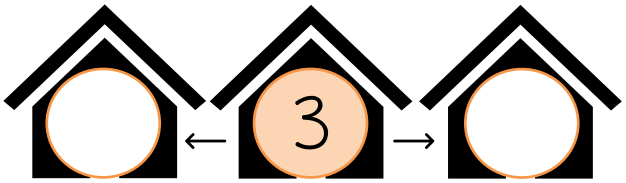

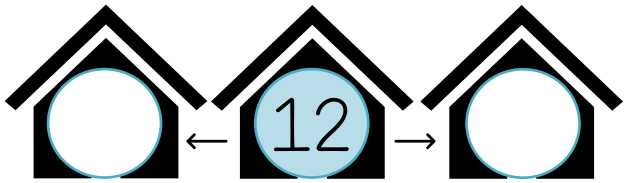

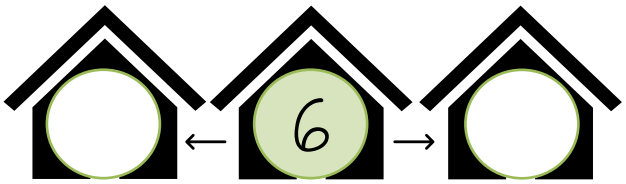

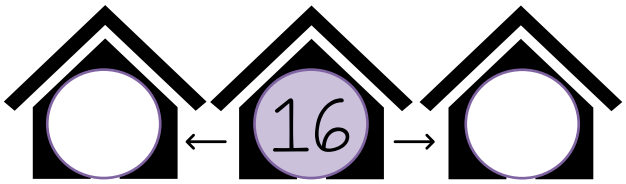

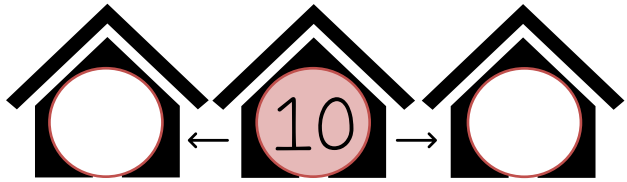

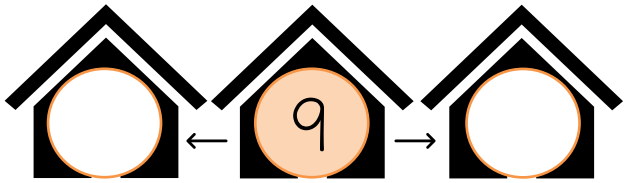

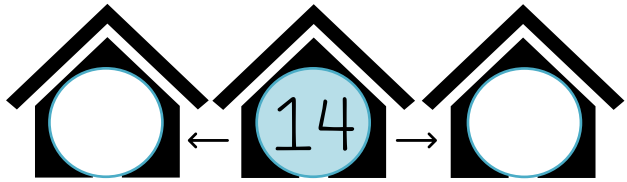

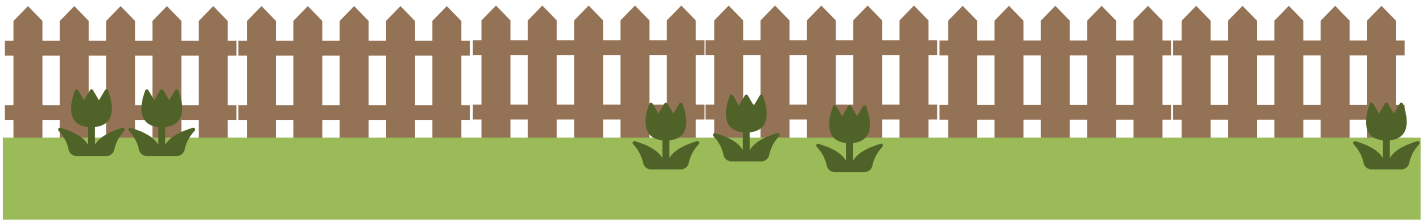

Skriv tallet, der kommer før og efter

© opgaveskyen.dk

Størst og mindst

Farv det STØRSTE tal RØDT

Farv det mindste tal GRØNT

12 8 13

14 18 19

6 8 12

11 12 15

3 9 8

17 14 19

9 7 15

15 5 6

© opgaveskyen.dk

Tælle

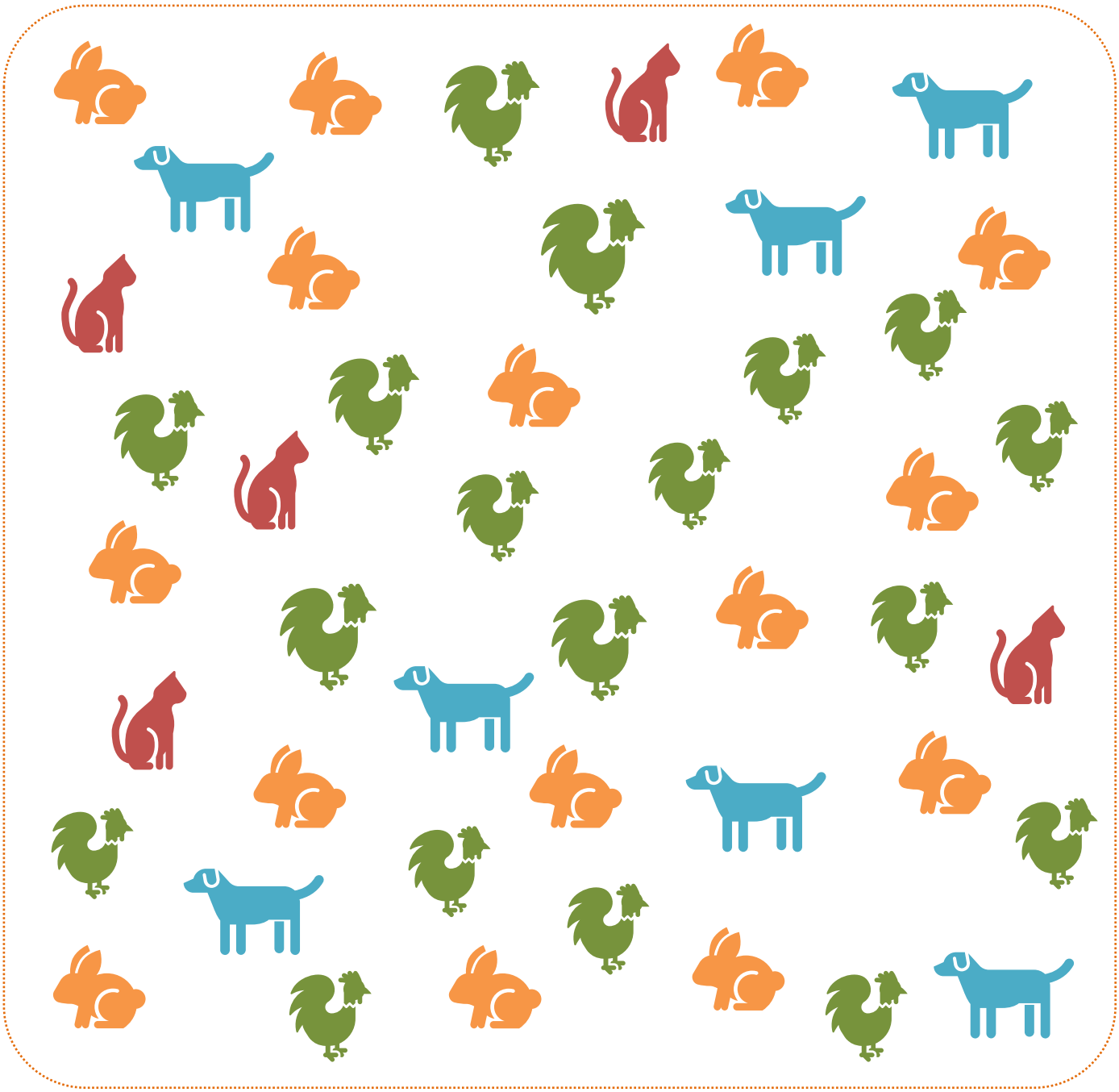

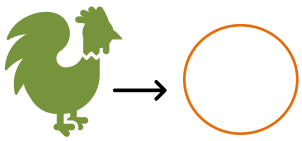

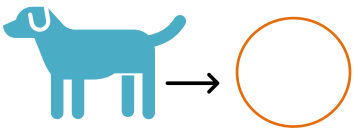

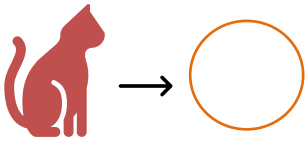

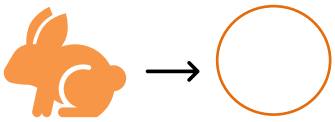

Tæl figurerne og skriv, hvor mange der er

© opgaveskyen.dk

Tælle

Hvor mange kasser er farvet? Skriv det i cirklen

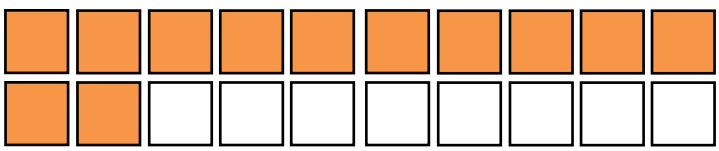

=

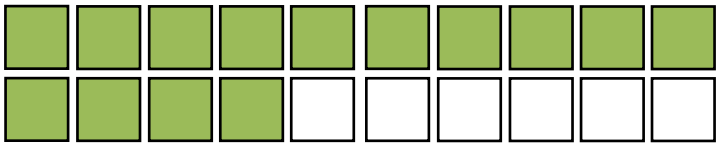

=

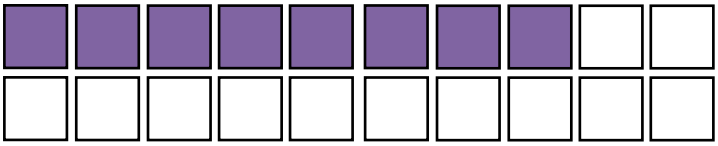

=

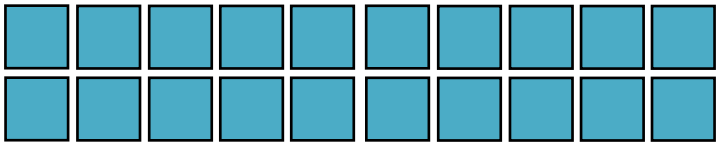

=

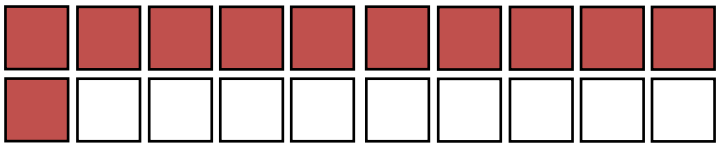

=

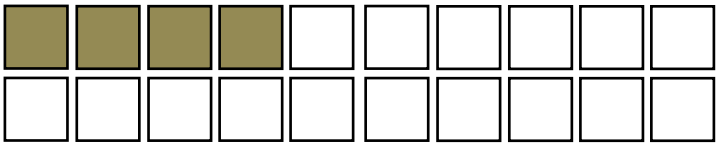

=

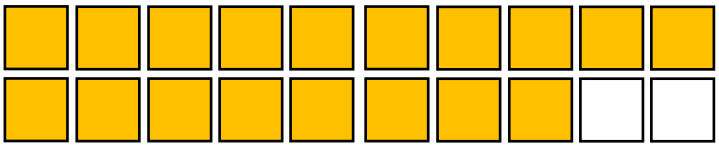

=

© opgaveskyen.dk

Tælle

Farv kasserne

10 =

15 =

19 =

8 =

11 =

13 =

5 =

© opgaveskyen.dk

Tælle

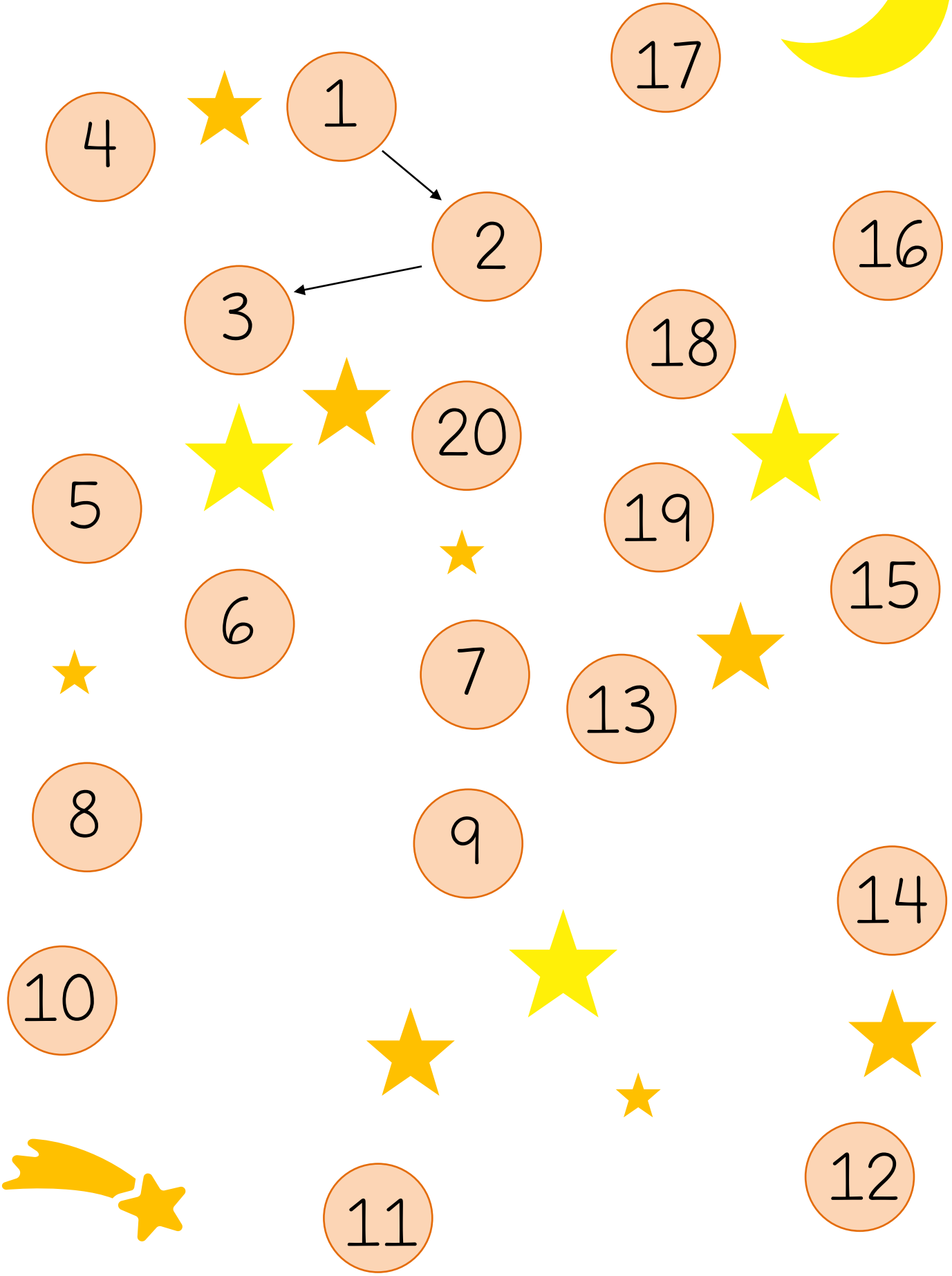

Forbind tallene i den rigtige rækkefølge fra 1 til 20.

© opgaveskyen.dk

Tal-linje

Tæl figurerne og sæt en streg til tal-linjen

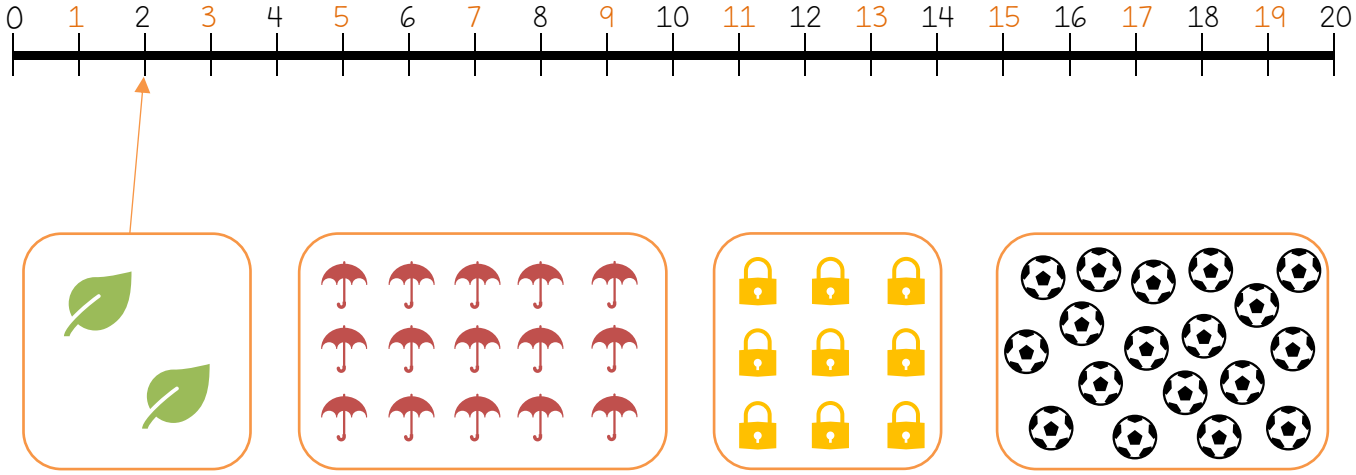

Sæt en streg fra tal til tal-linjen.

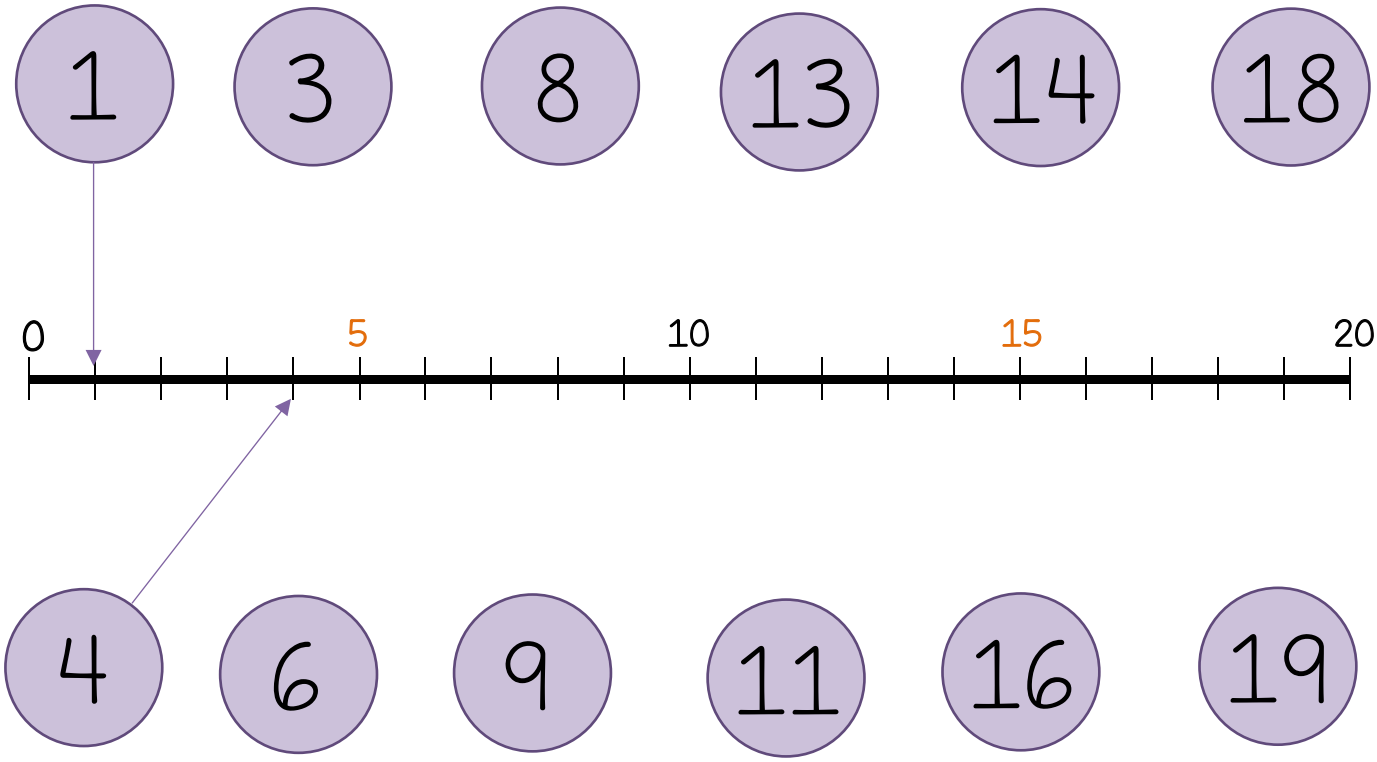

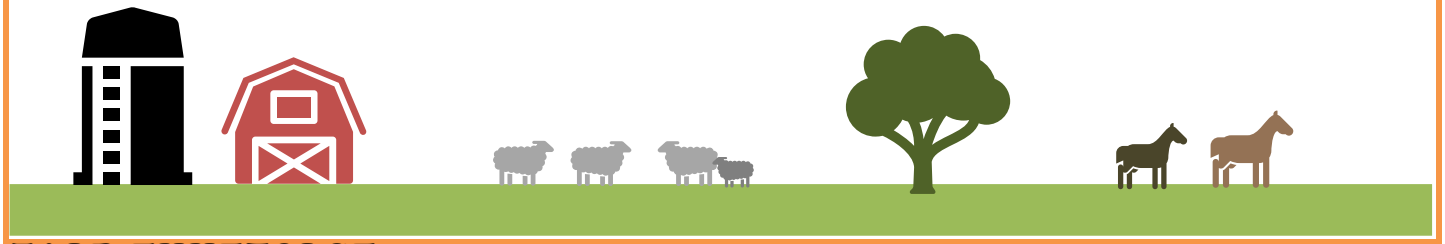

© opgaveskyen.dk

Størst og mindst

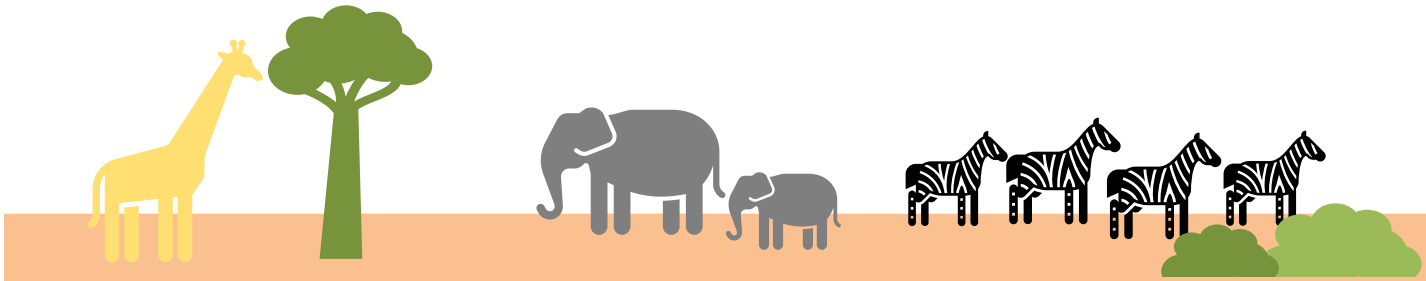

Sæt tallene i rigtig rækkefølge. Mindste tal først.

3 13 7 2 10

19 3 17 8 11

5 11 9 12 10

17 14 8 2 20

1 12 6 9 19

4 15 11 7 12

16 13 8 5 17

5 14 4 2 16

© opgaveskyen.dk

Tal-linje

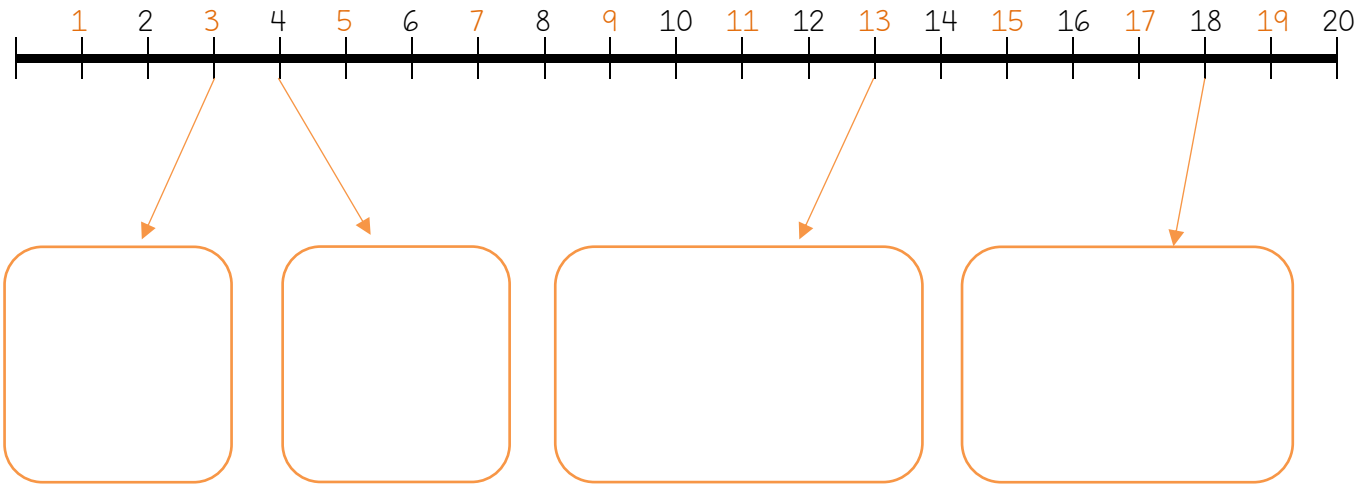

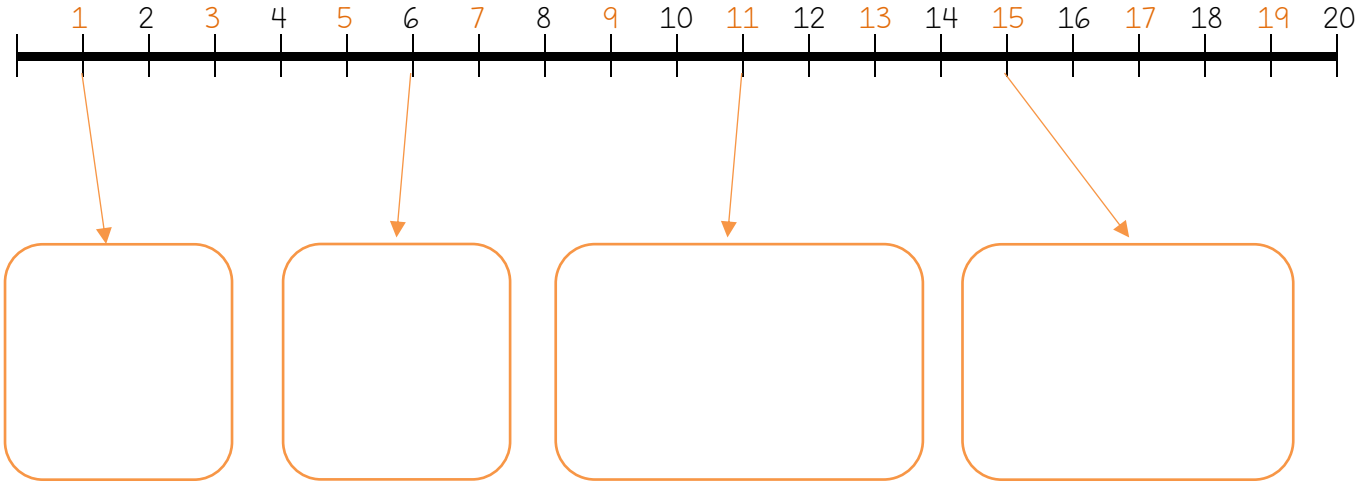

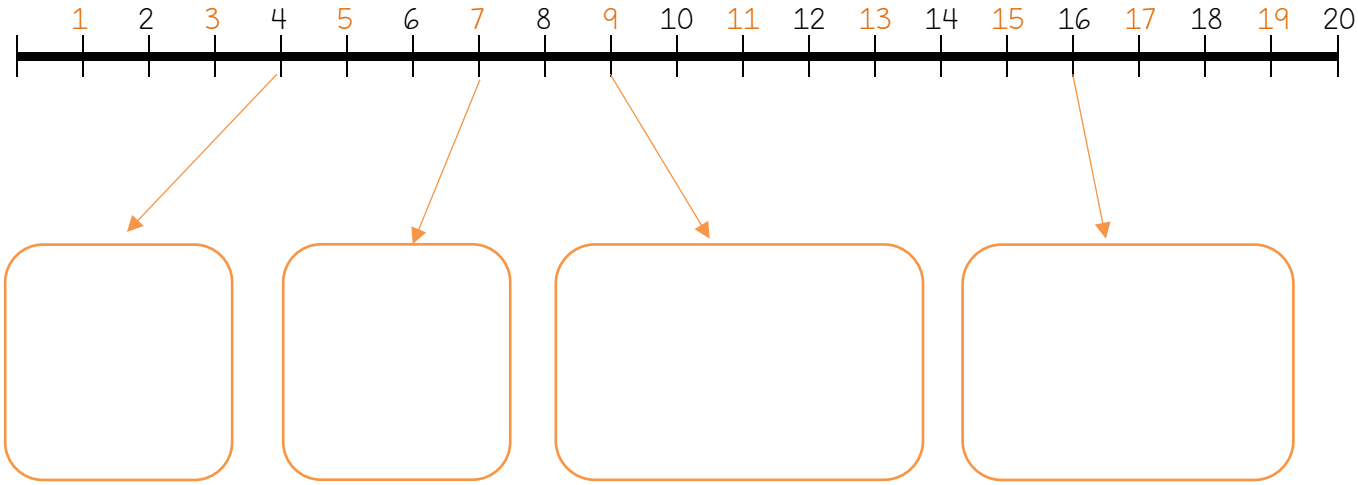

Tegn lige så mange prikker, som tal-linjen viser

© opgaveskyen.dk

Prik til prik

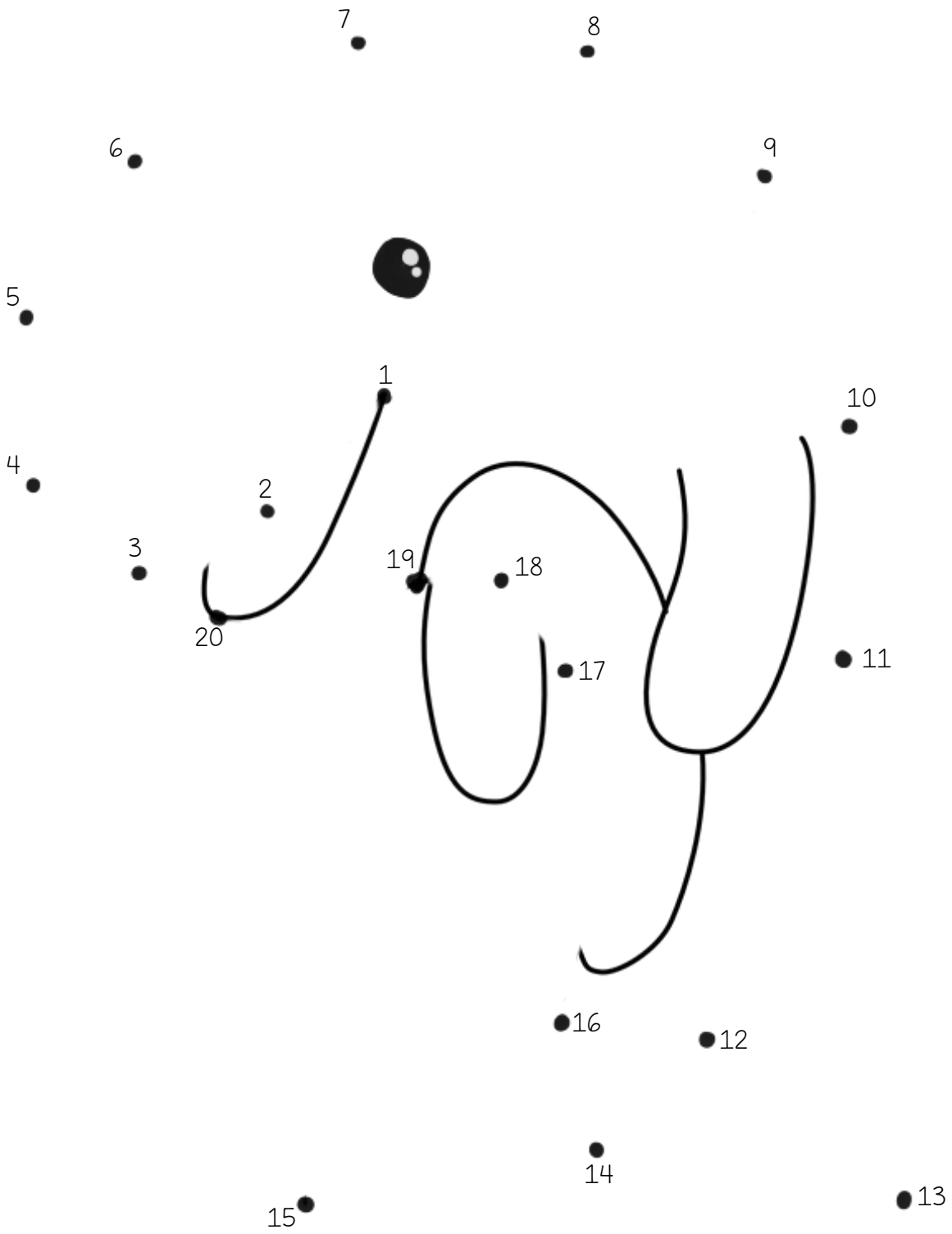

Sæt en streg fra prik til prik i rækkefølgen fra 1–20.

© opgaveskyen.dk

Større eller mindre end

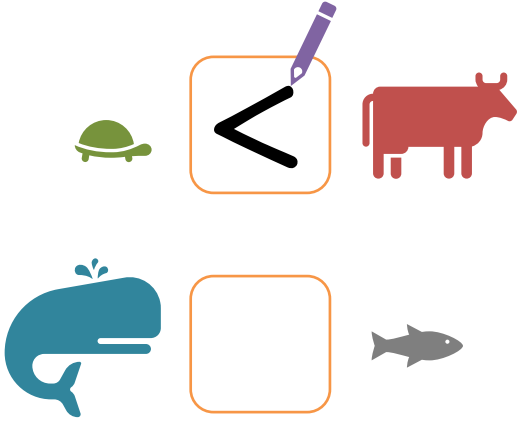

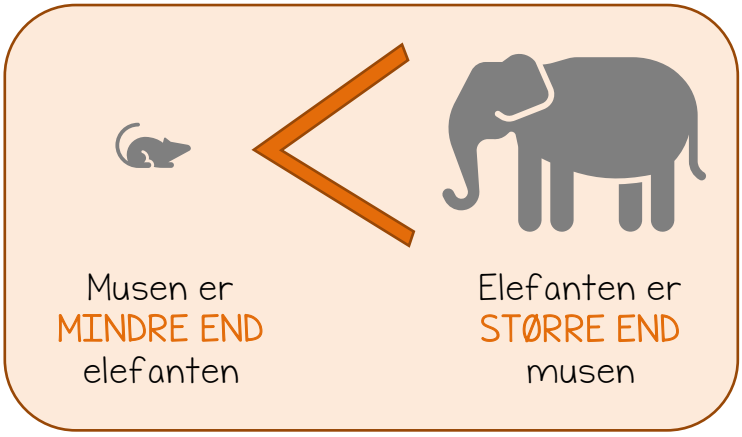

Sæt < eller > i de orange kasser.

1		4
7		5
4		9
2		6
8		3
1		7

9		6
2		1
8		4
5		9
3		4
8		2

© opgaveskyen.dk

Større eller mindre end

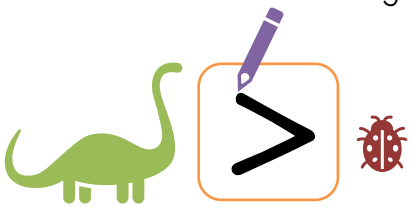

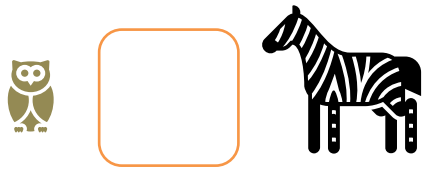

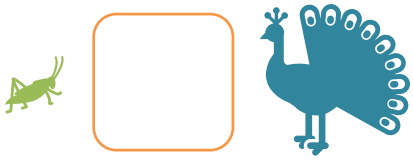

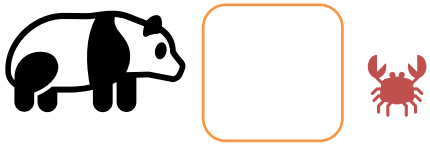

Sæt < eller > i de orange kasser.

12		14
8		15
11		12
12		9
17		19
10		20

13		19
12		14
8		11
5		6
13		12
9		10

© opgaveskyen.dk

Tæl firkanterne

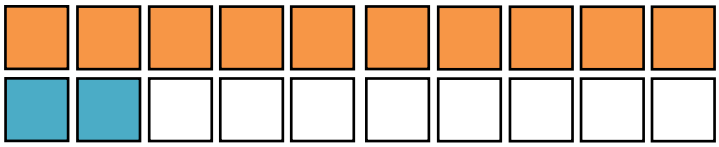

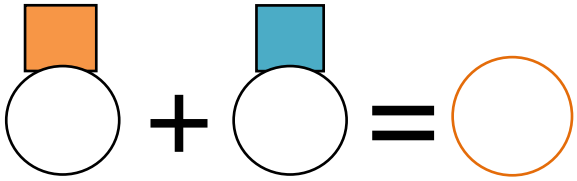

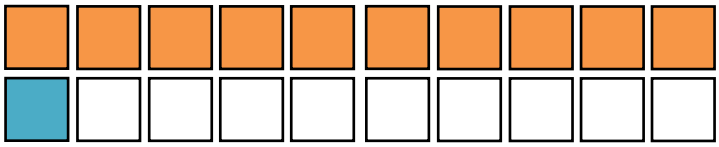

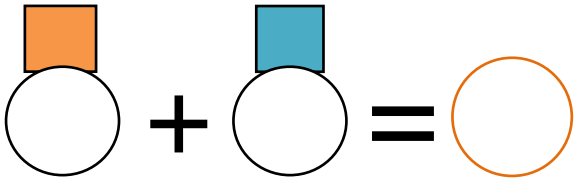

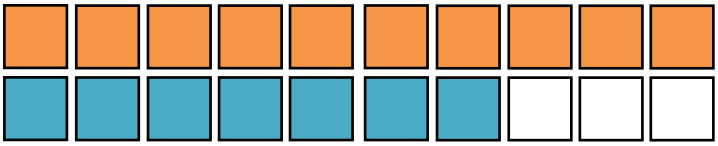

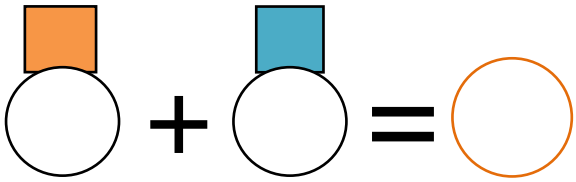

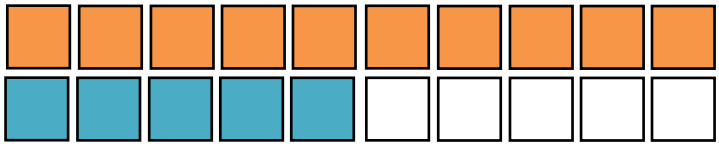

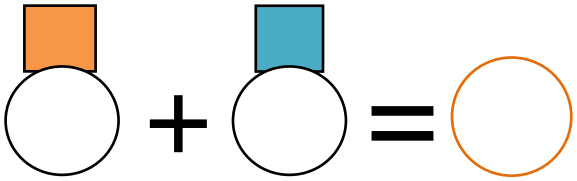

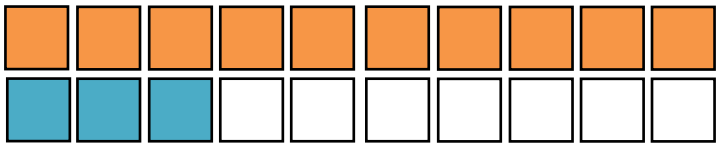

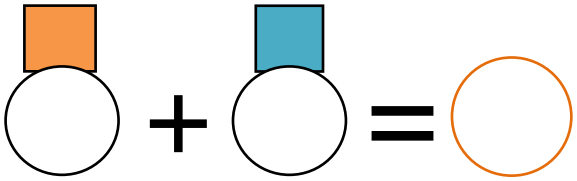

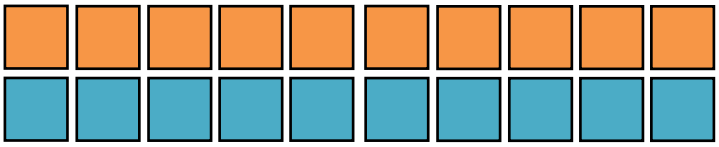

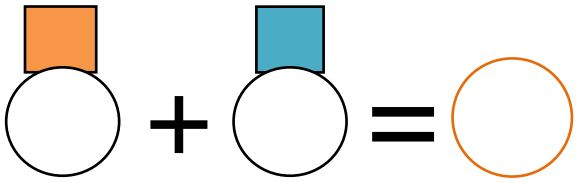

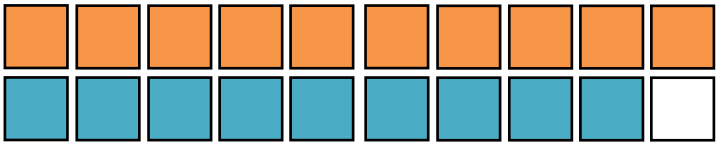

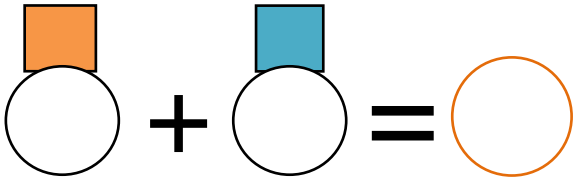

Tæl og løs regnestykket

© opgaveskyen.dk

Plus

Løs plusstykkerne

1 + 11 = ◯

8 + 7 = ◯

9 + 10 = ◯

16 + 3 = ◯

5 + 12 = ◯

6 + 13 = ◯

16 + 2 = ◯

7 + 13 = ◯

1 + 13 = ◯

2 + 11 = ◯

7 + 3 = ◯

11 + 5 = ◯

7 + 6 = ◯

4 + 14 = ◯

5 + 6 = ◯

4 + 7 = ◯

1 + 19 = ◯

8 + 6 = ◯

© opgaveskyen.dk

Dobbelt op

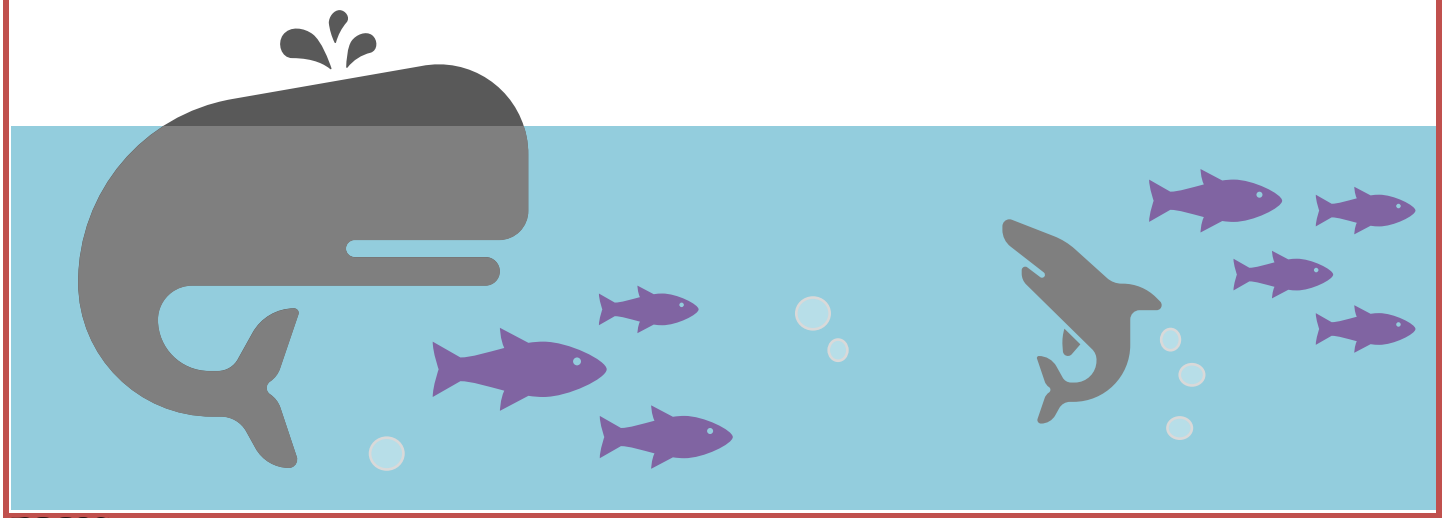

Løs plusstykkerne. Farv hvert resultat i talrækken under.

1 + 1 = ◯

2 + 2 = ◯

3 + 3 = ◯

4 + 4 = ◯

5 + 5 = ◯

6 + 6 = ◯

7 + 7 = ◯

8 + 8 = ◯

9 + 9 = ◯

10 + 10 = ◯

1	2	3	4	5	6	7	8	9	10
11	12	13	14	15	16	17	18	19	20

© opgaveskyen.dk

Plus

Lav regnestykker, der giver 10

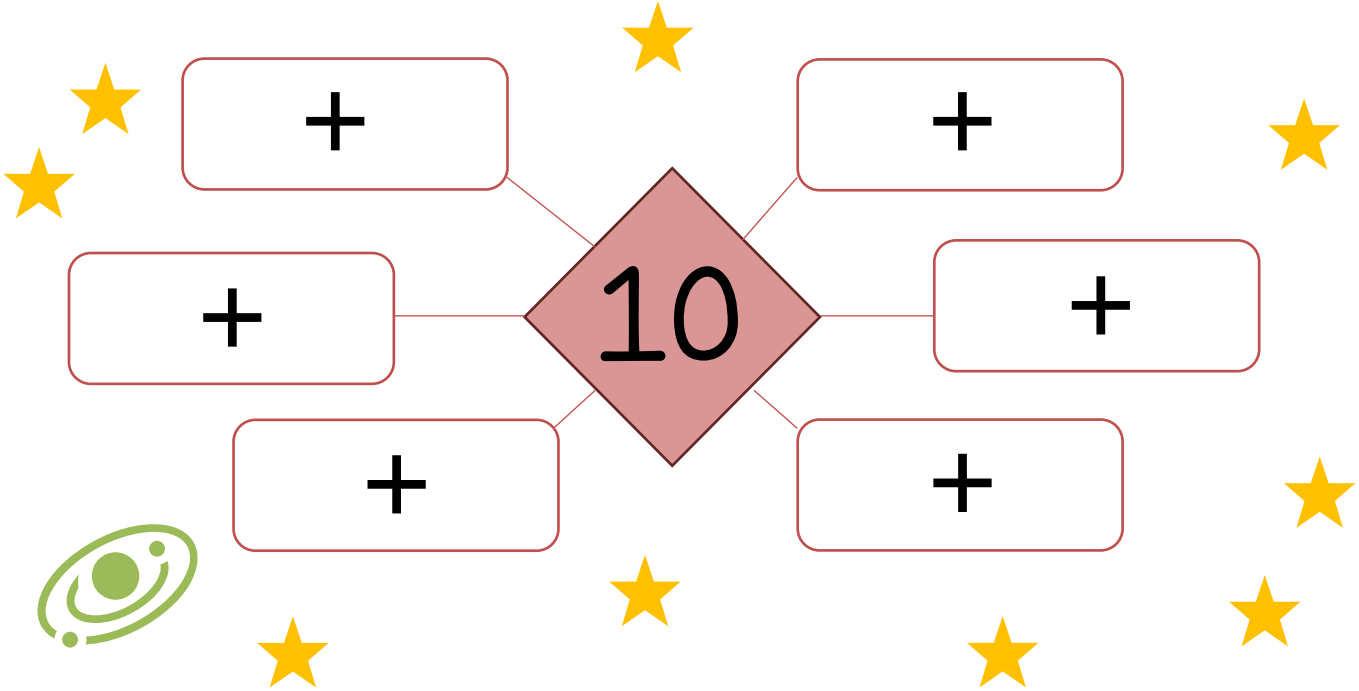

Lav regnestykker, der giver 20

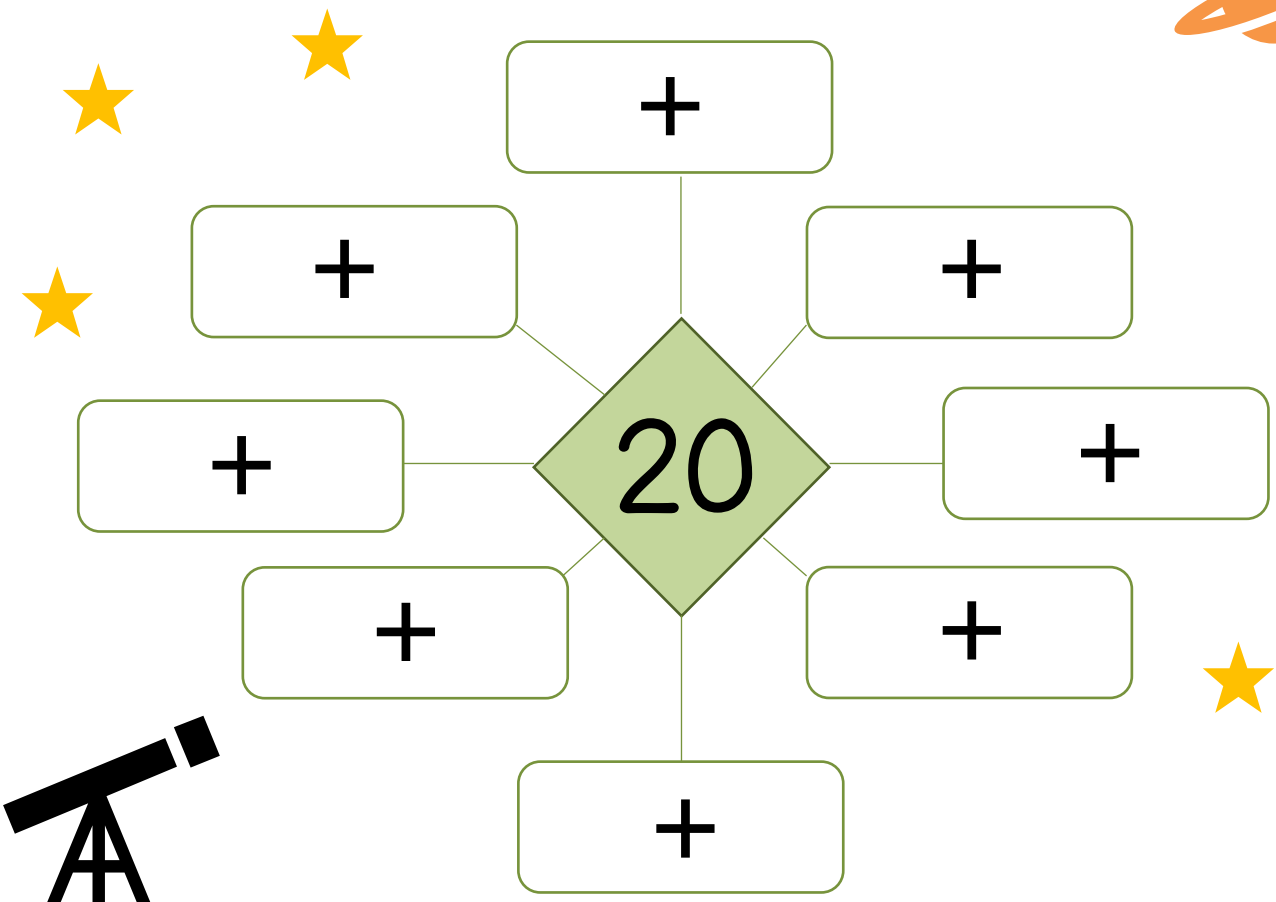

© opgaveskyen.dk

Plus

Farv og regn.

10 + 7 =

7 + 5 =

8 + 9 =

12 + 3 =

9 + 1 =

6 + 13 =

9 + 9 =

© opgaveskyen.dk

Plus

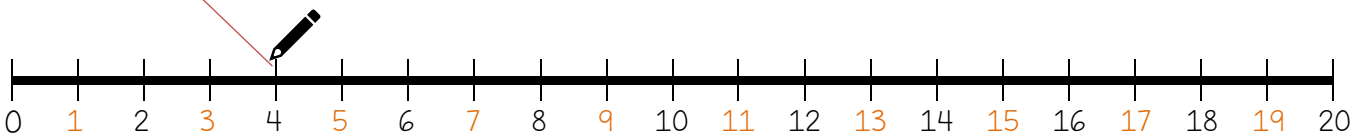

Løs regnestykket og sæt en streg til det rigtige resultat på tal-linjen.

2+2

3+5

12+2

13+3

11+7

1+4

3+3

8+4

7+6

9+9

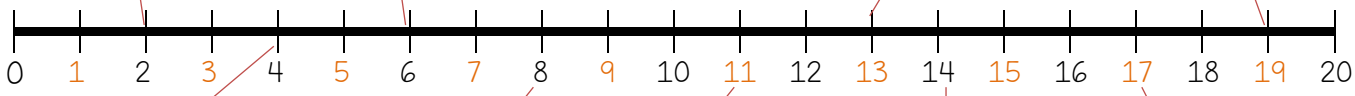

Skriv det sidste tal, så det passer med resultatet på tal-linjen.

1 +

4 +

6 +

8 +

11+

3 +

5 +

4 +

10+

12+

© opgaveskyen.dk

Plus

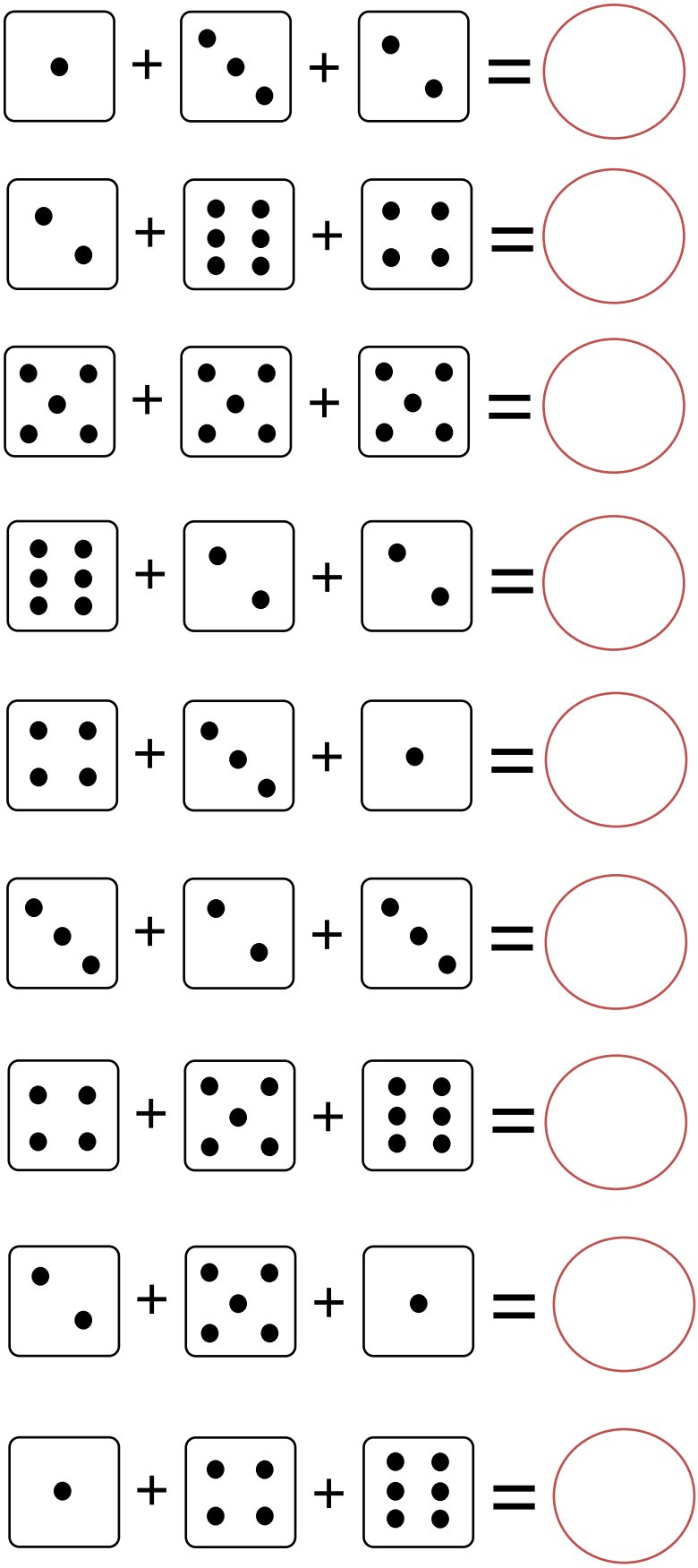

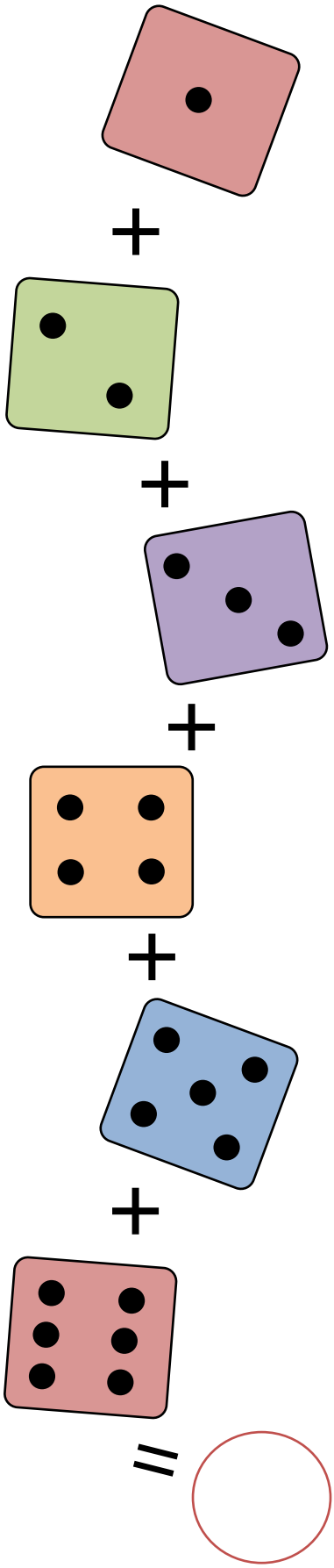

Læg øjnene på terningerne sammen. Hvad giver det?

© opgaveskyen.dk

Veksling

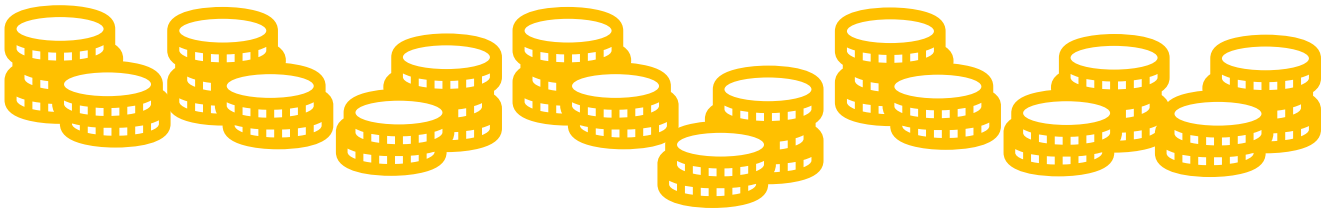

Sæt en streg til den mønt, der giver det samme.

10 kroner + 10 kroner ▶ 5 kroner

5 kroner + 5 kroner ▶ 20 kroner

2 kroner + 2 kroner + 1 krone ▶ 2 kroner

1 krone + 1 krone ▶ 10 kroner

© opgaveskyen.dk

Mønter

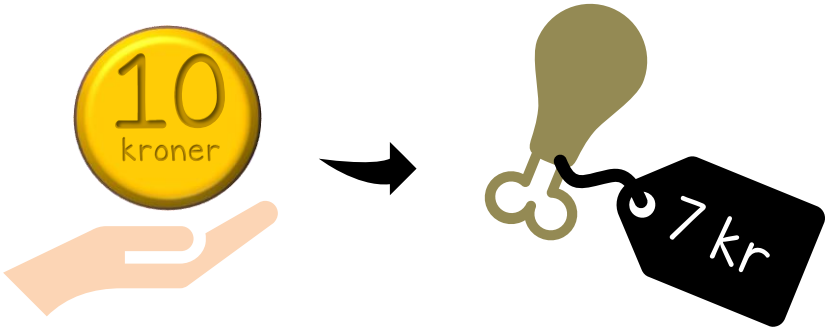

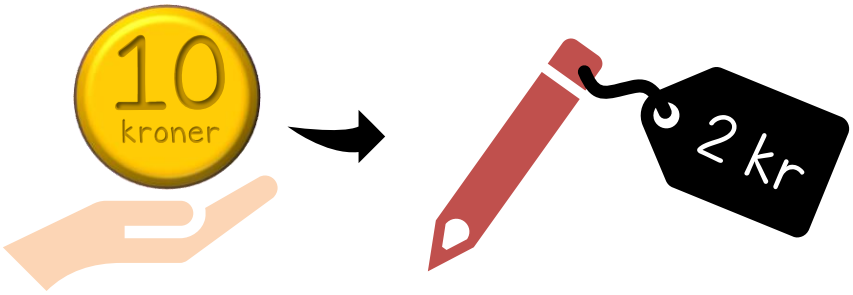

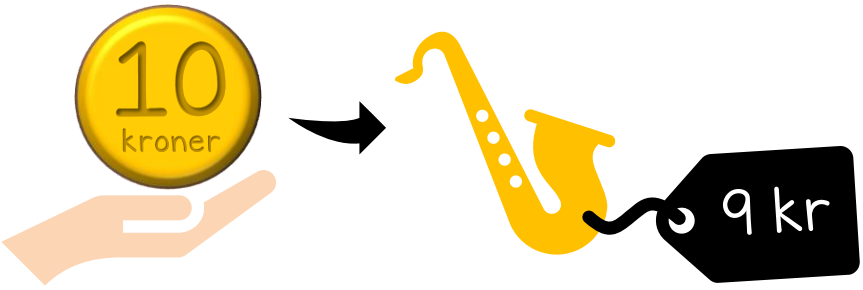

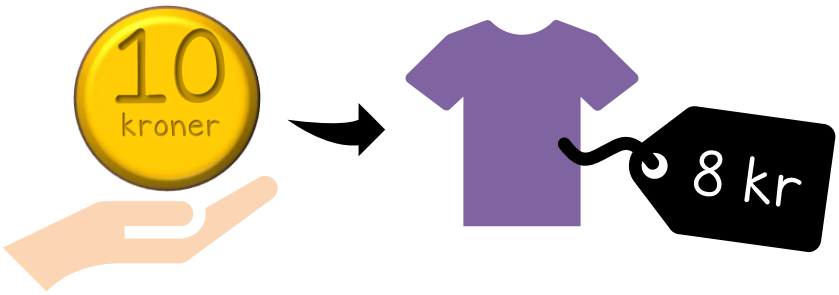

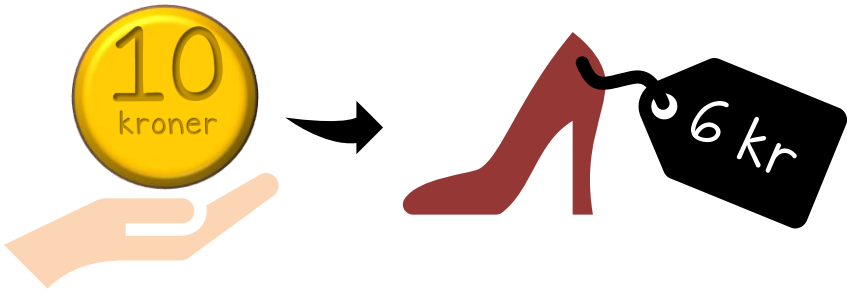

Hvor mange kroner har du tilbage, når du har købt din vare?

© opgaveskyen.dk

Mønter

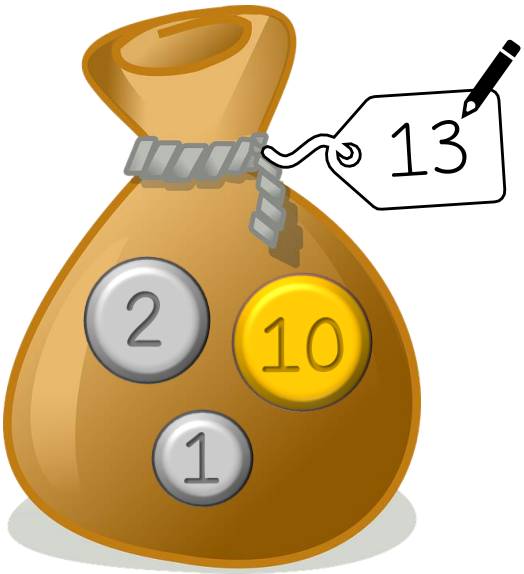

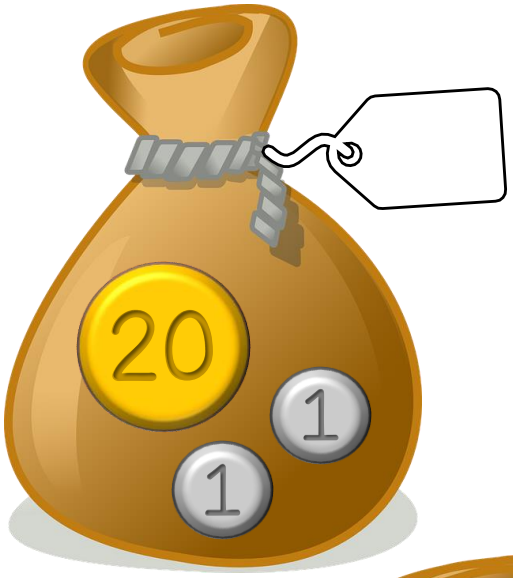

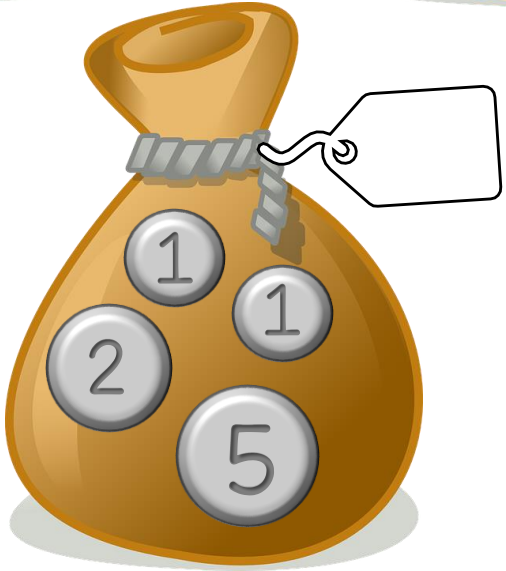

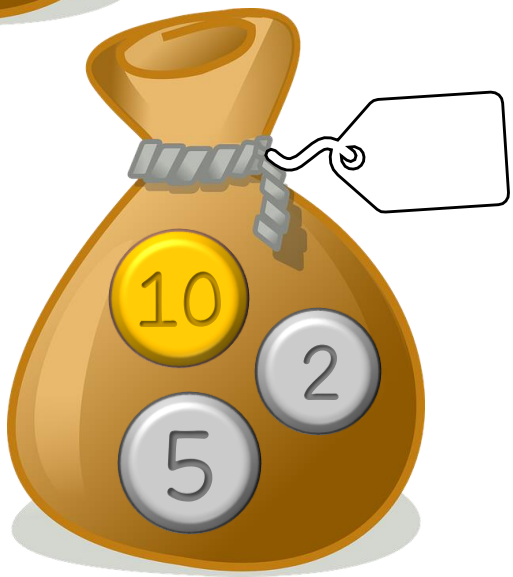

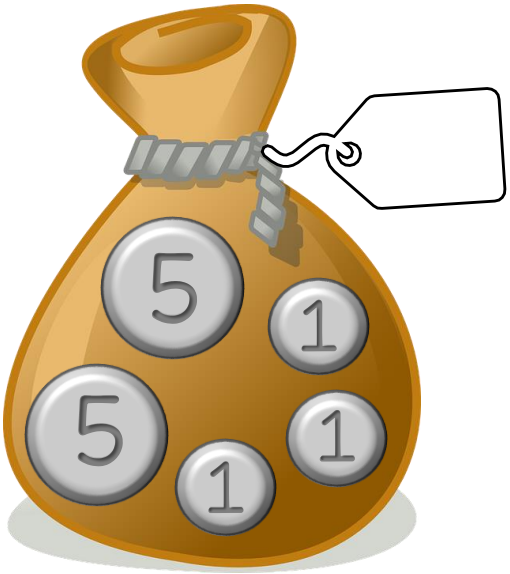

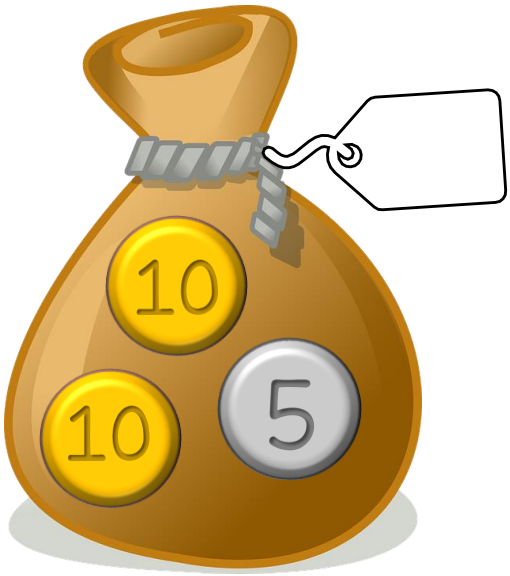

Hvor mange kroner har du i sækken?

© opgaveskyen.dk

Mønter

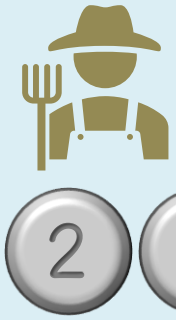

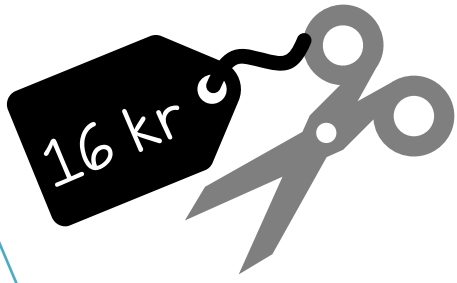

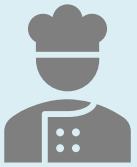

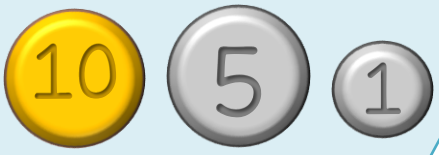

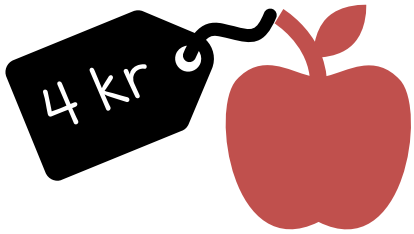

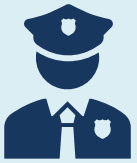

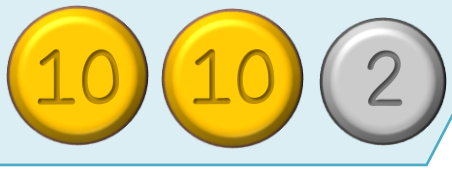

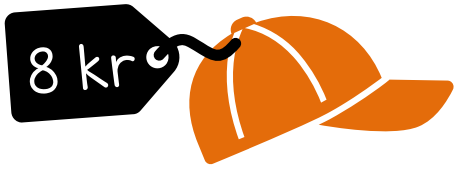

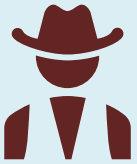

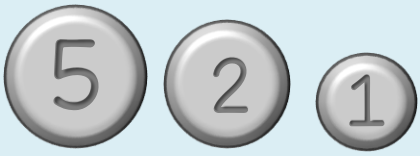

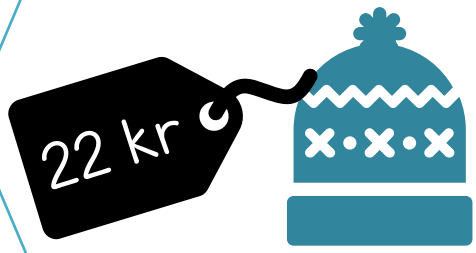

Hvem kan købe hvad? Sæt streg mellem antallet af kroner og prisen på varen, så det er det samme beløb.

© opgaveskyen.dk

Mønter

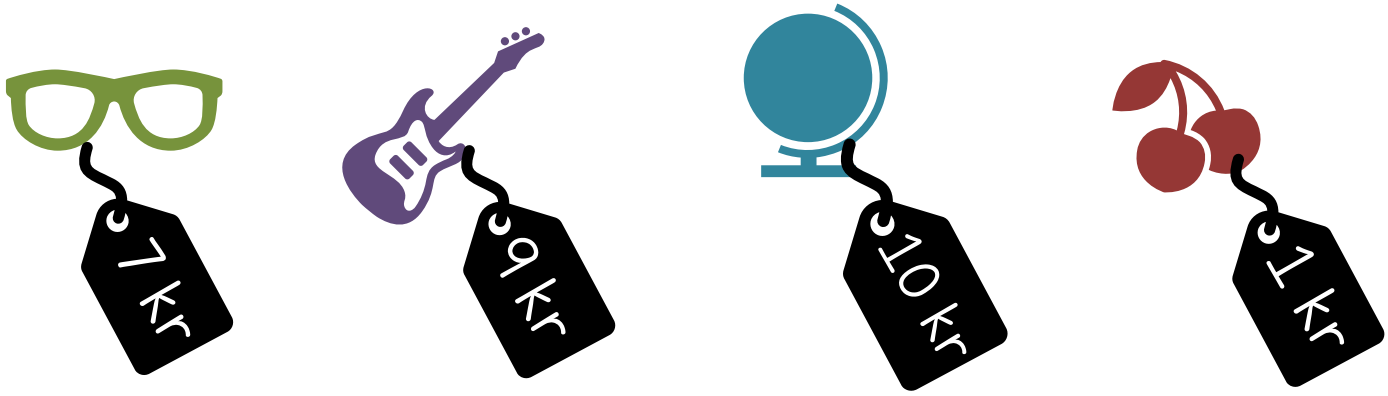

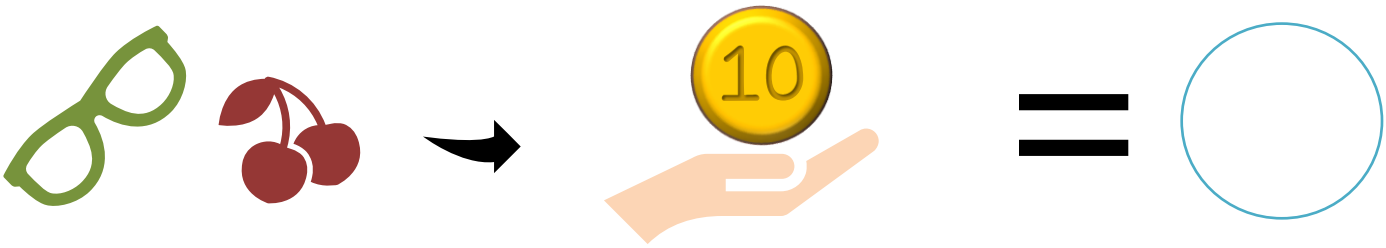

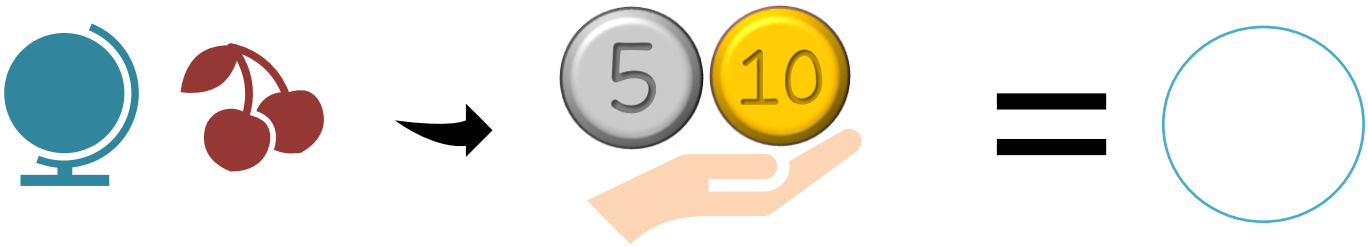

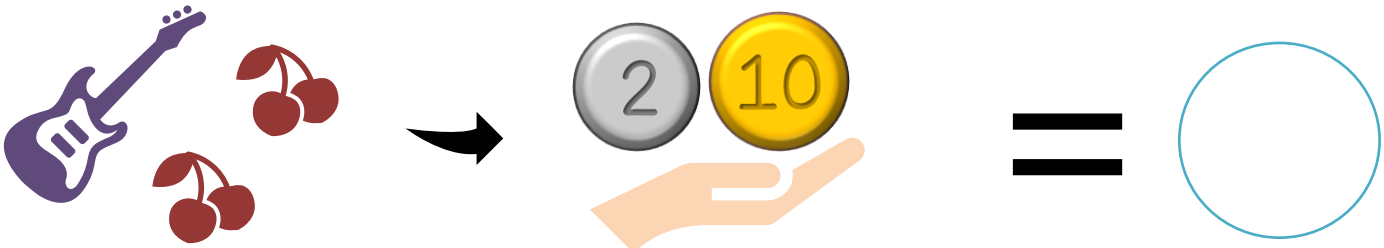

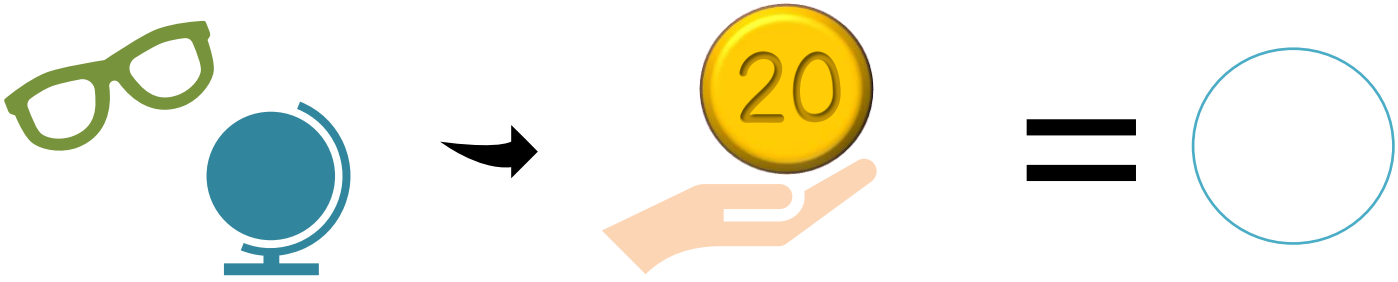

Hvor mange penge skal du have tilbage, når du køber disse ting?

© opgaveskyen.dk

Mønter

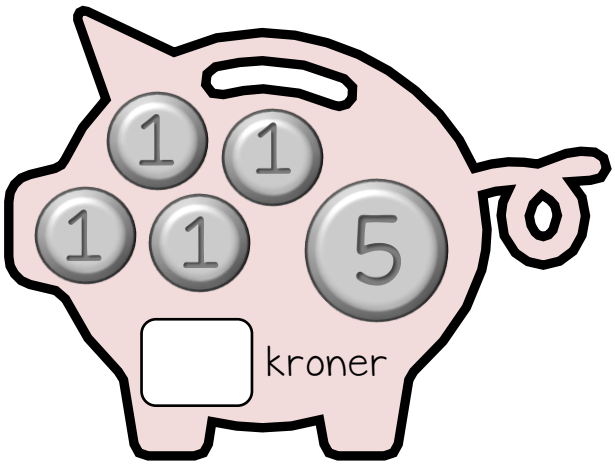

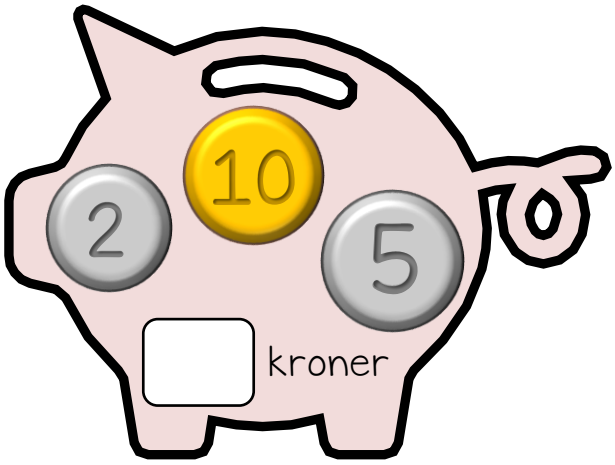

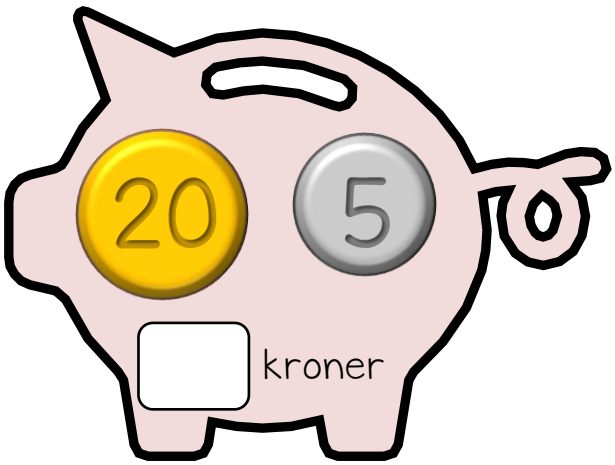

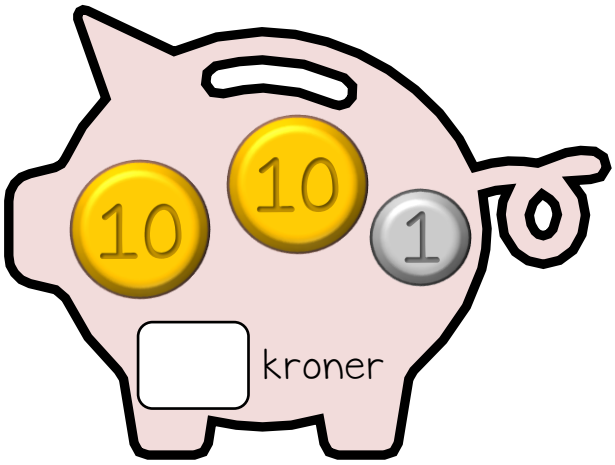

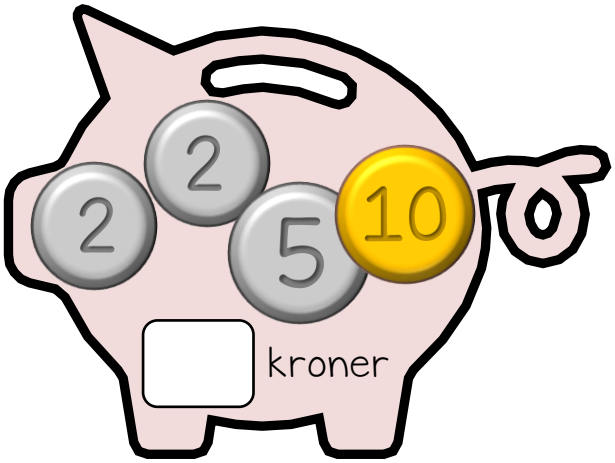

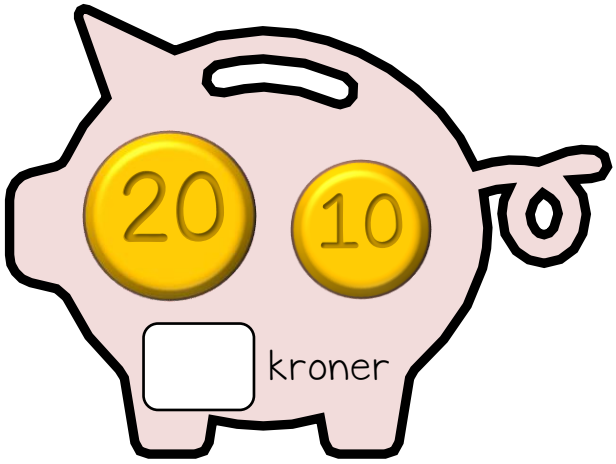

Hvor mange kroner er der i sparegrisene?

© opgaveskyen.dk

Mønter

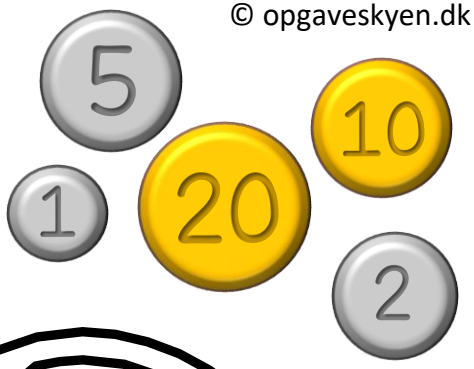

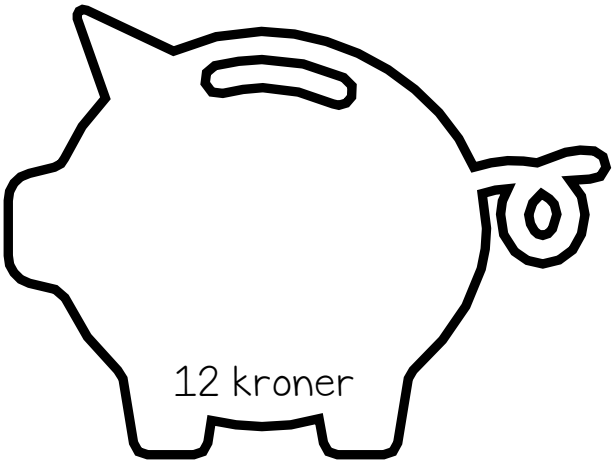

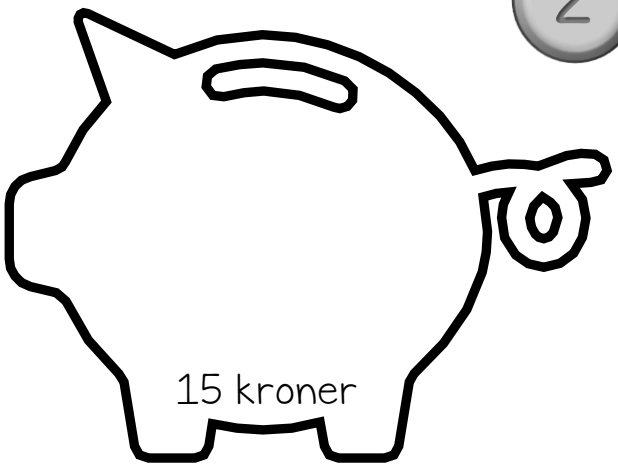

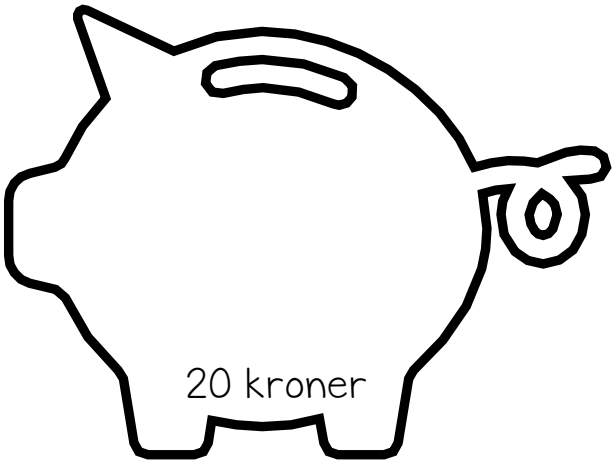

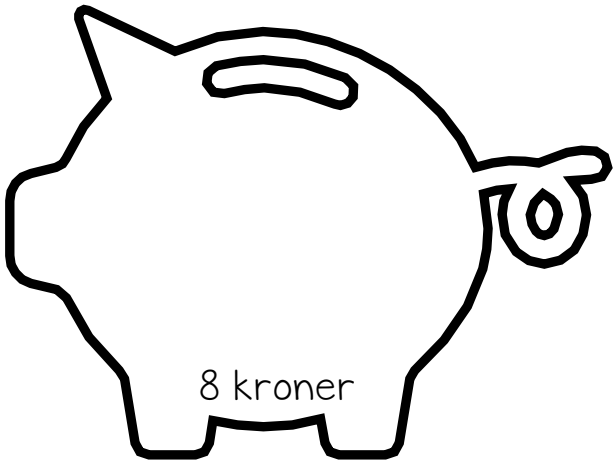

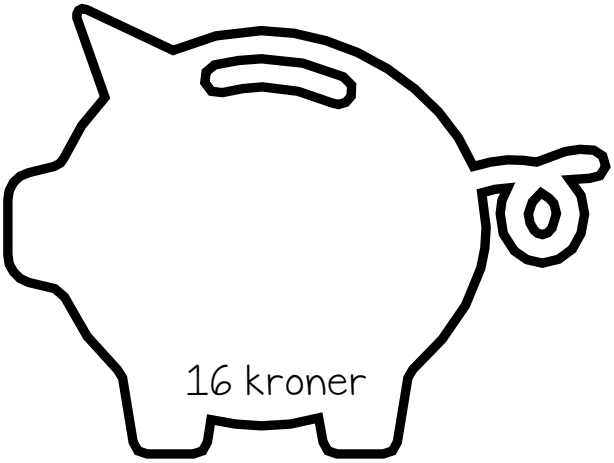

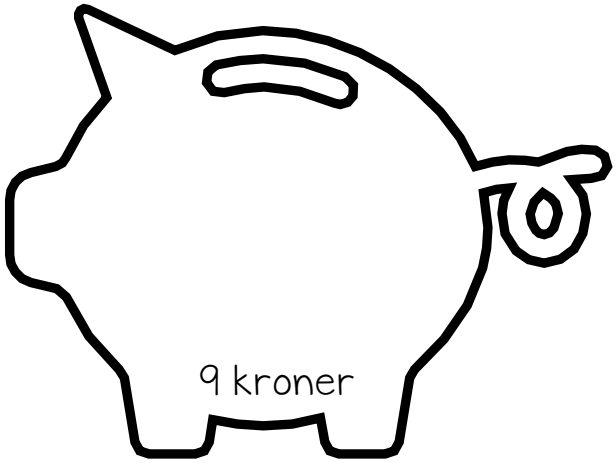

Tegn selv mønter, så det passer med beløbet.

© opgaveskyen.dk

Mønter

Farv de mønter du skal bruge for at købe varen.

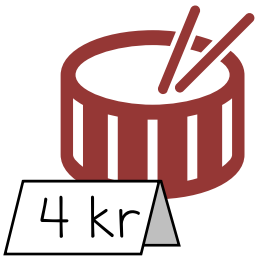

1 1 1 2 2 5 10 20

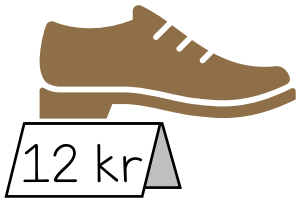

1 1 1 2 2 5 10 20

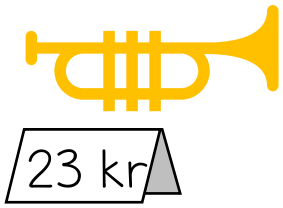

1 1 1 2 2 5 10 20

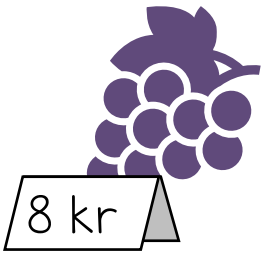

1 1 1 2 2 5 10 20

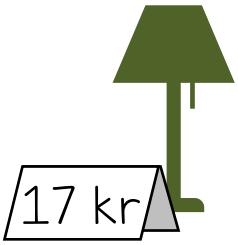

1 1 1 2 2 5 10 20

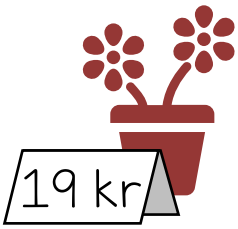

1 1 1 2 2 5 10 20

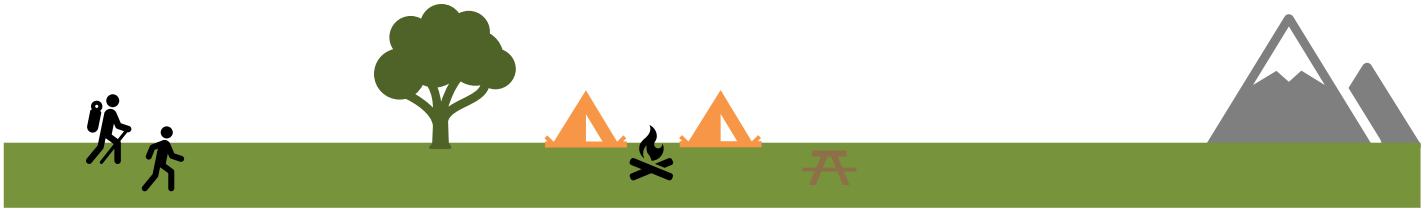

© opgaveskyen.dk

Mål

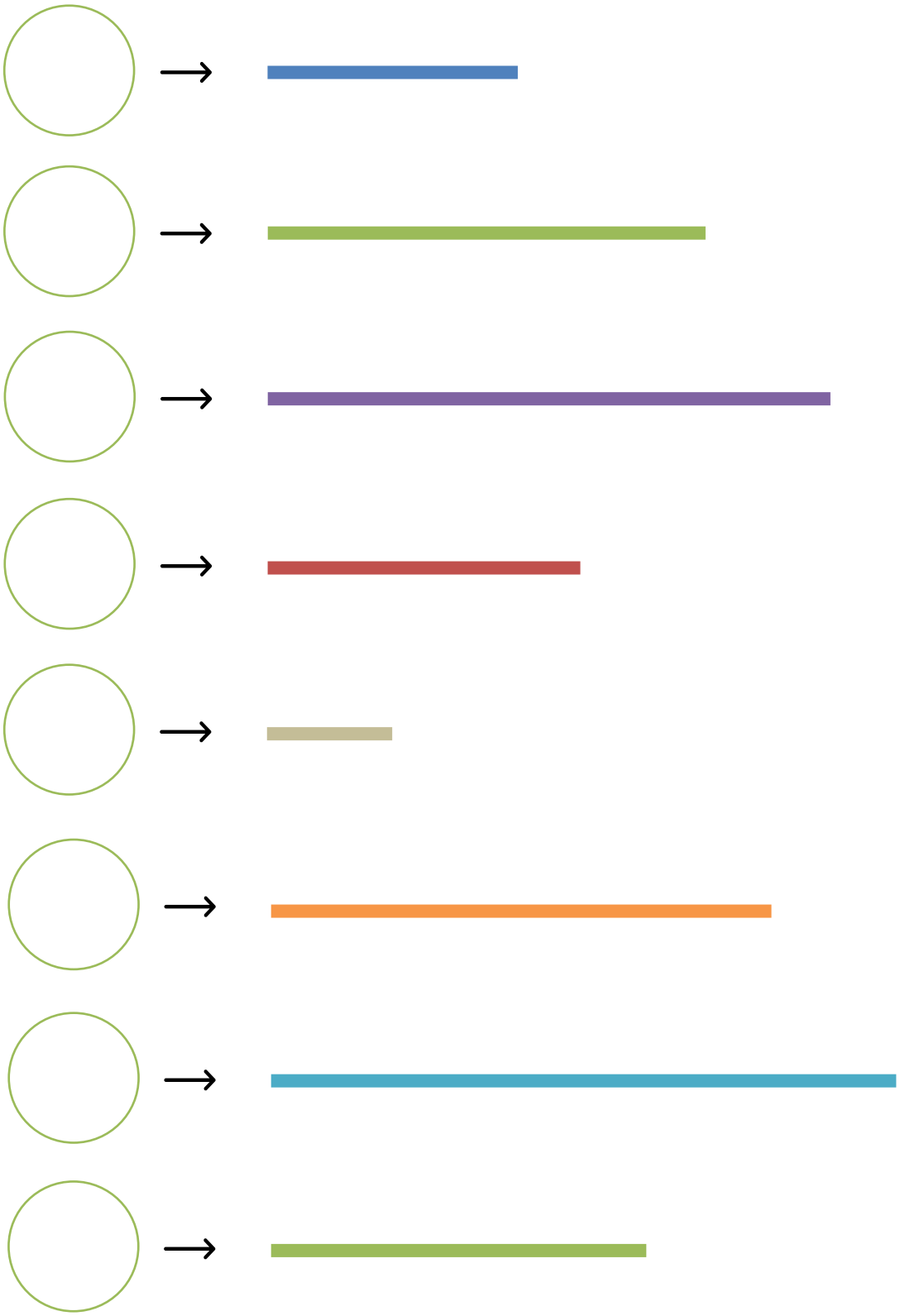

Mål stregerne med din lineal.

© opgaveskyen.dk

Vægt

Hvad vejer tingene?

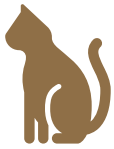

4 kilo

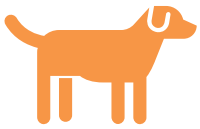

6 kilo

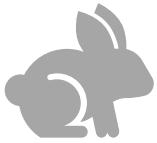

2 kilo

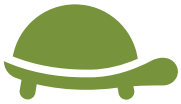

5 kilo

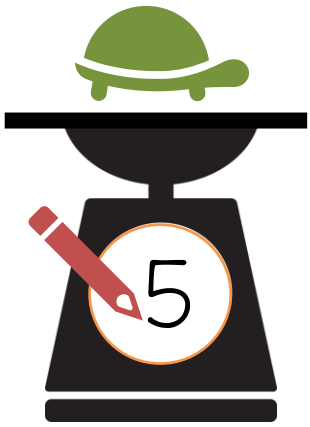

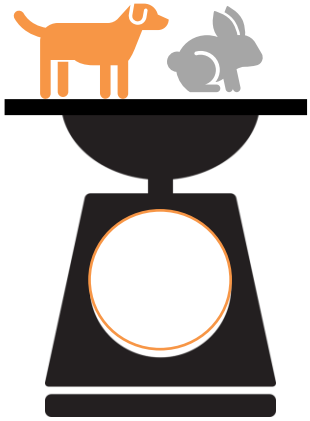

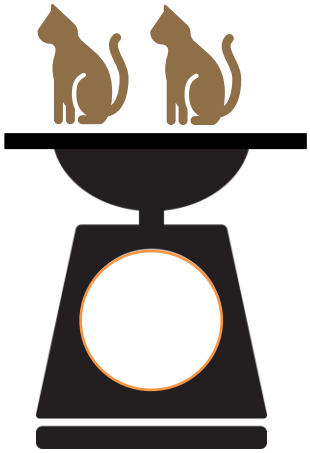

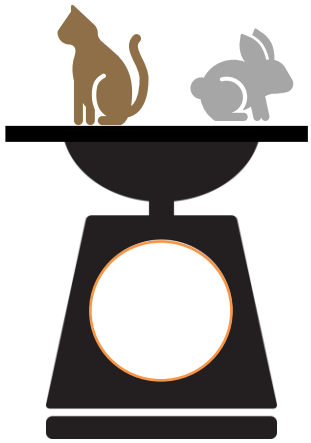

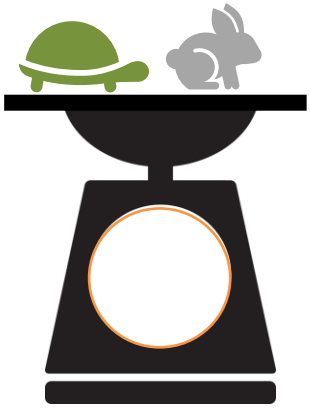

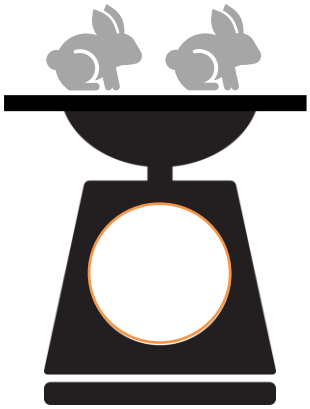

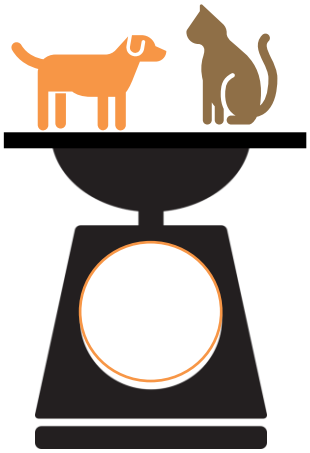

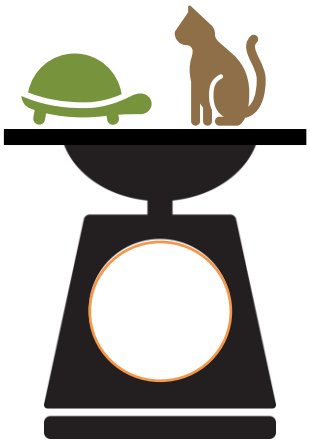

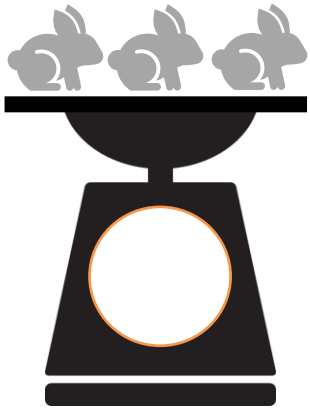

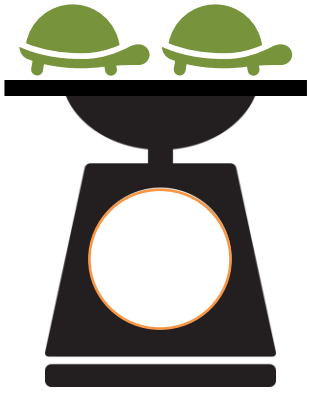

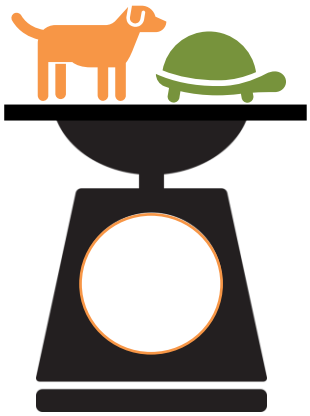

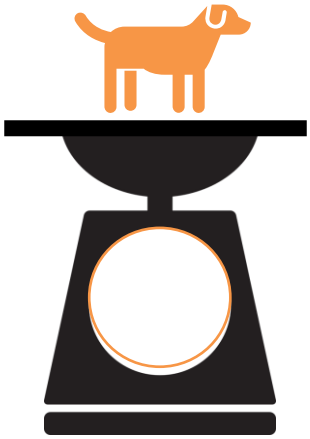

© opgaveskyen.dk

Mål

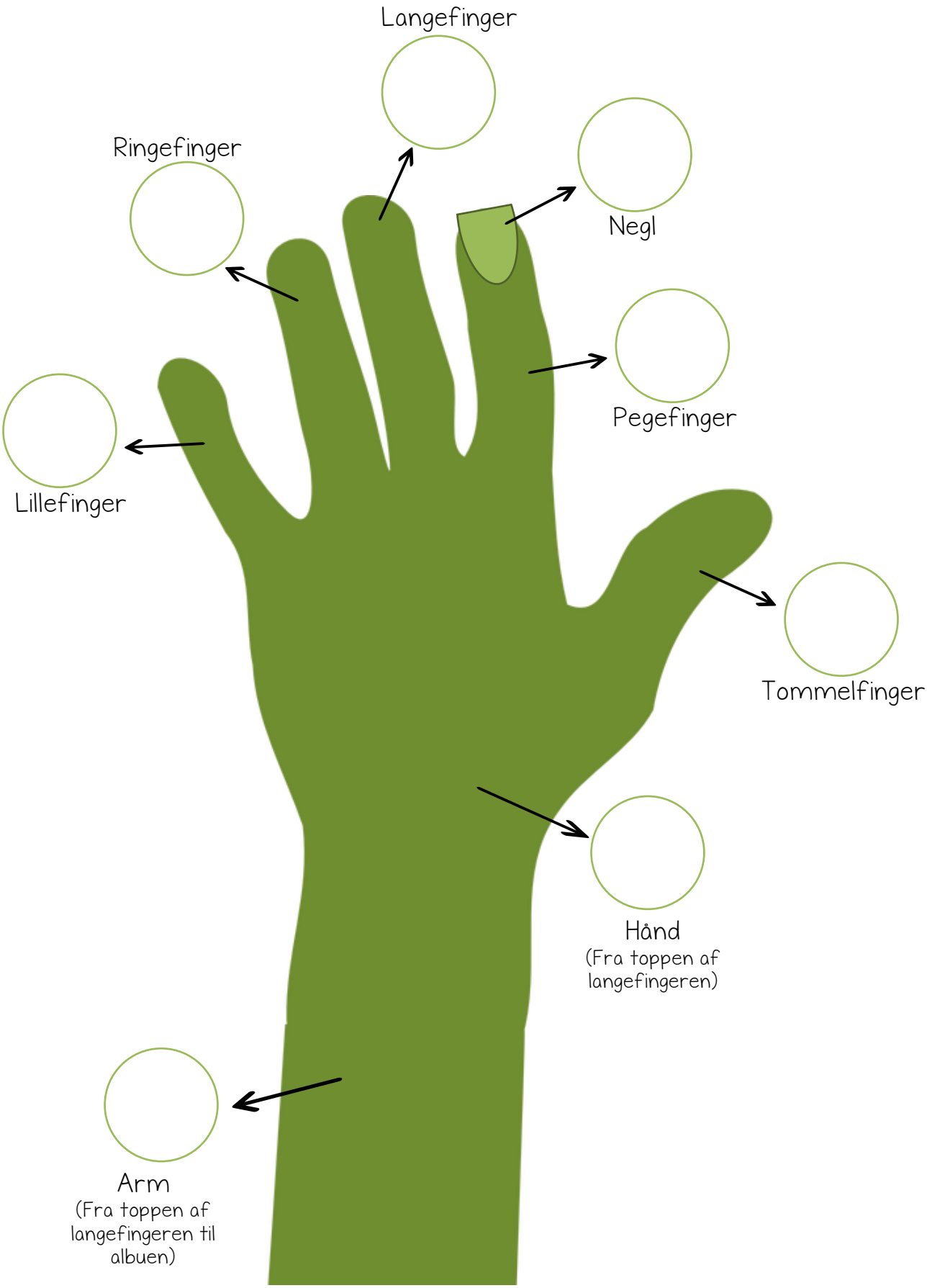

Mål din egen hånd og fingre

© opgaveskyen.dk

Mål

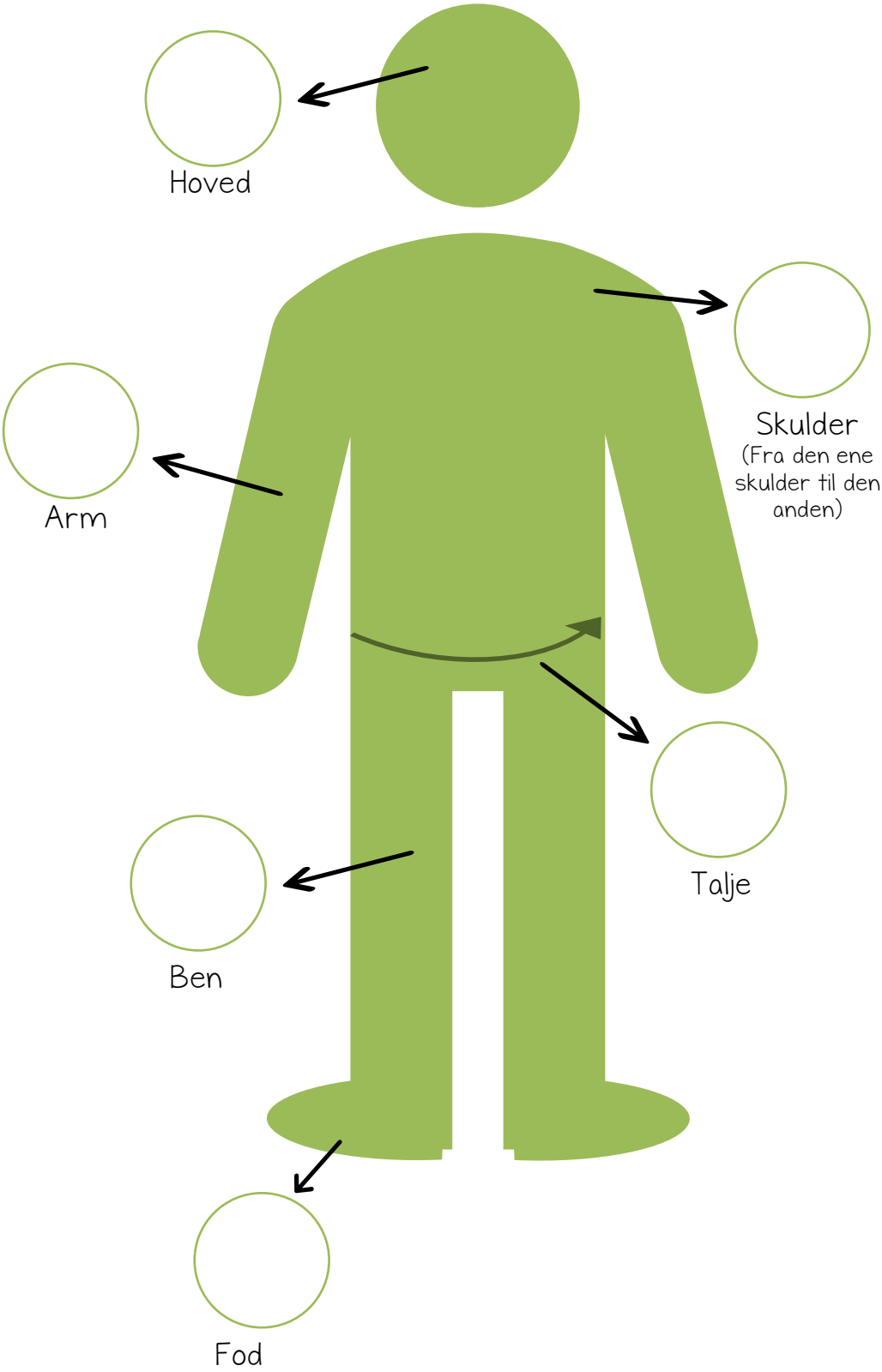

Mål din egen krop

Højde

Favn
(Fra fingerspids til fingerspids)

© opgaveskyen.dk

Vægt

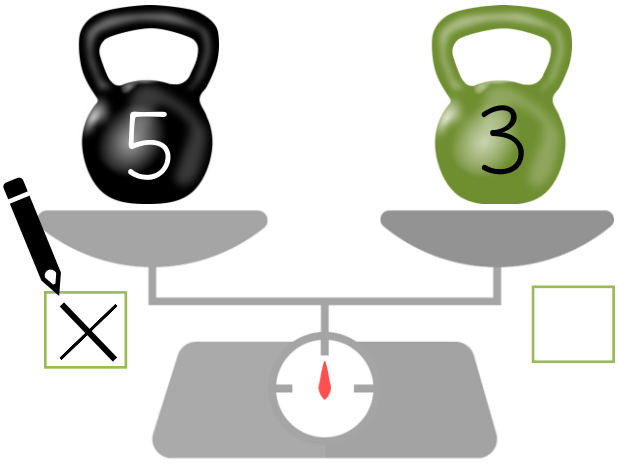

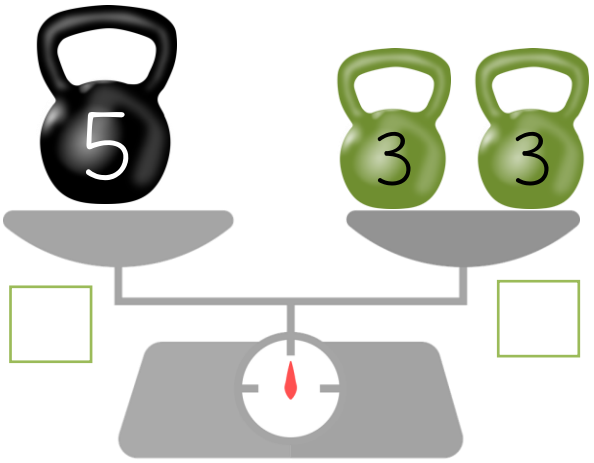

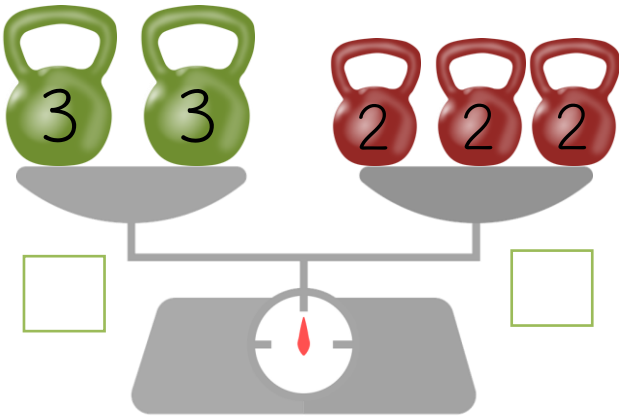

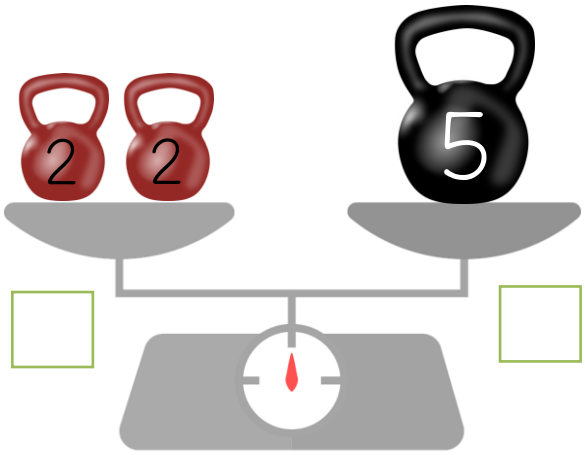

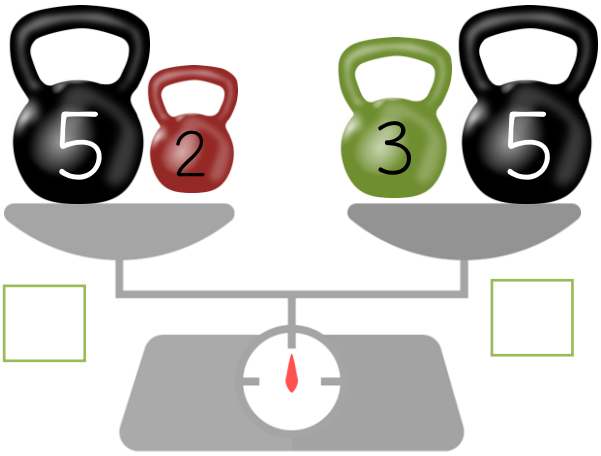

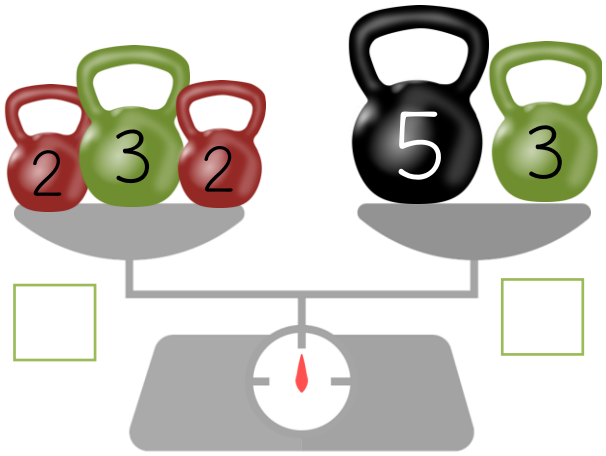

Hvilken er tungest? Sæt kryds i firkanten, hvor der er mest vægt.

© opgaveskyen.dk

Mål

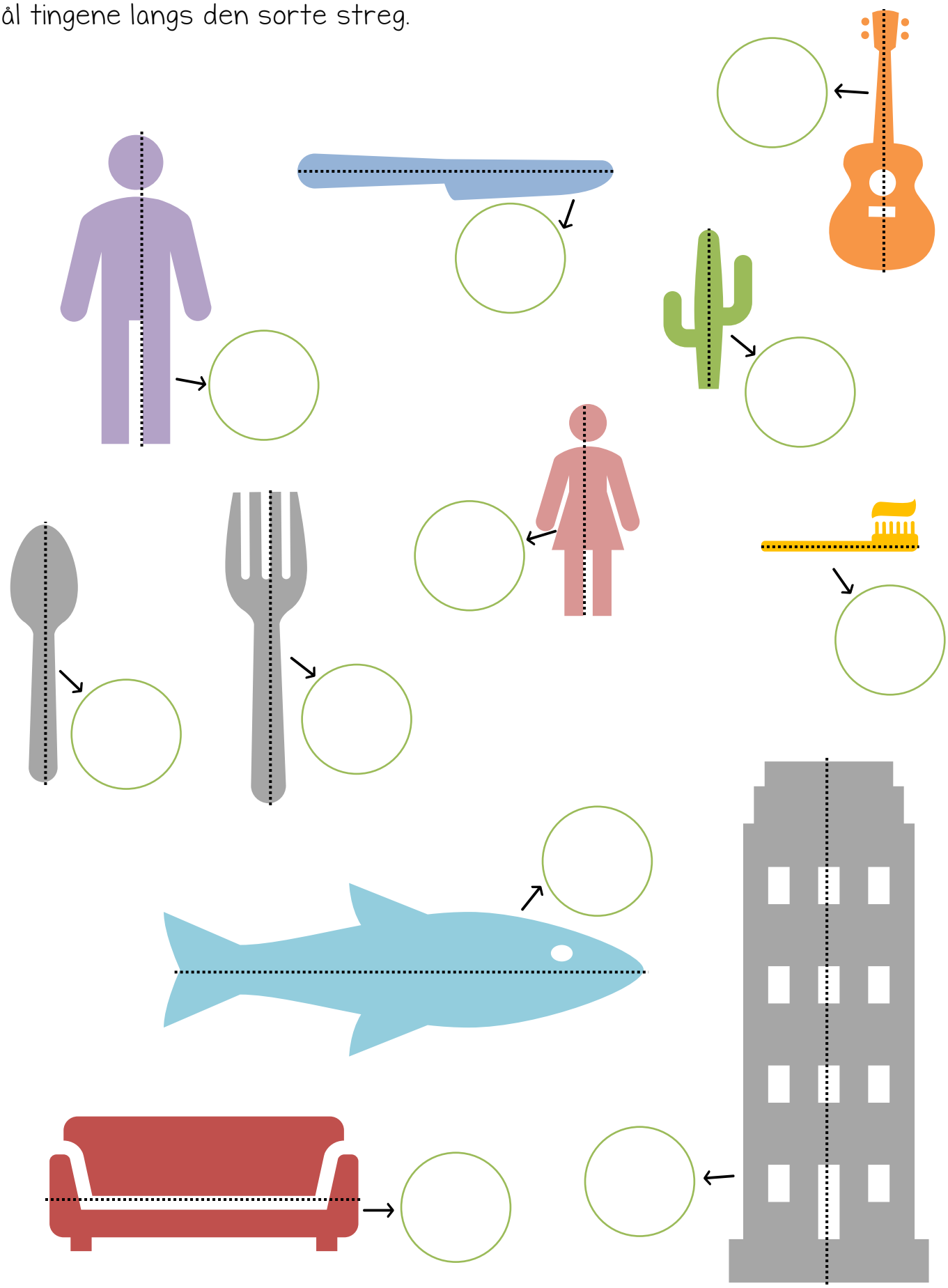

Mål tingene langs den sorte streg.